Nama:

Kelas:

Ayo Berhitung!!!!

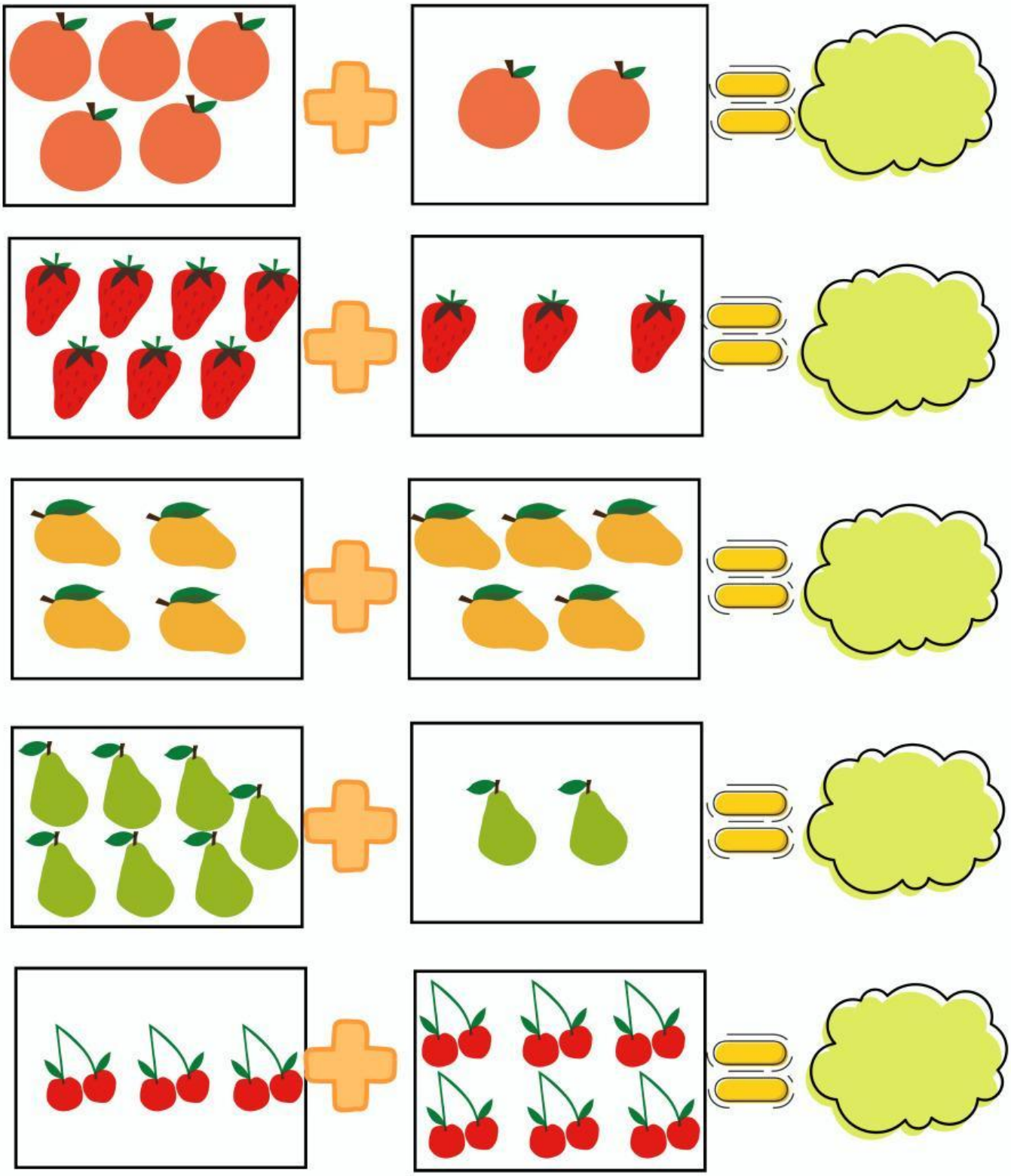

Tulislah Hasil Jumlah gambar di bawah ini

Ulin Fatimatuz Zahro

LIVEWORKSHEETS

Kerjakan soal di bawah ini dengan menarik garis ke jawaban yang tepat

9 + 8	19
14 + 5	15
15 - 6	17
10 + 5	4
13 - 9	9

Ulin Fatimatuz Zahro

LIVEWORKSHEETS

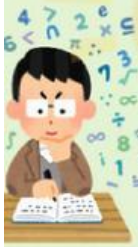

Kerjakan dengan teliti ya!!!

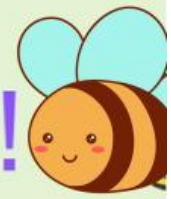

7+2= ___

7+9= ___

8+5= ___

6+5= ___

6+4= ___

4+4= ___

9+3= ___

5+6= ___

Ulin Fatimatuz Zahro

LIVEWORKSHEETS