LKPD

Tema Matematika Dasar

BILANGAN DAN OPERASI

Nama : Hikmah

Kelas : 1

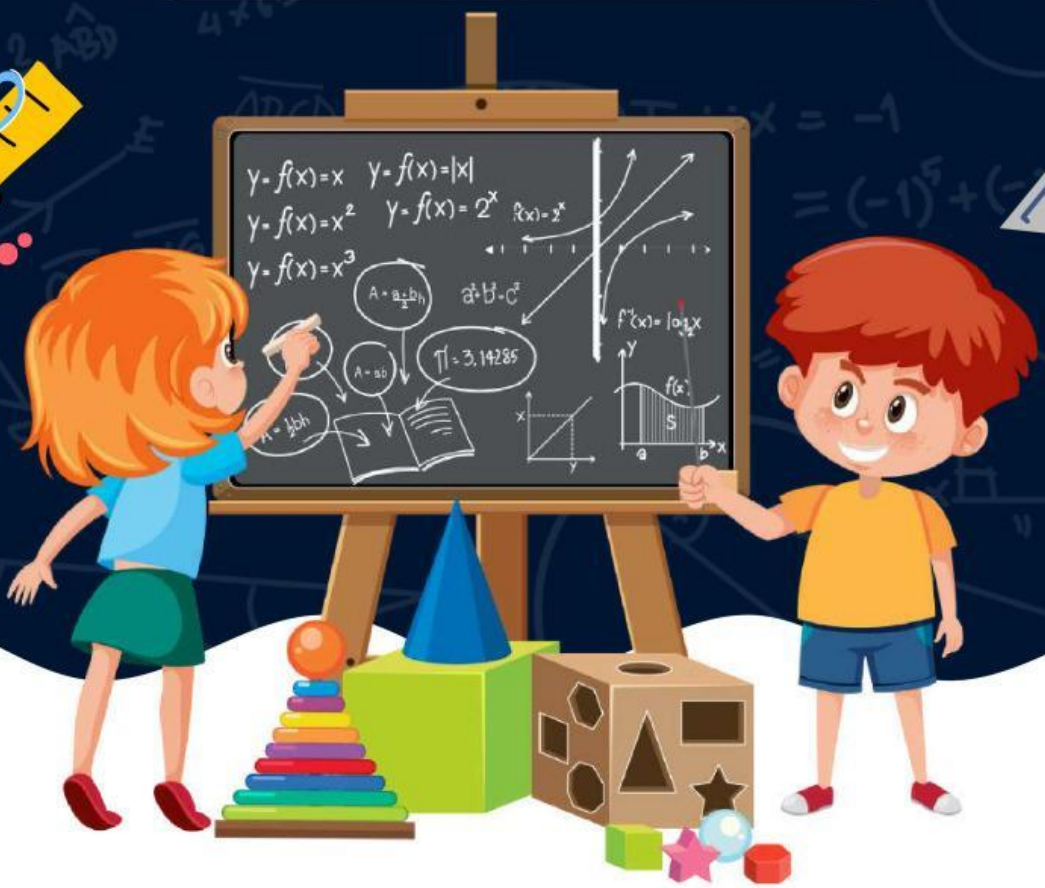

LIVEWORKSHEETS

Menghitung dari 1 sampai 10

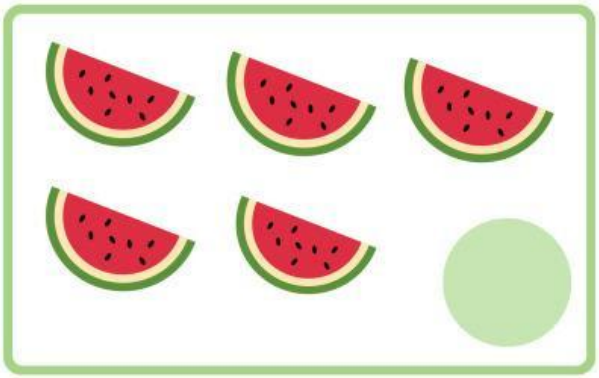

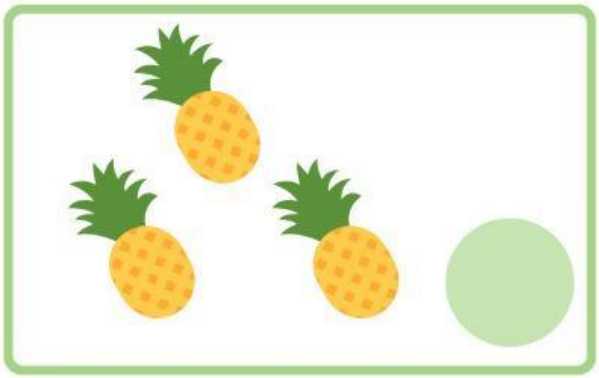

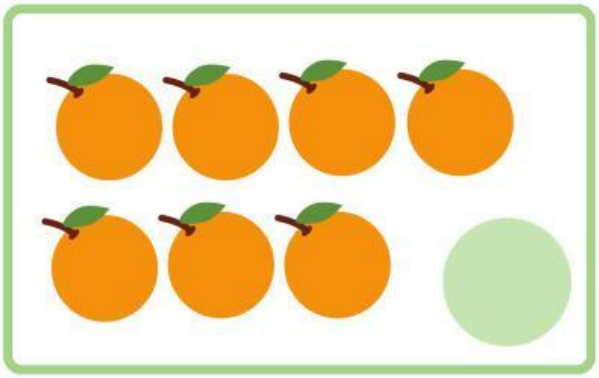

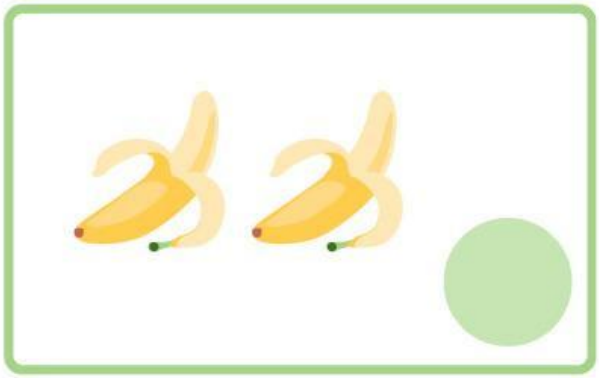

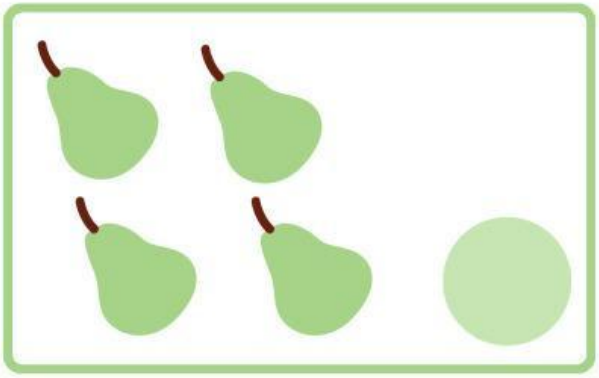

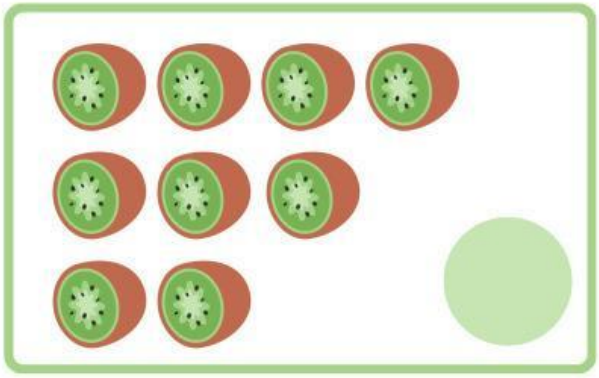

Hitunglah ada berapa banyak buah-buahan dan tuliskan pada lingkaran yang tersedia!

LIVEWORKSHEETS

Gelas Bilangan

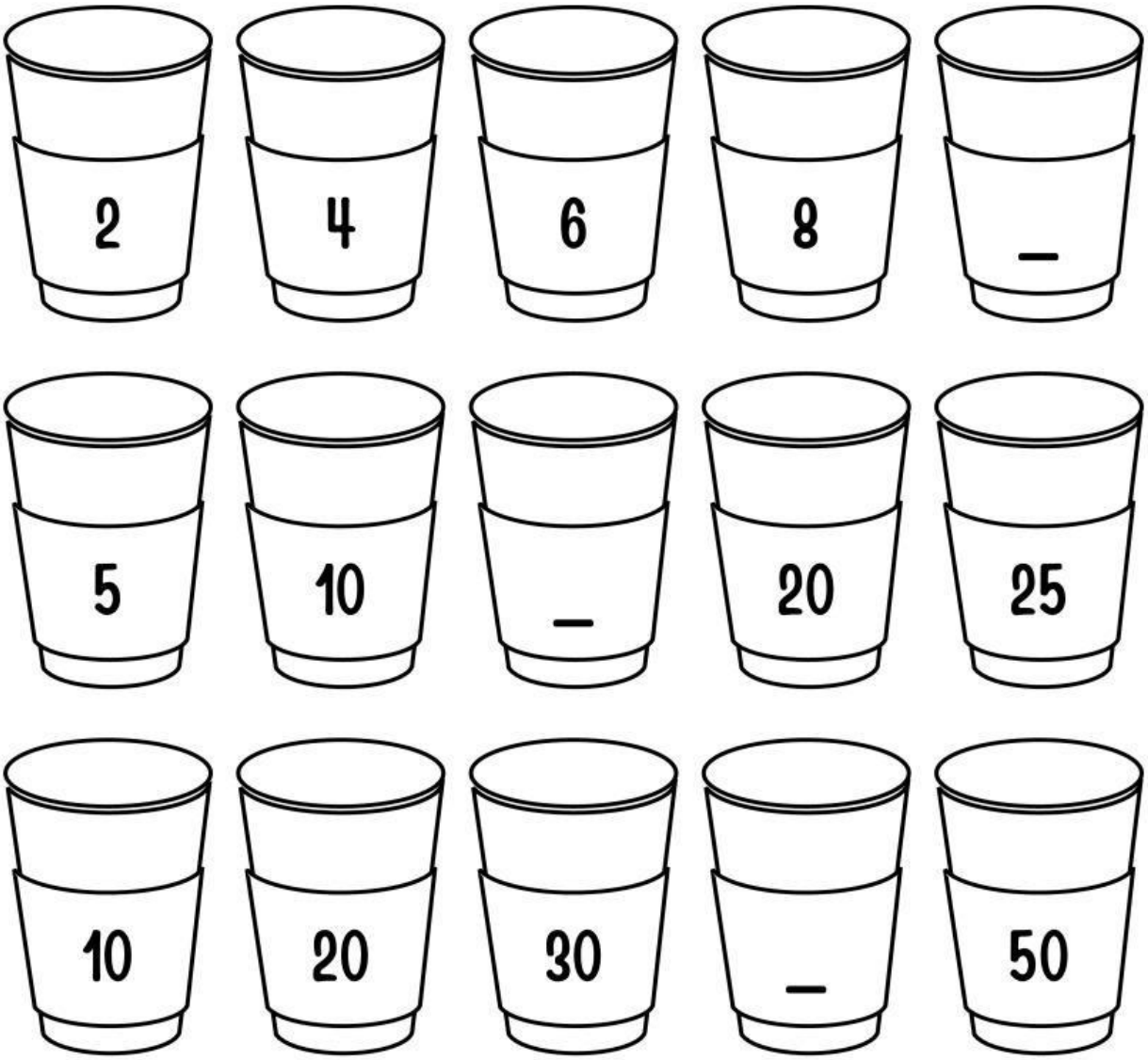

Tentukan bilangan selanjutnya sesuai polanya.

LIVEWORKSHEETS

BERHITUNG

Hitunglah jumlah masing-masing benda di tiap baris.

	2	1	3

LIVEWORKSHEETS

Belajar Menghitung

Berikan jawaban yang benar dari penjumlahan atau pengurangan berikut ! Selamat mengerjakan !

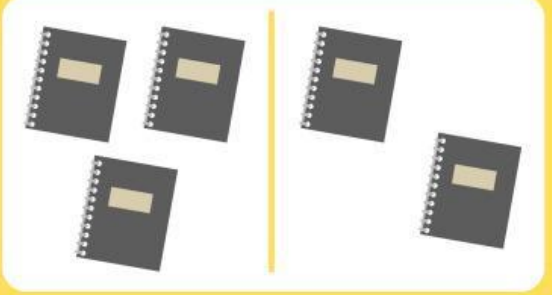

3 + 2 = _____

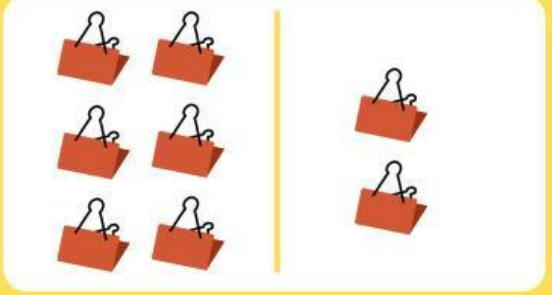

6 - 2 = _____

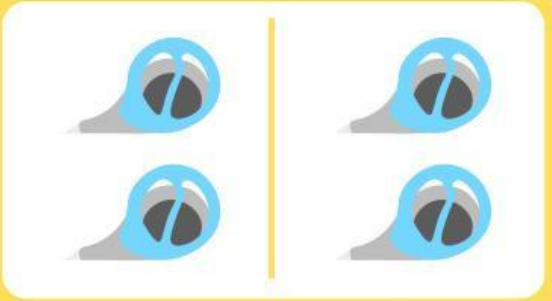

2 + 2 = _____

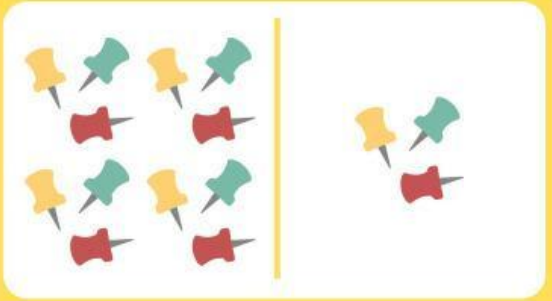

4 - 1 = _____

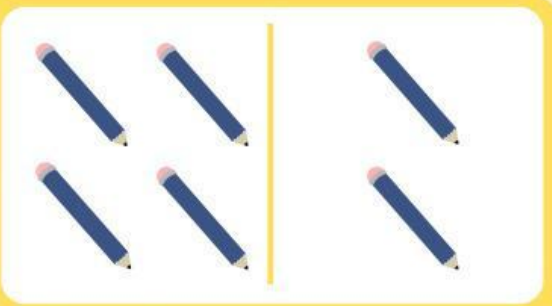

4 + 2 = _____

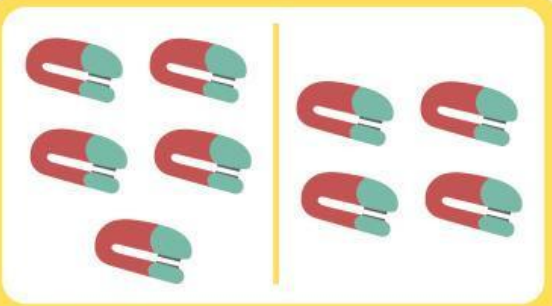

5 - 4 = _____

LIVEWORKSHEETS