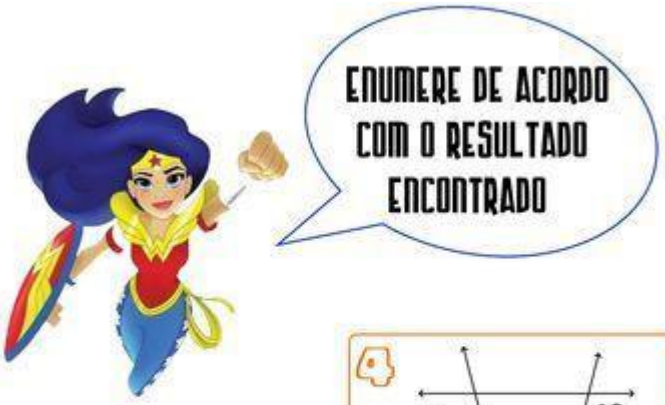

TEOREMA DE TALES

Profª Samantha Bartholomei

X = 4

X = 18

X = 18

X = 14

X = 30

X = 8

X = 10

X = 9

X = 16

X = 20

1

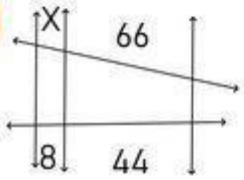

2

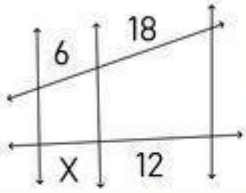

3

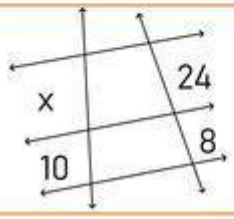

4

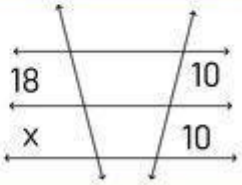

5

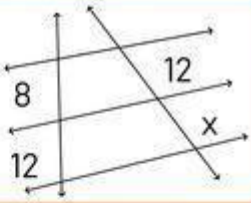

6

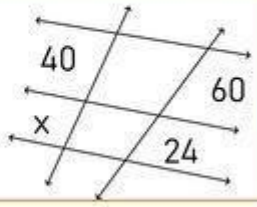

7

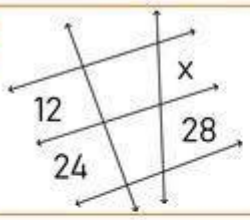

8

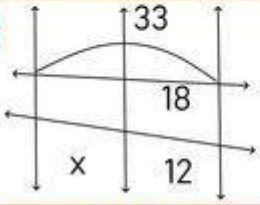

9

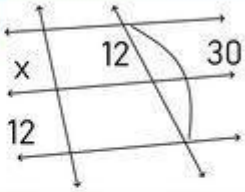

10

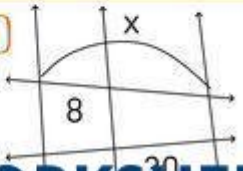

LIVEWORKSHEETS

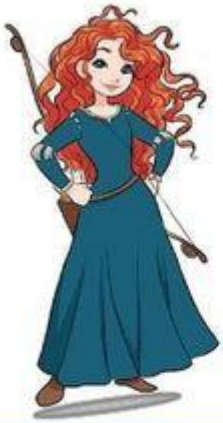

ENUMERE DE ACORDO COM O RESULTADO ENCONTRADO

TEOREMA DE TALES

Profª Samantha Bartholomei

1
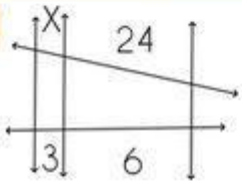

2
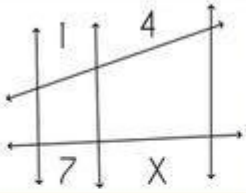

3
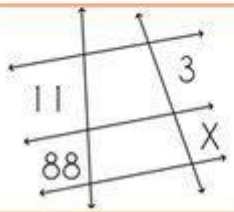

4
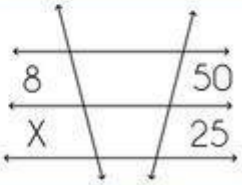

5
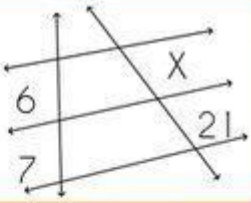

6
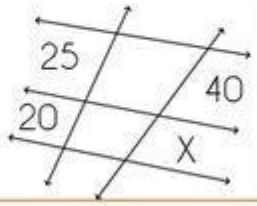

7
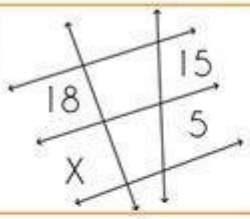

8
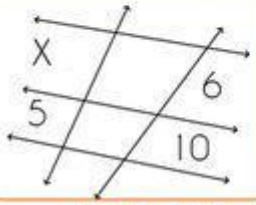

9
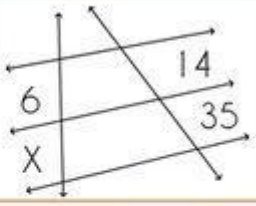

10
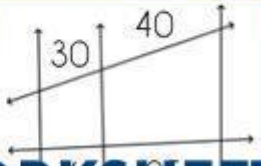

- X = 4
- X = 15
- X = 32
- X = 12
- X = 3
- X = 18
- X=18,75
- X = 28
- X = 24
- X = 6

LIVEWORKSHEETS

TEOREMA DE TALES

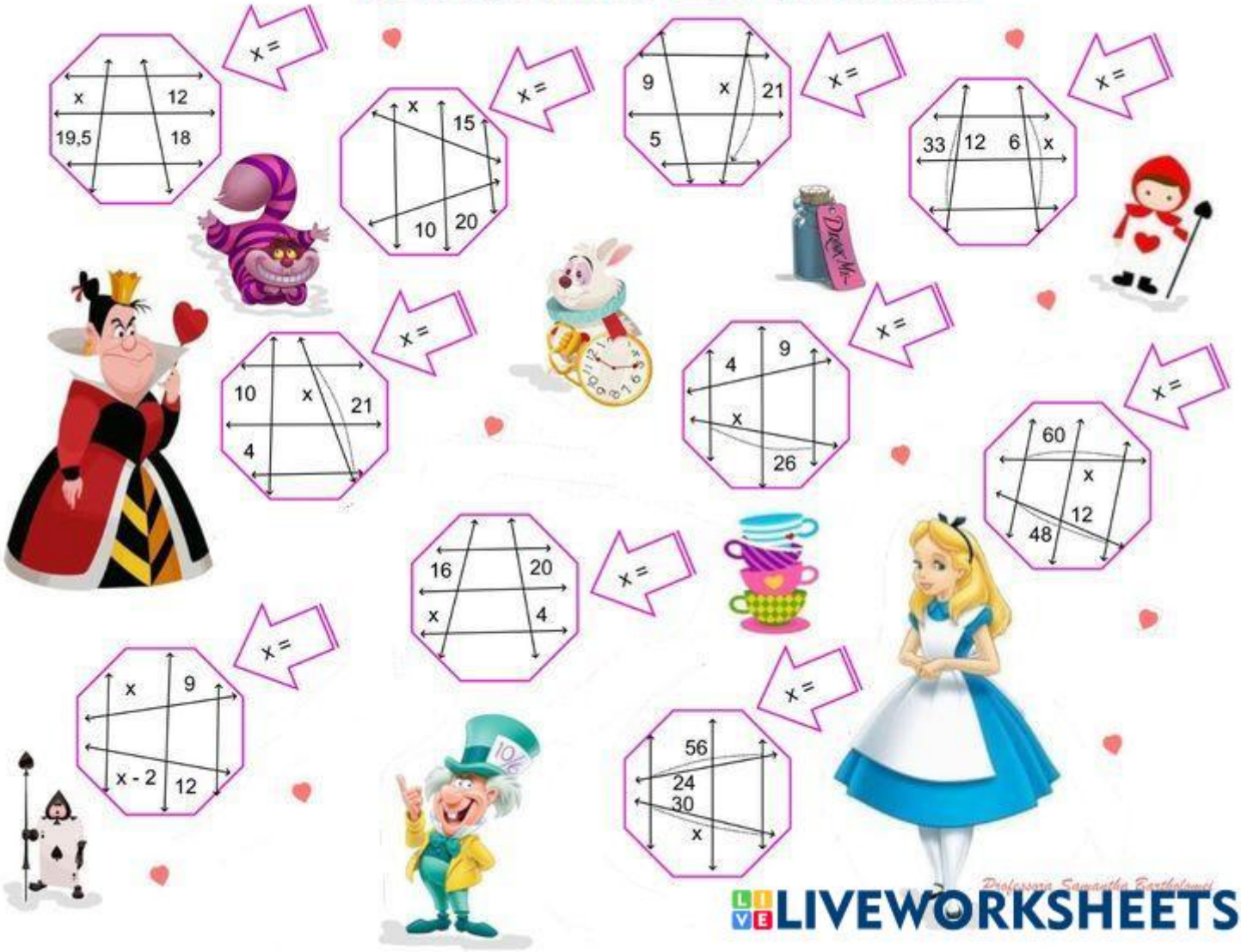

Professora Samantha Bartholomeu
LIVEWORKSHEETS