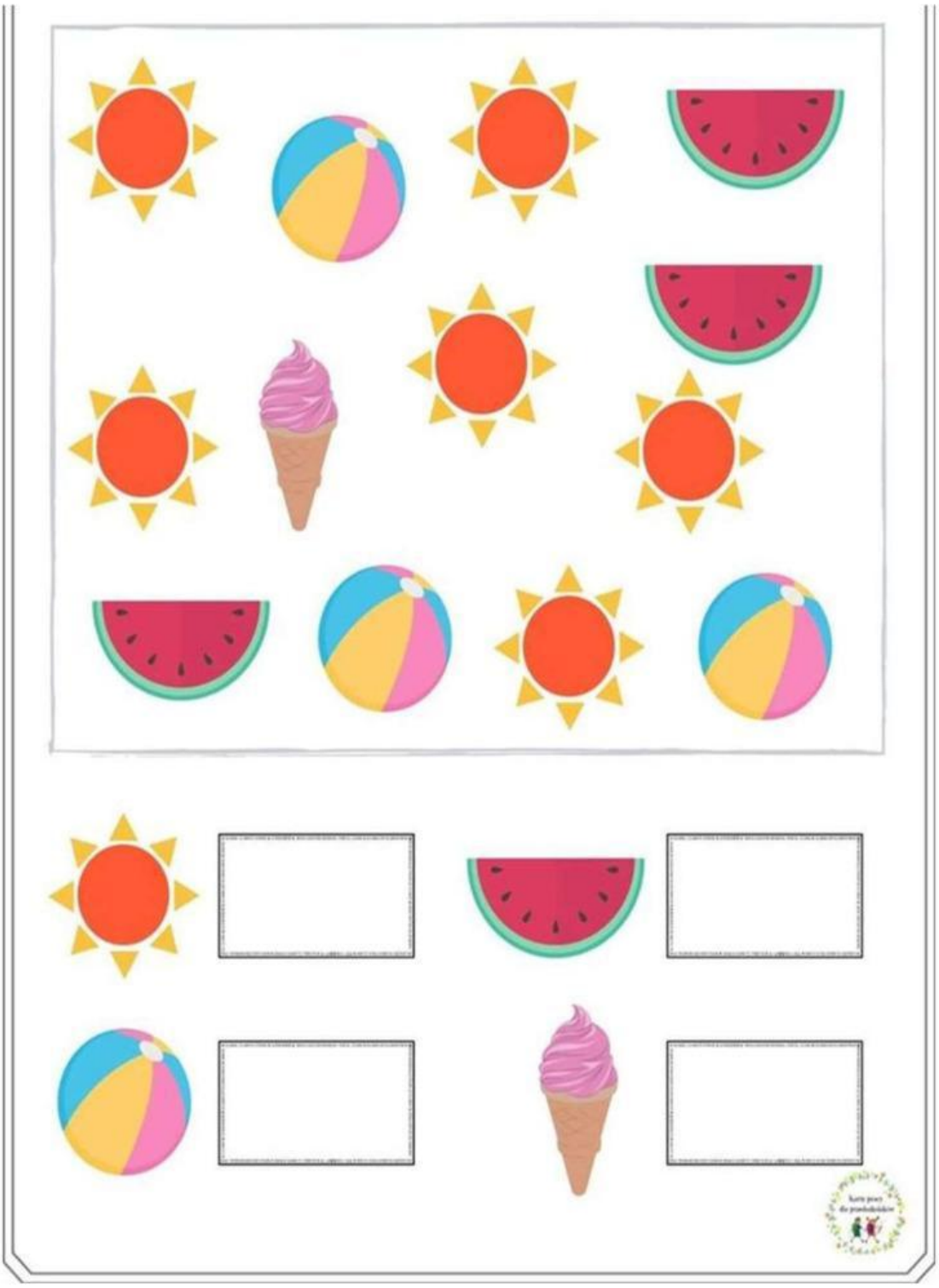

Cuente la cantidad de objetos que le piden y escriba el número

LIVEWORKSHEETS

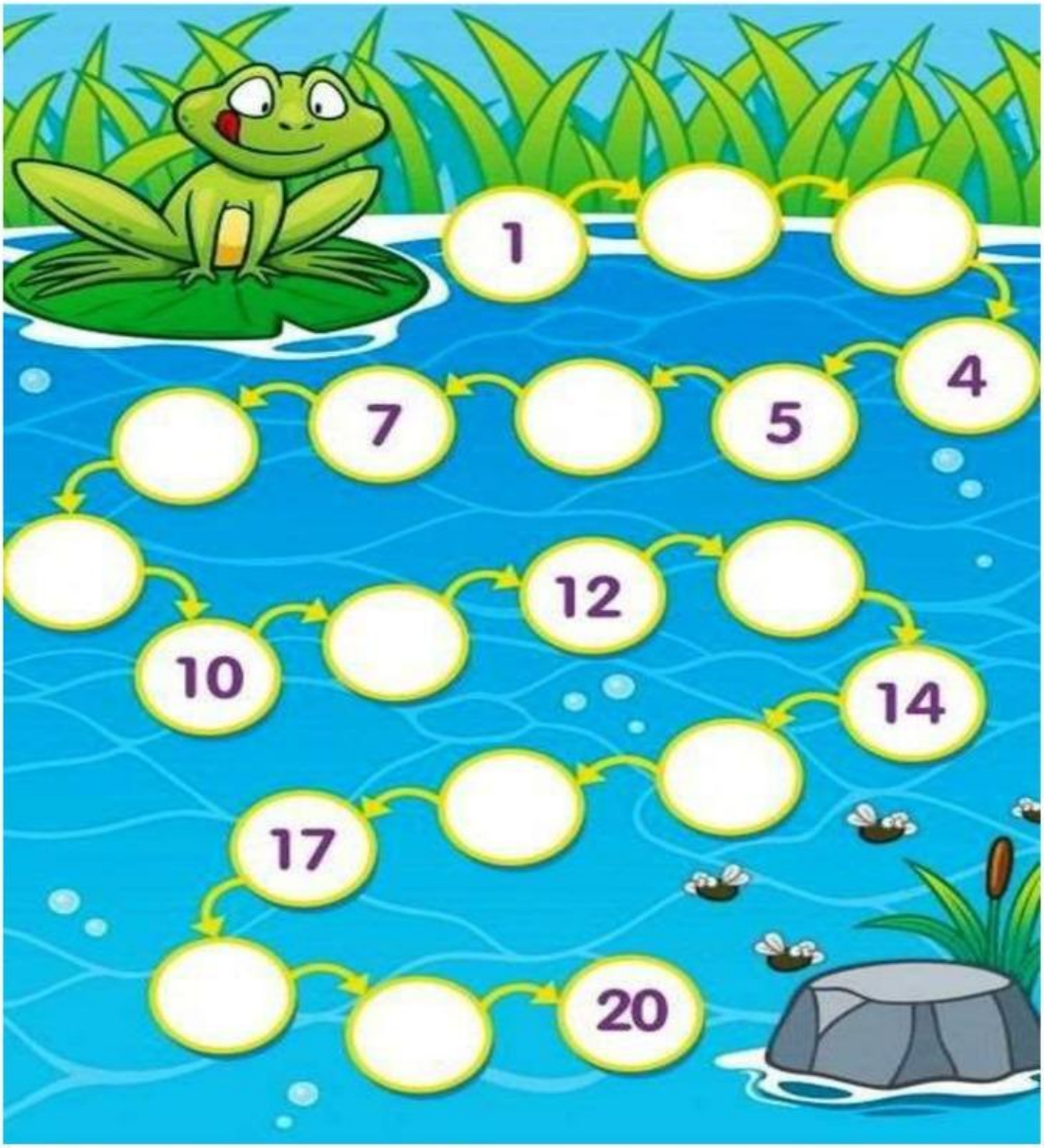

Cuente y arrastre los números al lugar donde van

19 6 3 16 8 13

15 18 9 2 11

LIVEWORKSHEETS

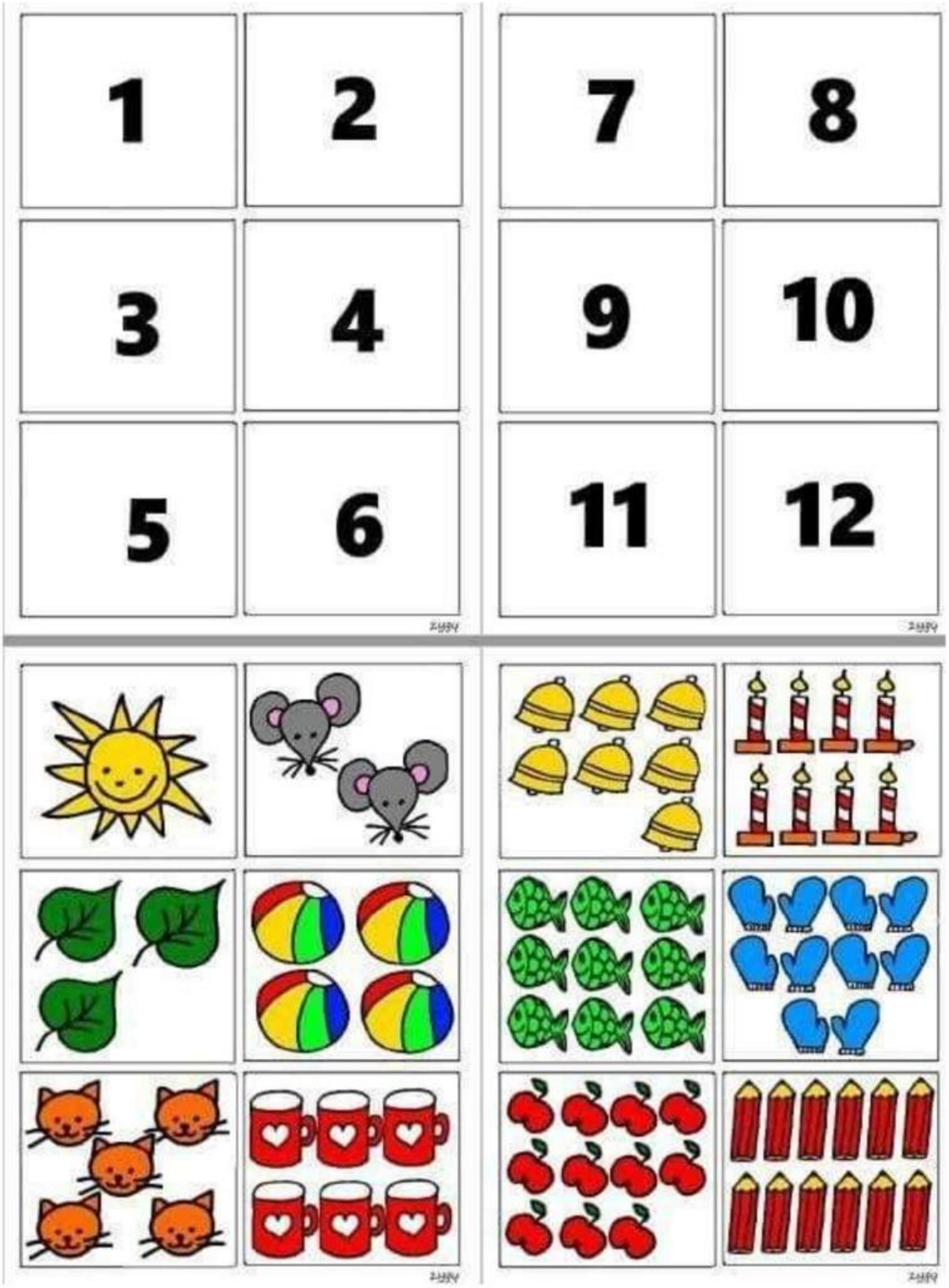

Cuente y arrastre cada cantidad a su respectivo número

LIVEWORKSHEETS

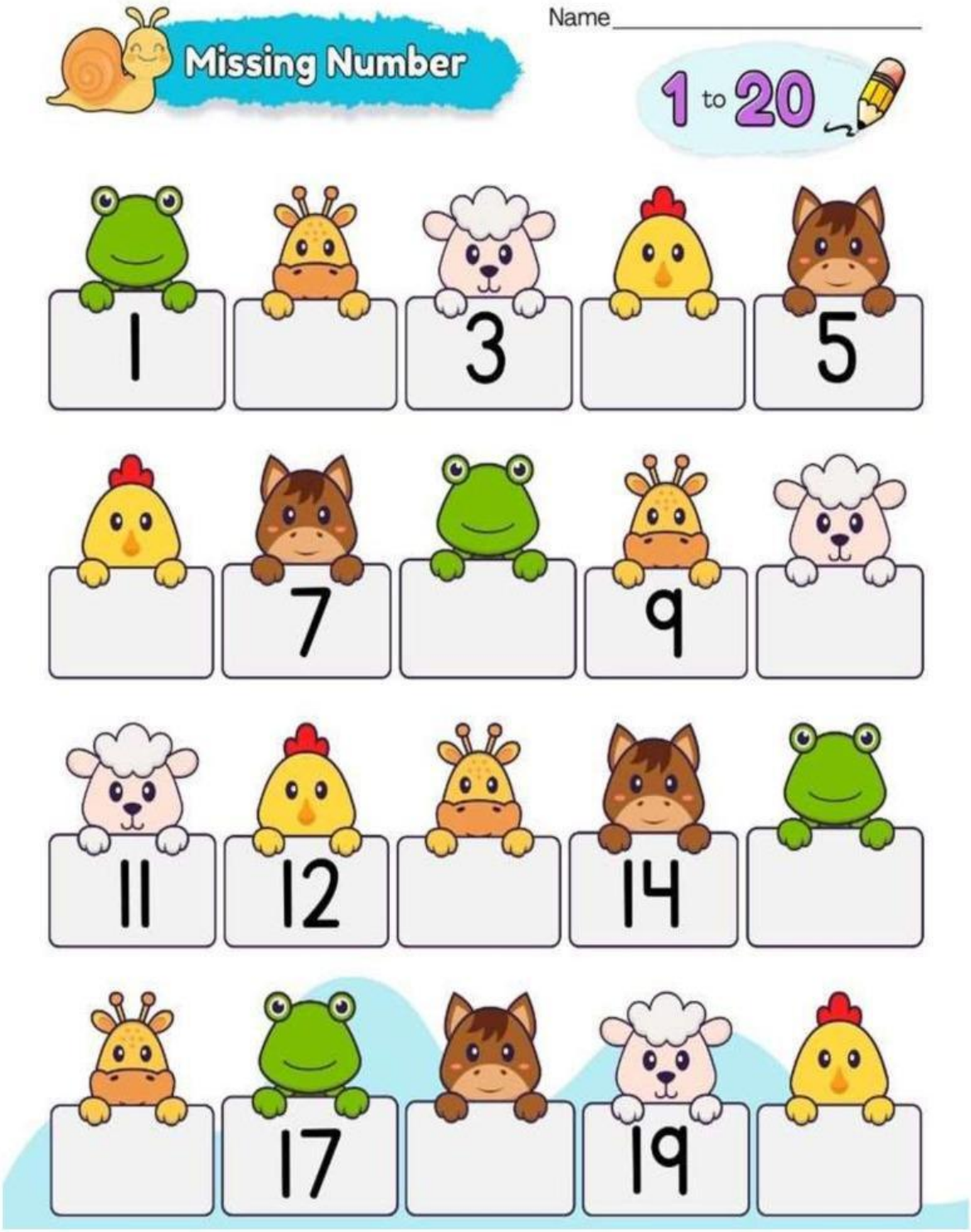

Cuente y escriba el número que hace falta

LIVEWORKSHEETS

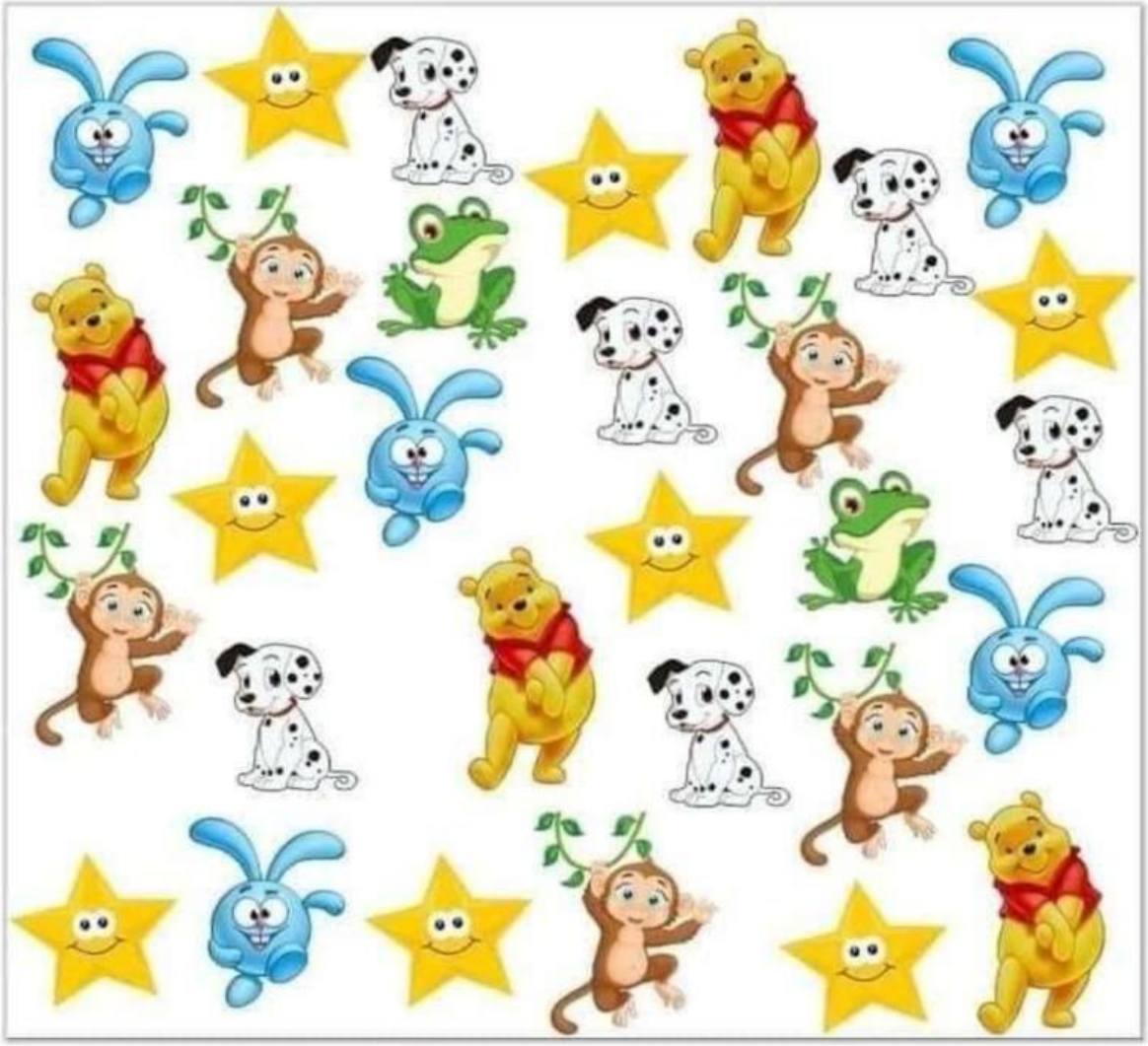

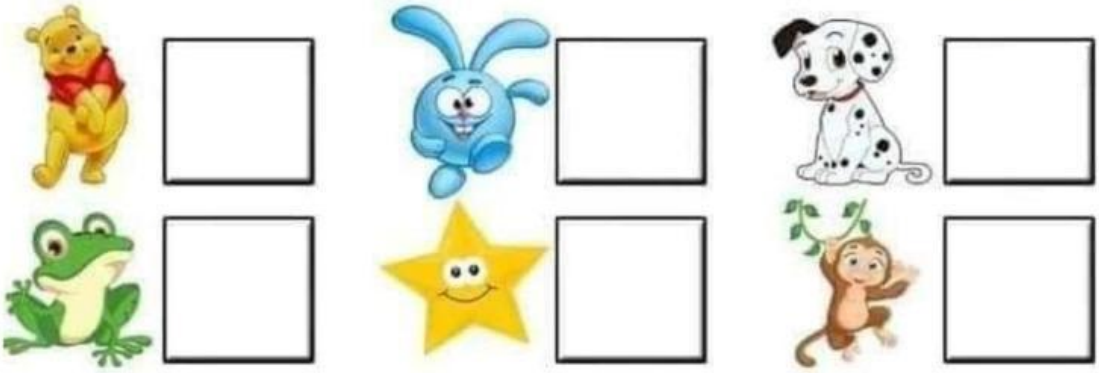

Cuente y escriba la cantidad de objetos que le piden

LIVEWORKSHEETS