Zakher KG

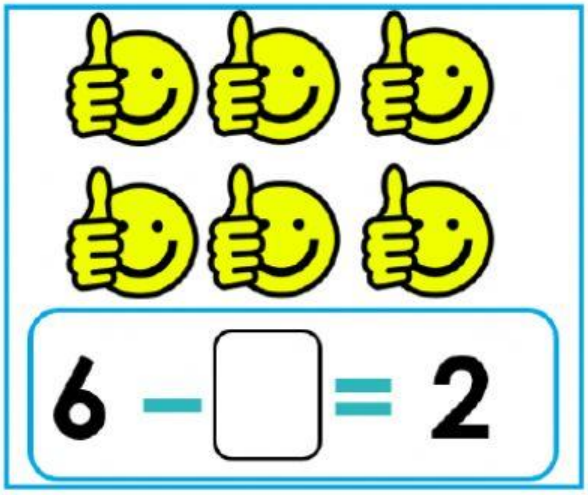

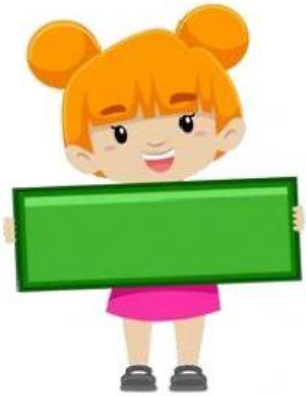

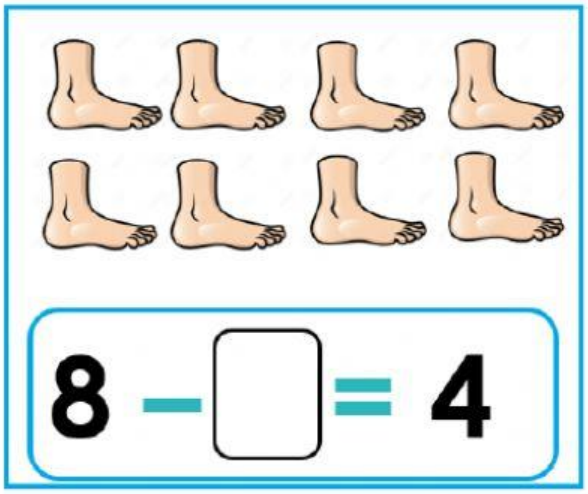

I can subtract and complete the subtraction problems through choosing the correct number.

Green Group

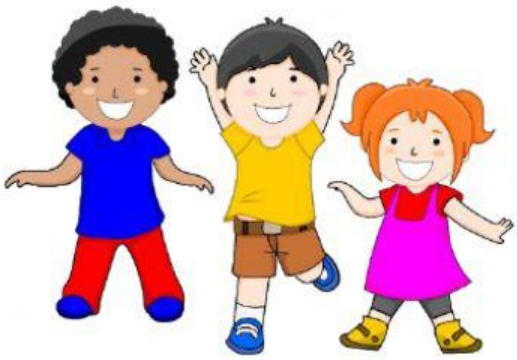

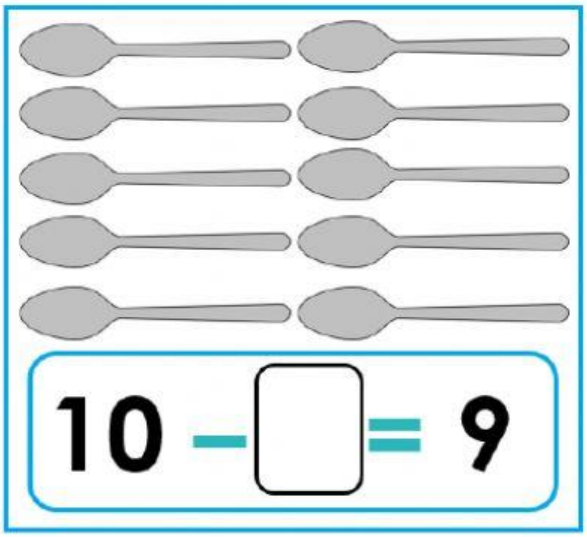

By Ms. Shaikha Alshamsi @ 2021

LIVEWORKSHEETS