19 Let's Decompose Numbers

1. How many squares are colored and how many are left to color? Complete.

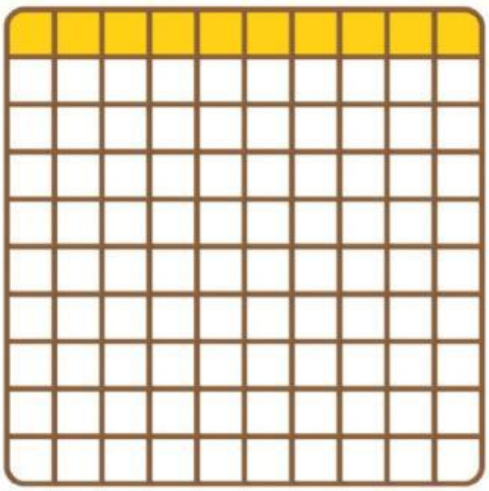

10 + ... = 100

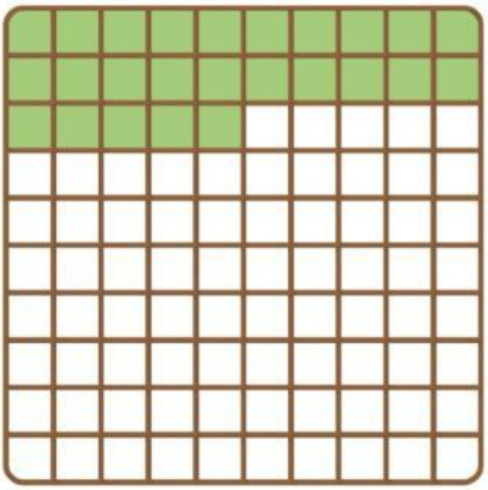

25 + ... = 100

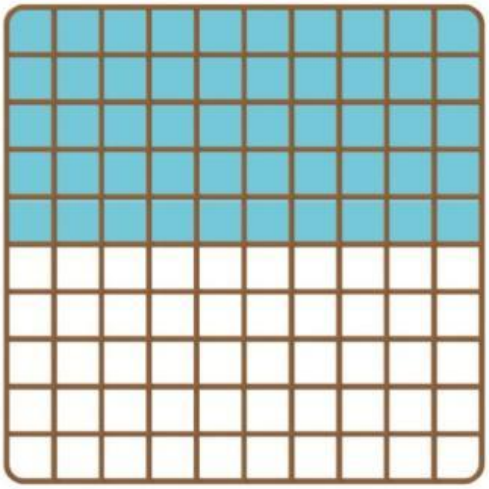

..... + ... = 100

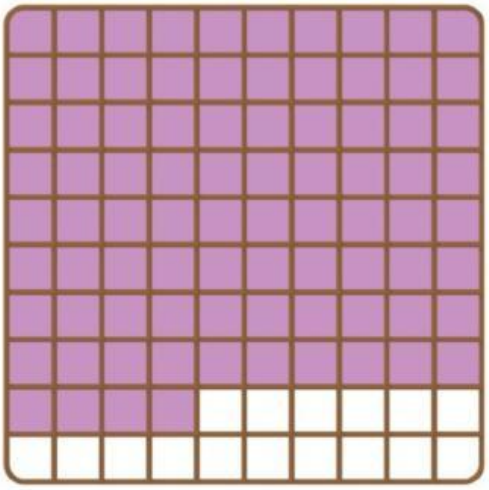

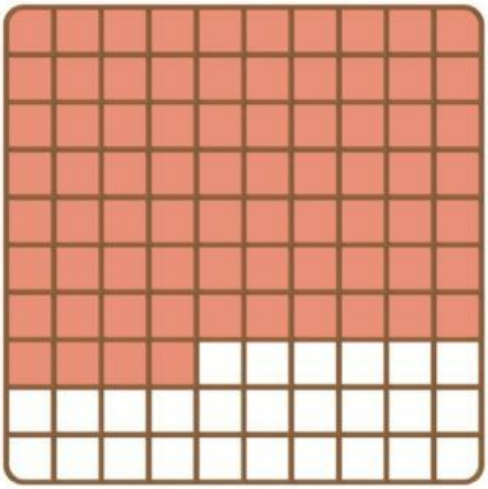

..... + ... = 100

LIVEWORKSHEETS

Date:

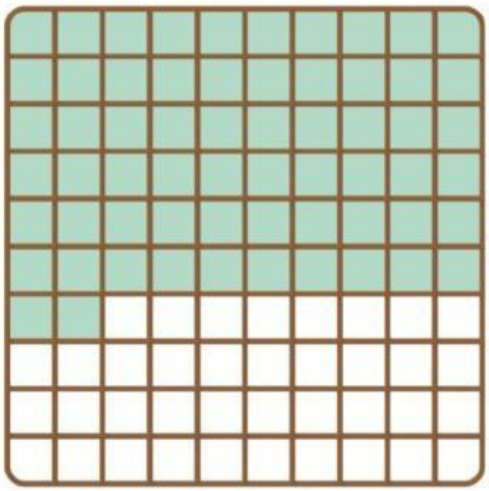

..... + ... = 100

..... + ... = 100

2. Complete the addition squares.

100	
50	

100	
80	

100	
	95

100	
	25

LIVEWORKSHEETS