UNIDADES CÚBICAS Y VOLUMEN DE PRISMAS

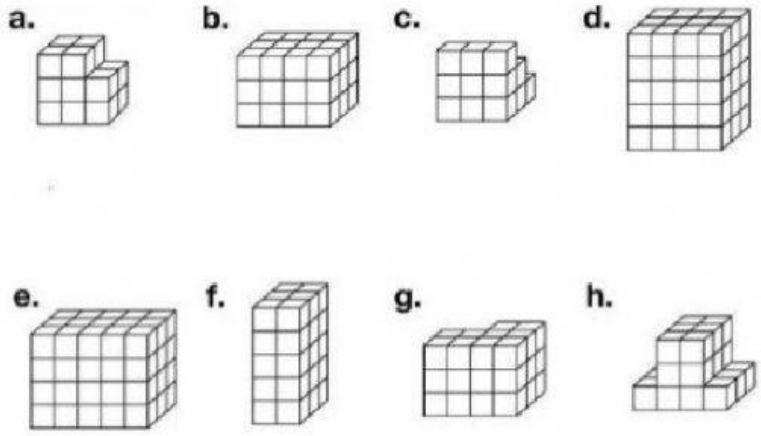

ESCRIBE LAS UNIDADES CÚBICAS QUE COMPONEN LAS SIGUIENTES COMPOSICIONES CÚBICA

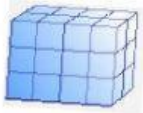	20 UNIDADES CÚBICAS
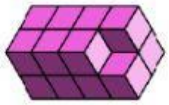	13 UNIDADES CÚBICAS
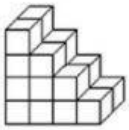	24 UNIDADES CÚBICAS
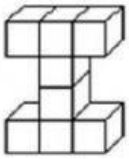	15 UNIDADES CÚBICAS
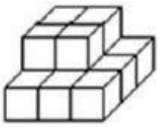	8 UNIDADES CÚBICAS

LIVEWORKSHEETS