Name: _____ Date: _____

The Time

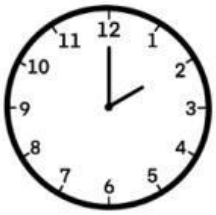

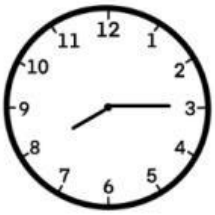

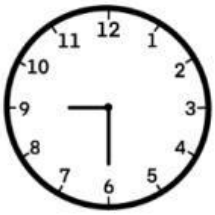

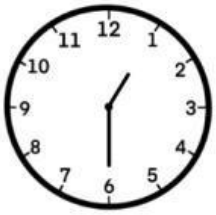

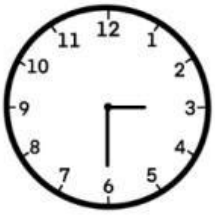

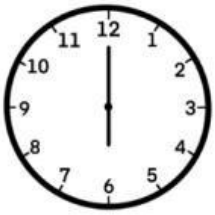

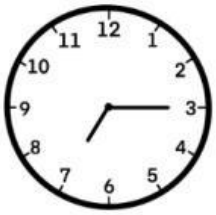

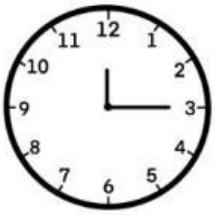

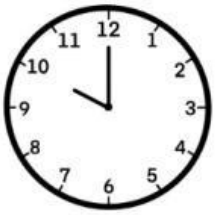

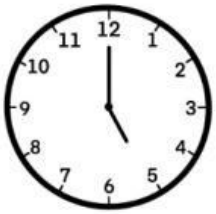

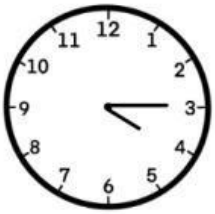

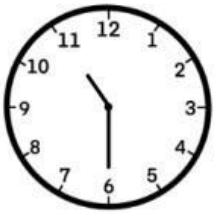

Look at the clocks and write the time in the correct place

Two o'clock	Quarter past four	Half past nine
Six o'clock	Quarter past seven	Half past one
Ten o'clock	Quarter past twelve	Half past three
Five o'clock	Quarter past eight	Half past eleven

LIVEWORKSHEETS

Name: _____ Date: _____

The Time

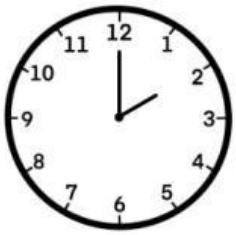

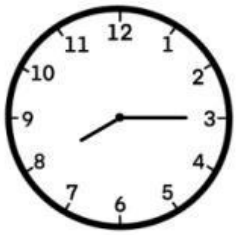

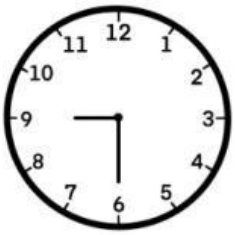

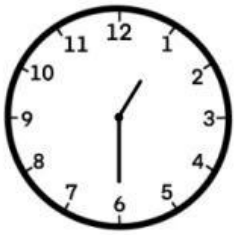

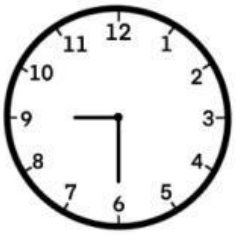

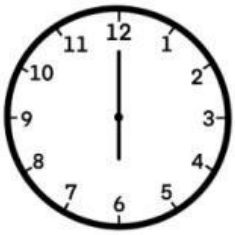

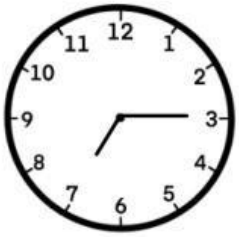

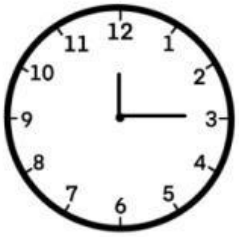

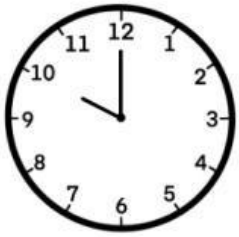

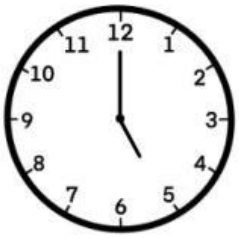

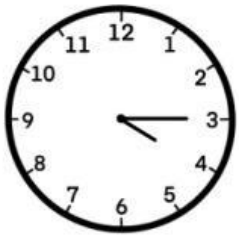

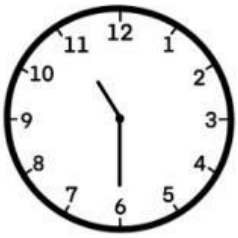

Look at the clocks and write the time in the correct place

LIVEWORKSHEETS