Name: _____ Grade 2 Science Homework

Gases, Liquids, and Solids

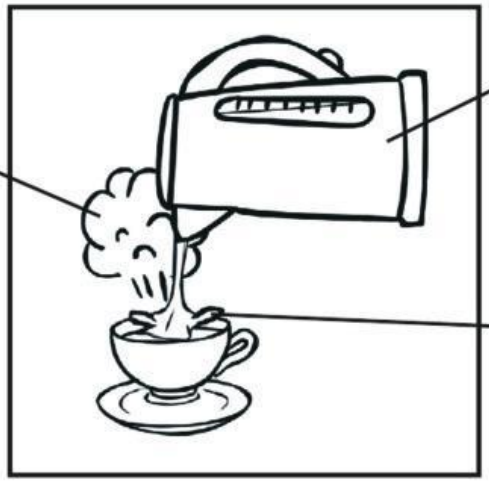

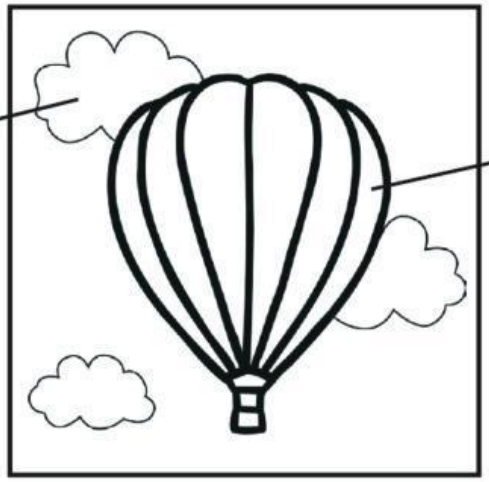

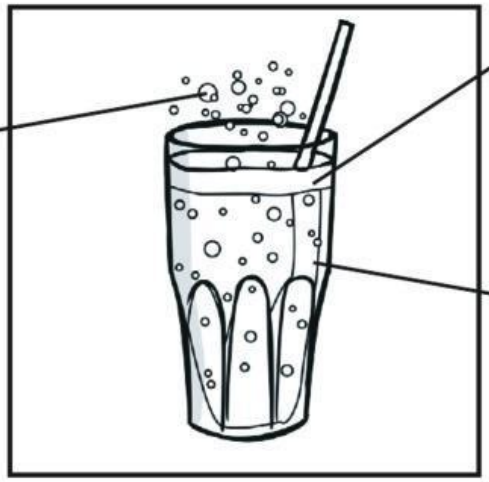

Look at the diagram below. Choose in each box whether the labelled part is a gas, liquid or a solid.

LIVEWORKSHEETS