1. Can you fill in the missing numbers in these pieces snipped from number squares? Don't forget you can have number squares that are bigger than 0-100

1.

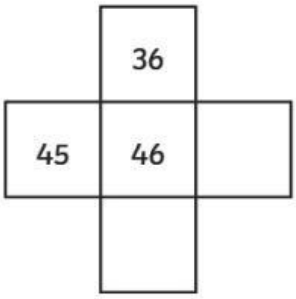

2.

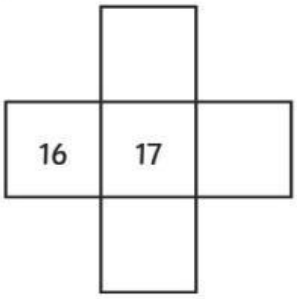

3.

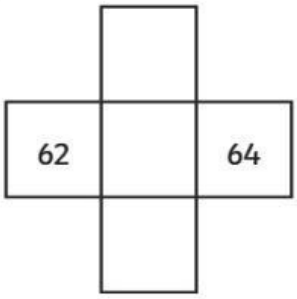

4.

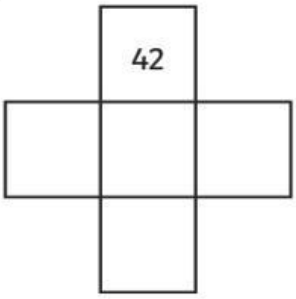

5.

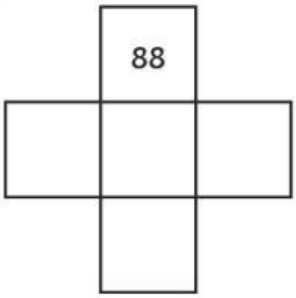

6.

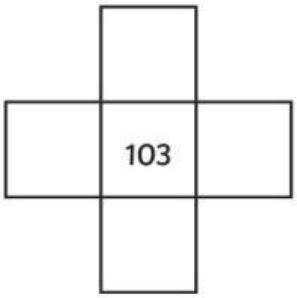

7.

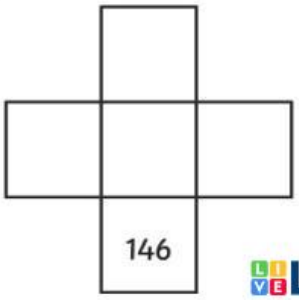

8.

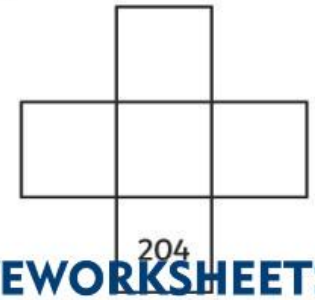

LIVEWORKSHEETS

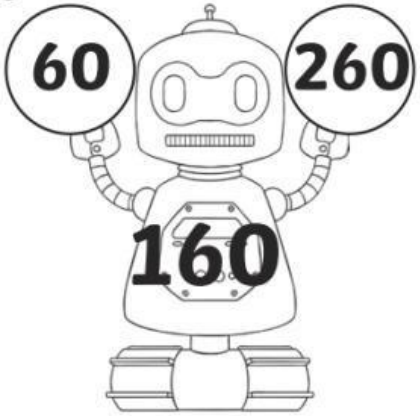

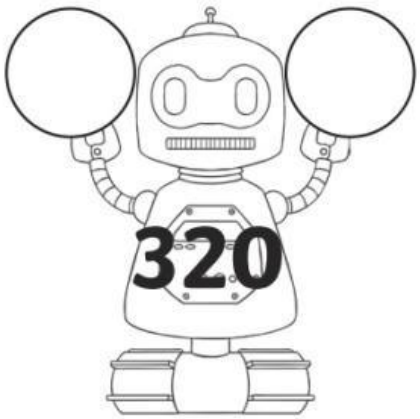

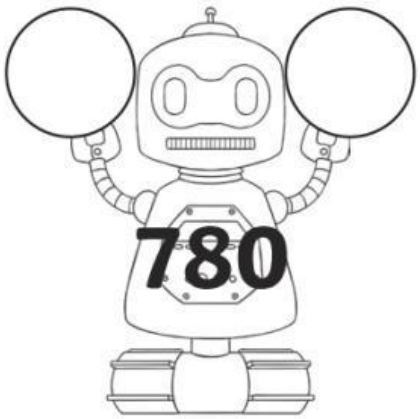

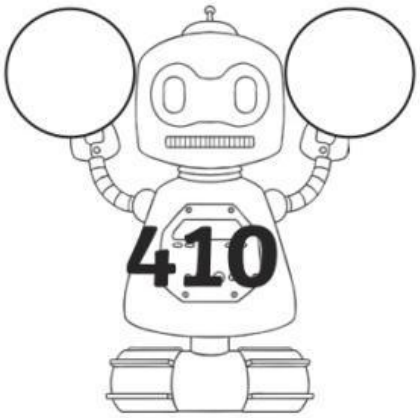

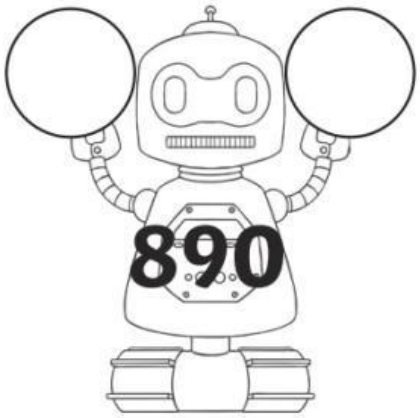

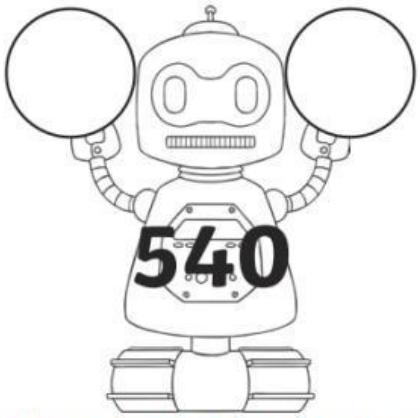

Can you find 100 more that and 100 less that the number in the robot's tummy?

E.g.

LIVEWORKSHEETS