Viernes 2 de octubre de 2020

Matemáticas 1°A

I. Cuenta los puntos de los dados y resuelve las sumas.

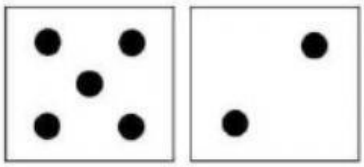 5+2=	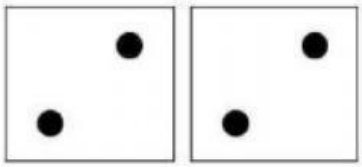 2+2=
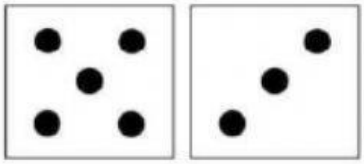 5+3=	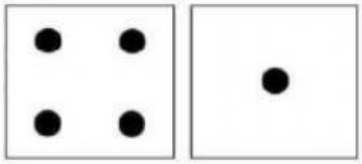 4+1 =
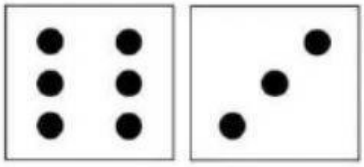 6+3=	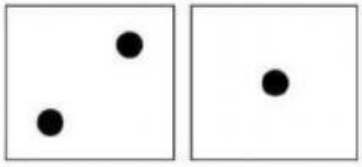 2+1 =

LIVEWORKSHEETS