NAMA : YOSI MELANI KRISTINAWATI

NIM : 2130202121 36

ROMBEL : D

UAS ITC

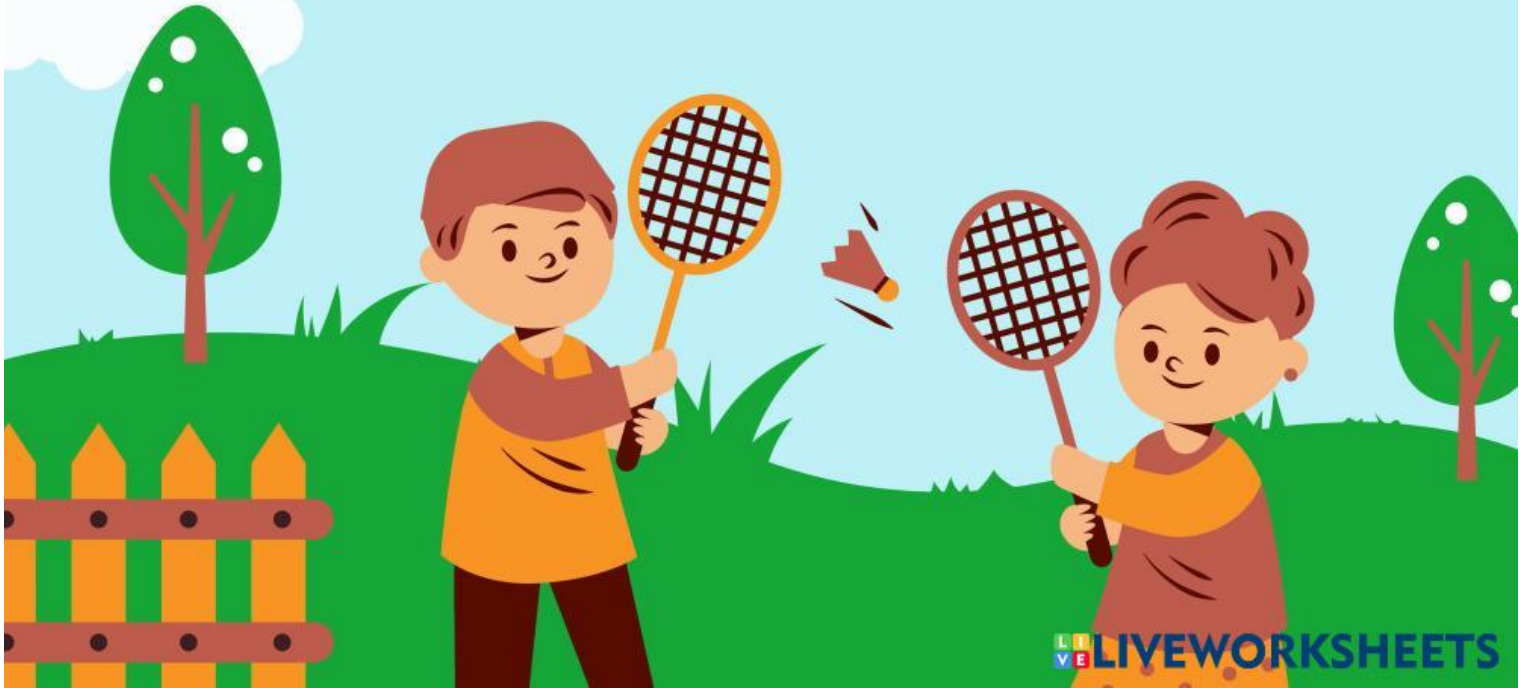

LIVEWORKSHEETS

LKPD

LEMBAR KERJA PESERTA DIDIK

PENJUMLAHAN & PENGURANGAN

NAMA :

KELAS :

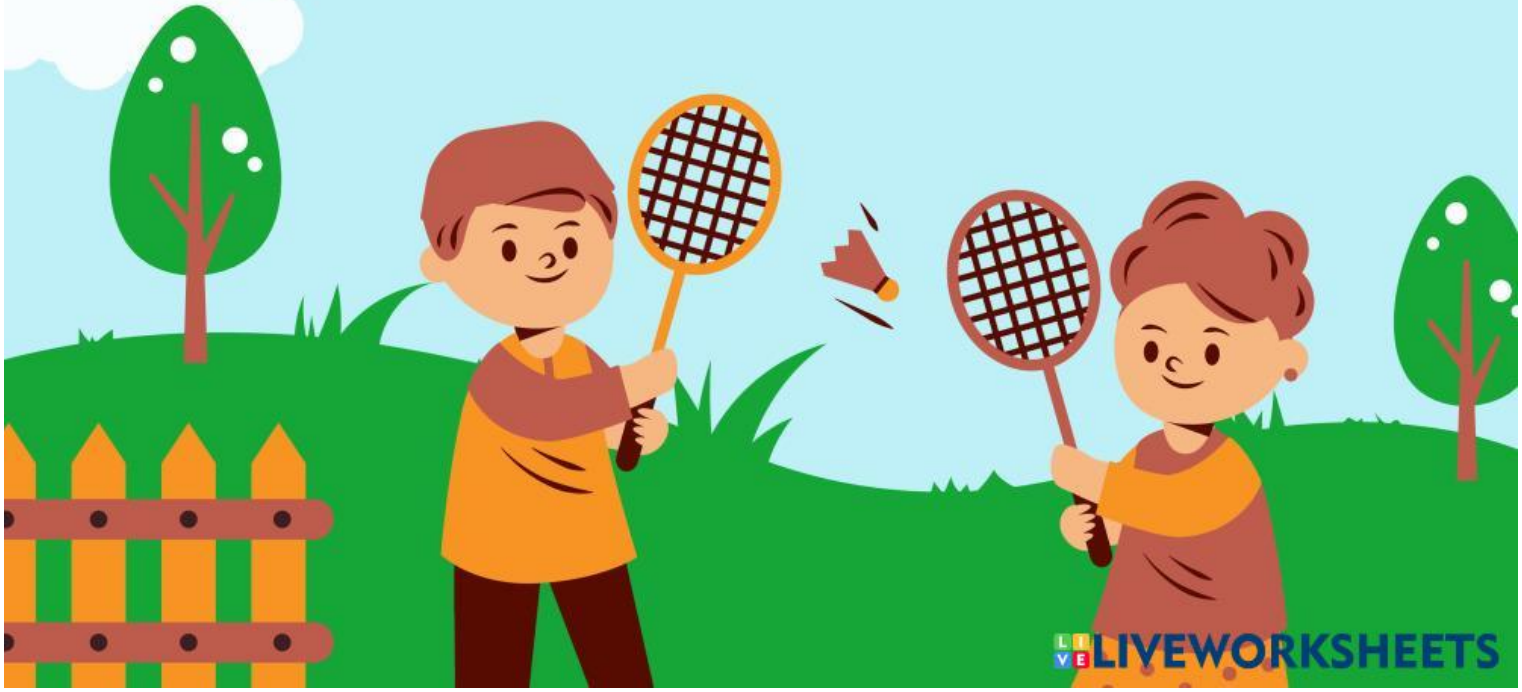

LIVEWORKSHEETS

SOAL PILIHAN GANDA

PILIHLAH JAWABAN YANG BENAR

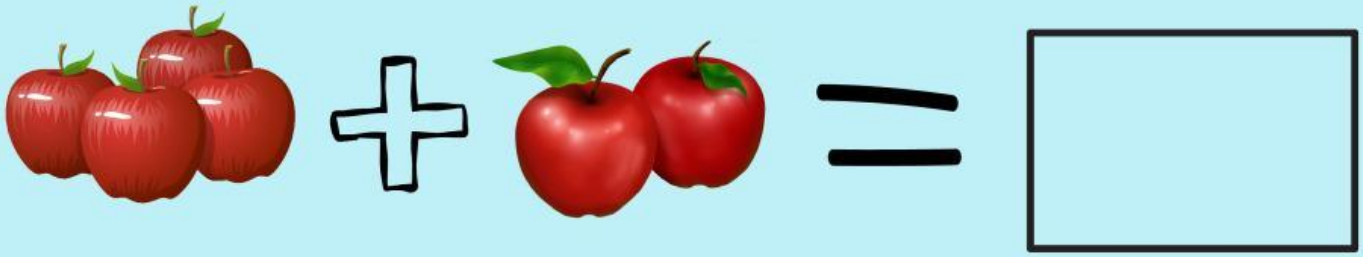

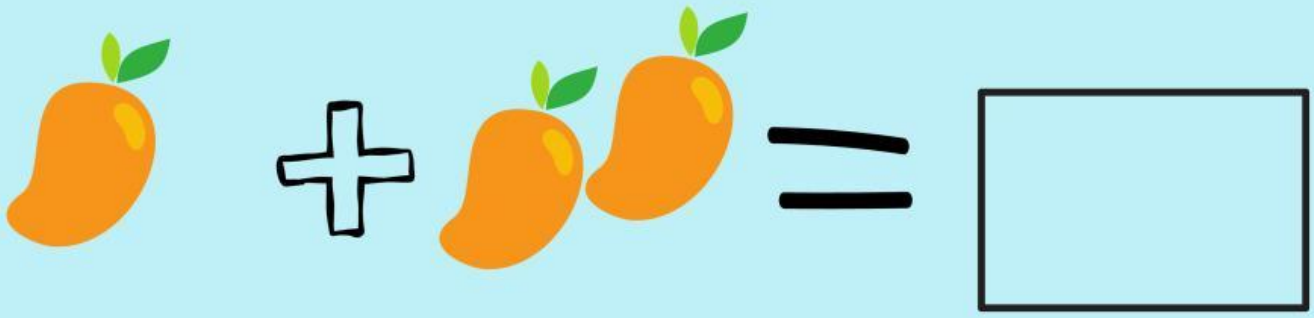

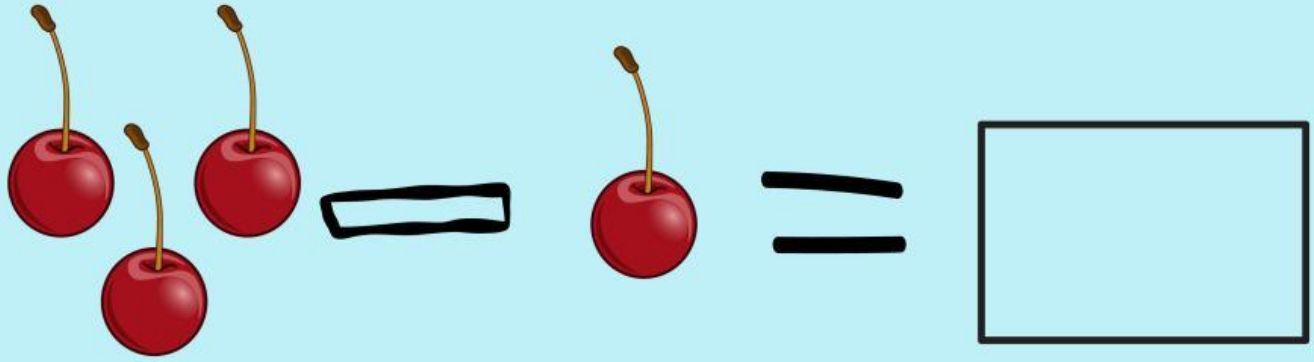

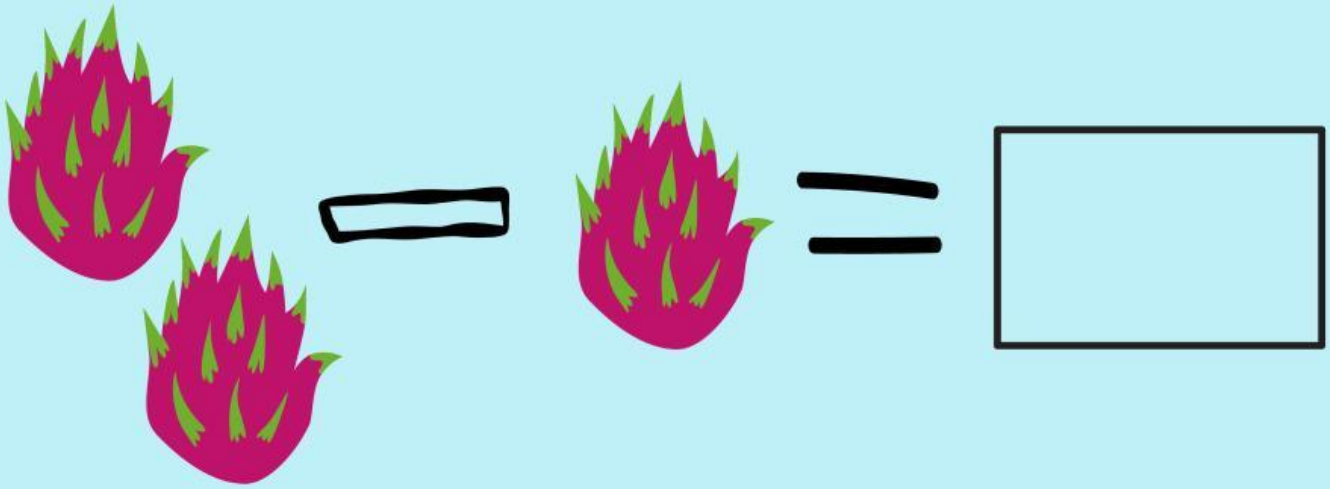

LIVEWORKSHEETS

SOAL MENJODOHKAN

JODOHKAN JUMLAH GAMBAR KE ANGKA YANG TEPAT

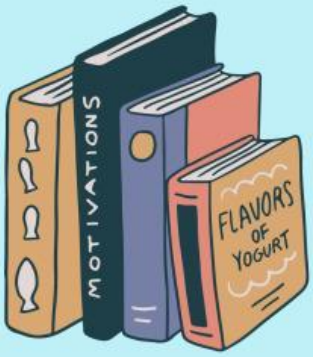

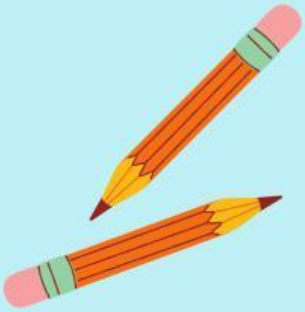

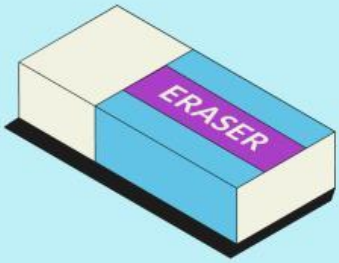

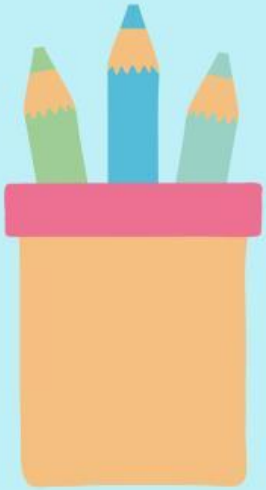

3

1

4

2

LIVEWORKSHEETS

SOAL ISIAN SINGKAT

AYO MENGHITUNG!

4 + 1 = □

2 + 3 = □

6 − 4 = □

8 − 5 = □

LIVEWORKSHEETS

SPEAK

SEBUTKAN JUMLAH GAMBAR DI BAWAH INI

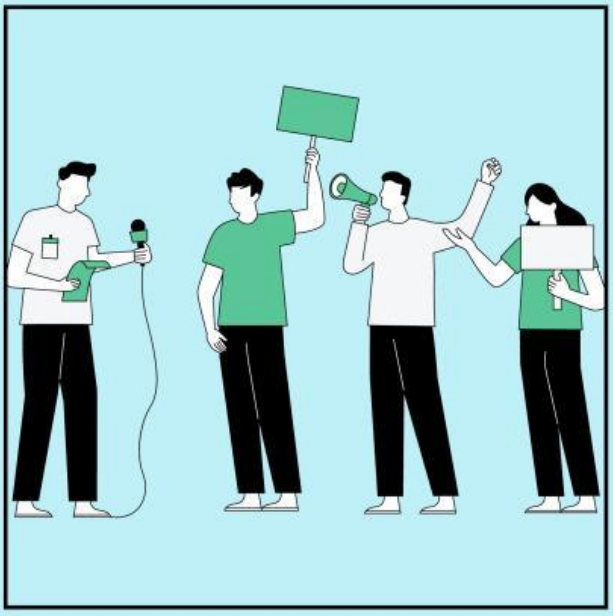

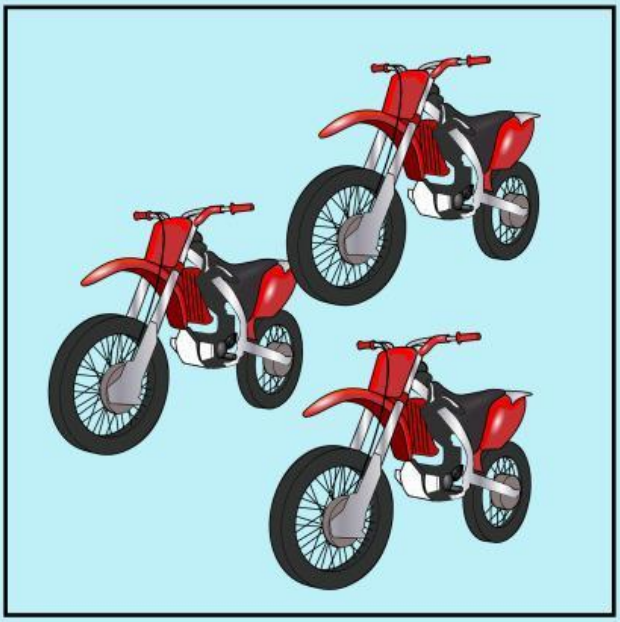

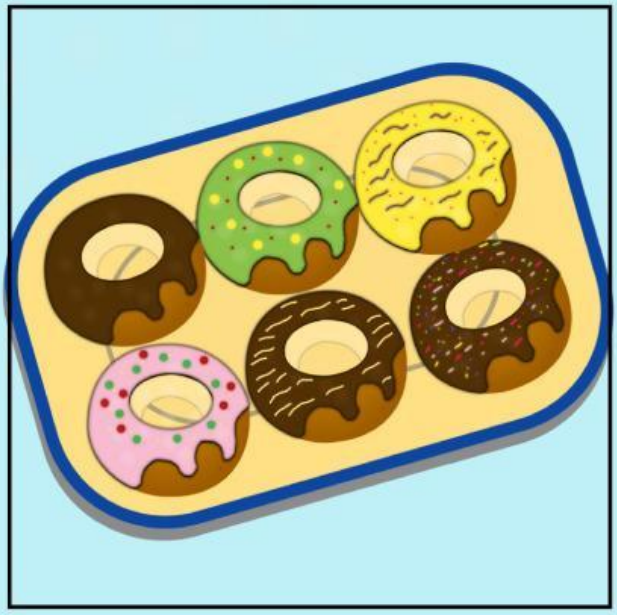

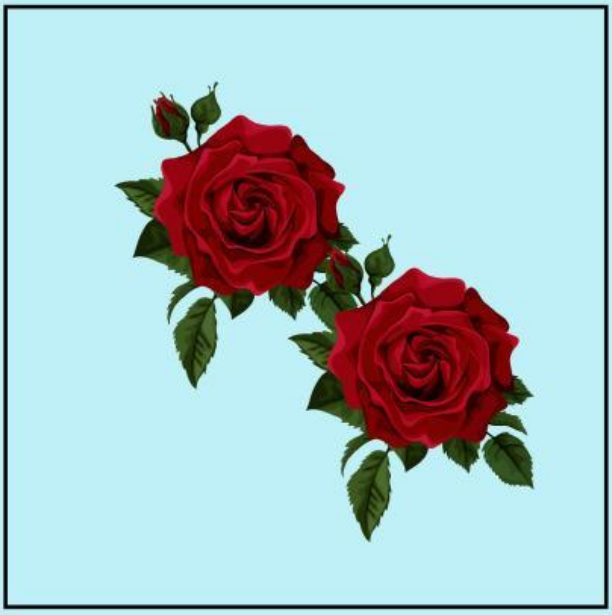

LIVEWORKSHEETS

DRAG & DROP

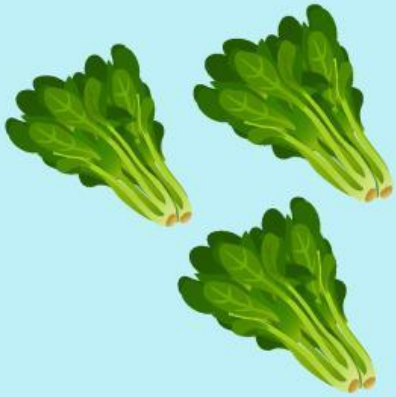

GESER ANGKA BERIKUT PADA SOAL YANG TEPAT

=

8

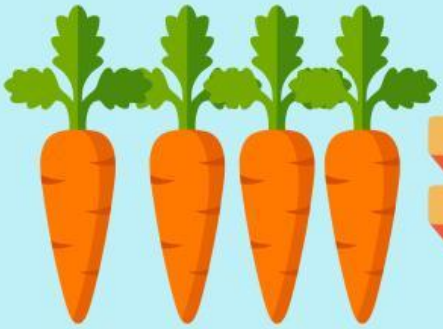

=

2

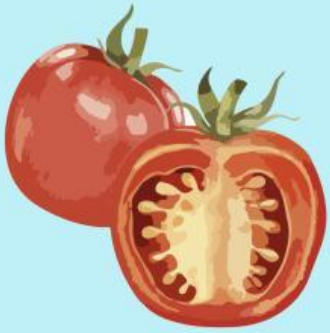

=

4

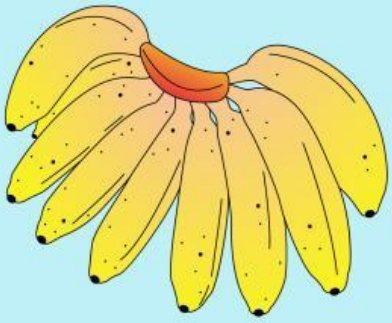

=

3

LIVEWORKSHEETS