Rote and Rational Counting Worksheet

Name:.....

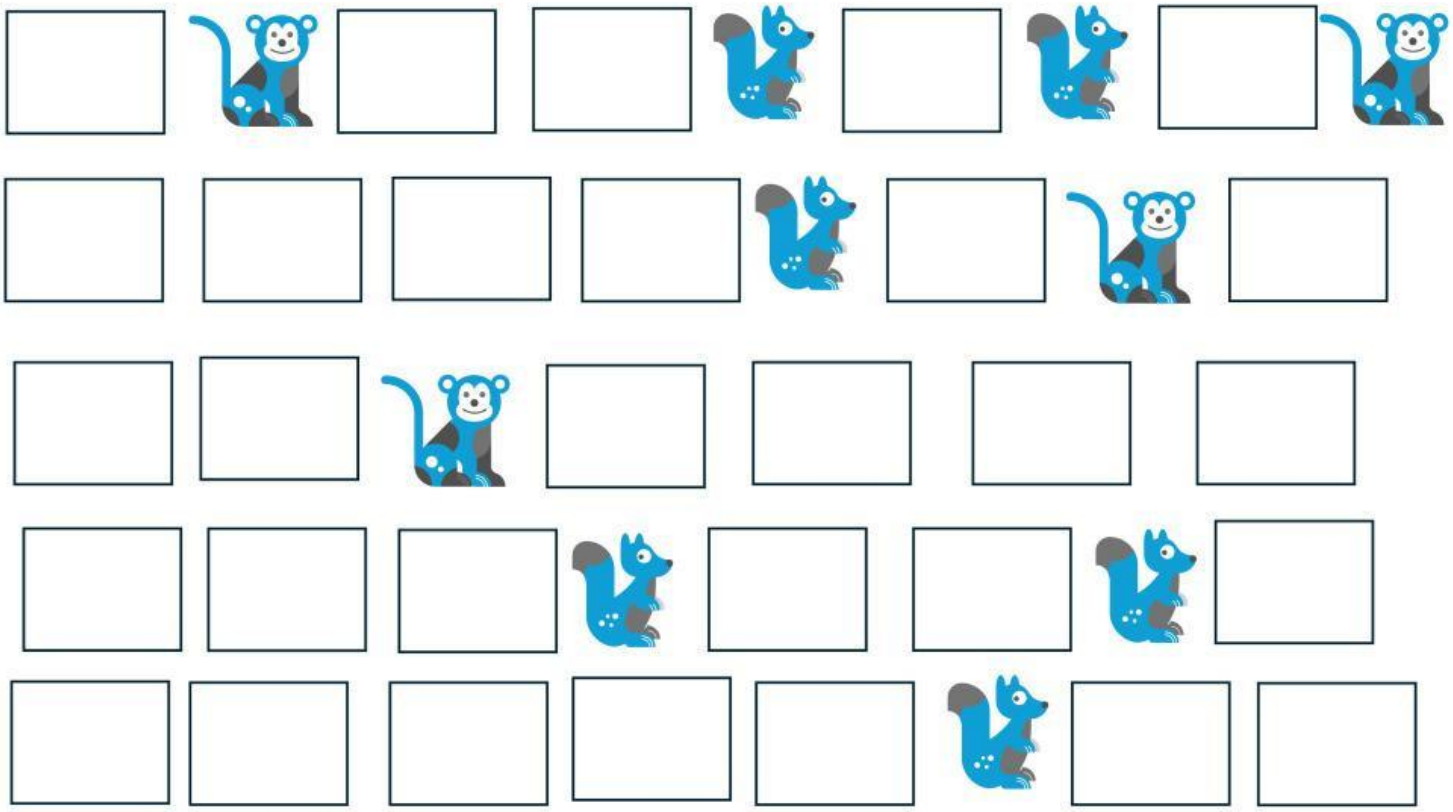

Write from 1 to 30

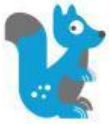

How many squirrels were seen up?

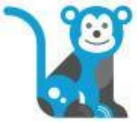

How many Monkeys were seen up above?

Latefh Salem

H00468882

LIVEWORKSHEETS