ADUNAREA CU O UNITATE

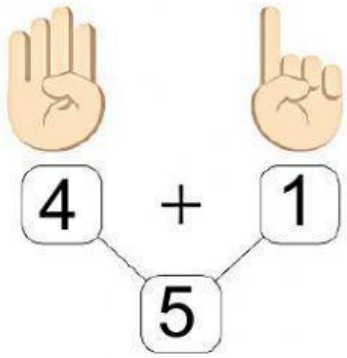

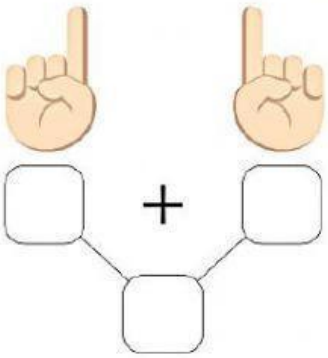

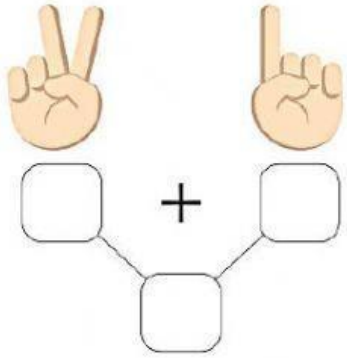

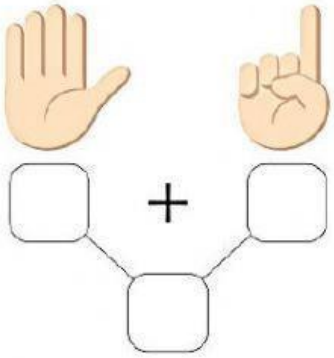

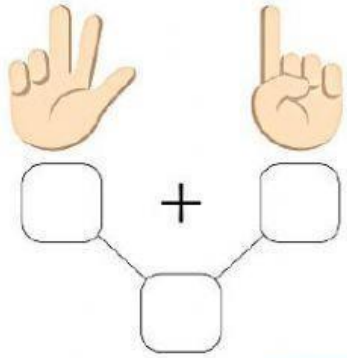

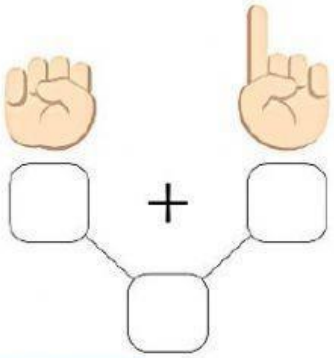

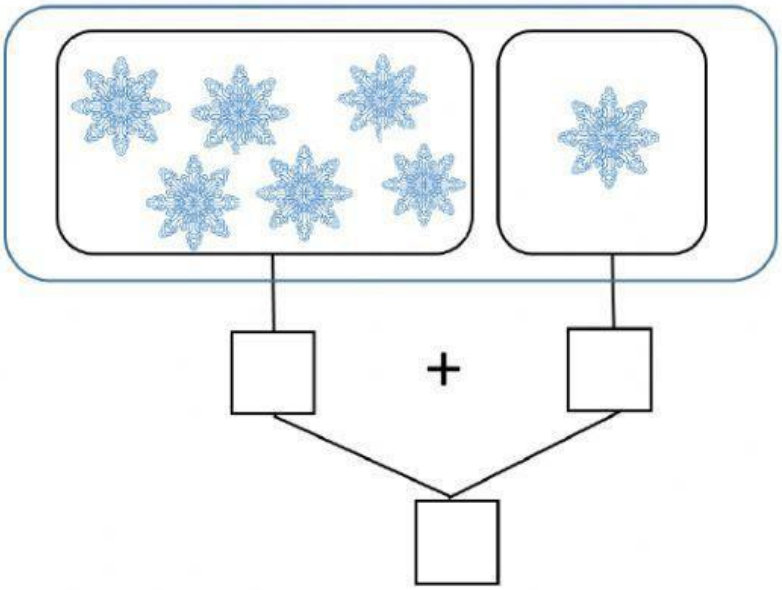

Calculează, folosindu-te de imagini.

LIVEWORKSHEETS