3. Fun with numbers

WORKSHEET - 1

SUBJECT : MATHS CLASS : II

NAME : _____ DATE : _____

I. FILL IN THE BLANKS:

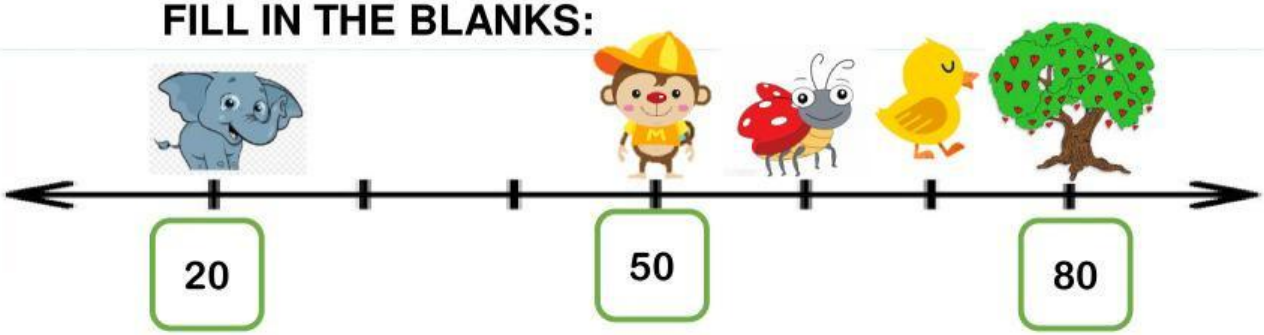

1. 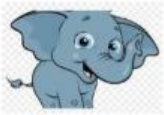 is on the number _____

2. 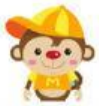 is on the number _____

3. 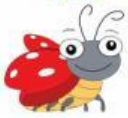 is on the number _____

4. 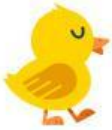 is on the number _____

5. 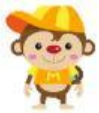 needs _____ hops to reach the 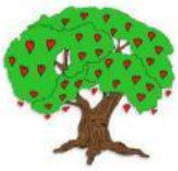

6. After 4 hops forward 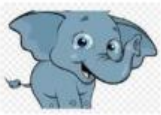 reach the number _____

7. 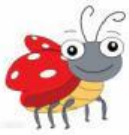 needs _____ hops to reach the 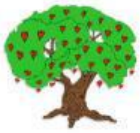

8. After 1 hop forward duck reaches the number _____

9. 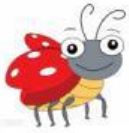 needs _____ hop backward to reach the number 40

LIVEWORKSHEETS