What is the difference between 2D and 3D?

Activity 13

Interactive

Complete the activity below by matching the 2D shape with its 3D pair.

Shape		Name
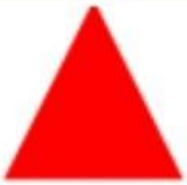 Triangle		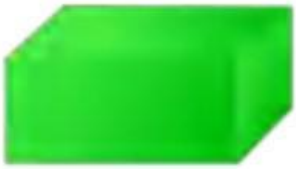 Cuboid
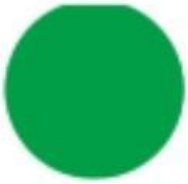 Circle		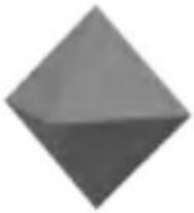 Diamond
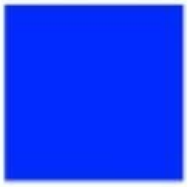 Square		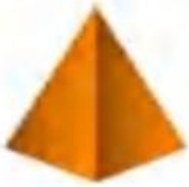 Pyramid
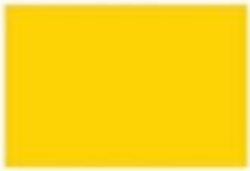 Rectangle		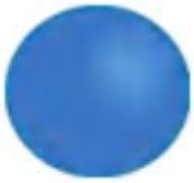 Sphere
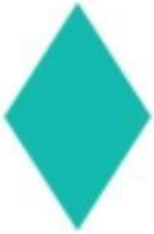 Rhombus		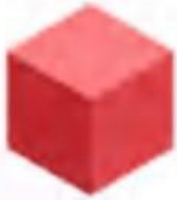 Cube

LIVEWORKSHEETS