Data and Numbers

i'm lovin' it

Part 1

LIVEWORKSHEETS

Venn Diagram

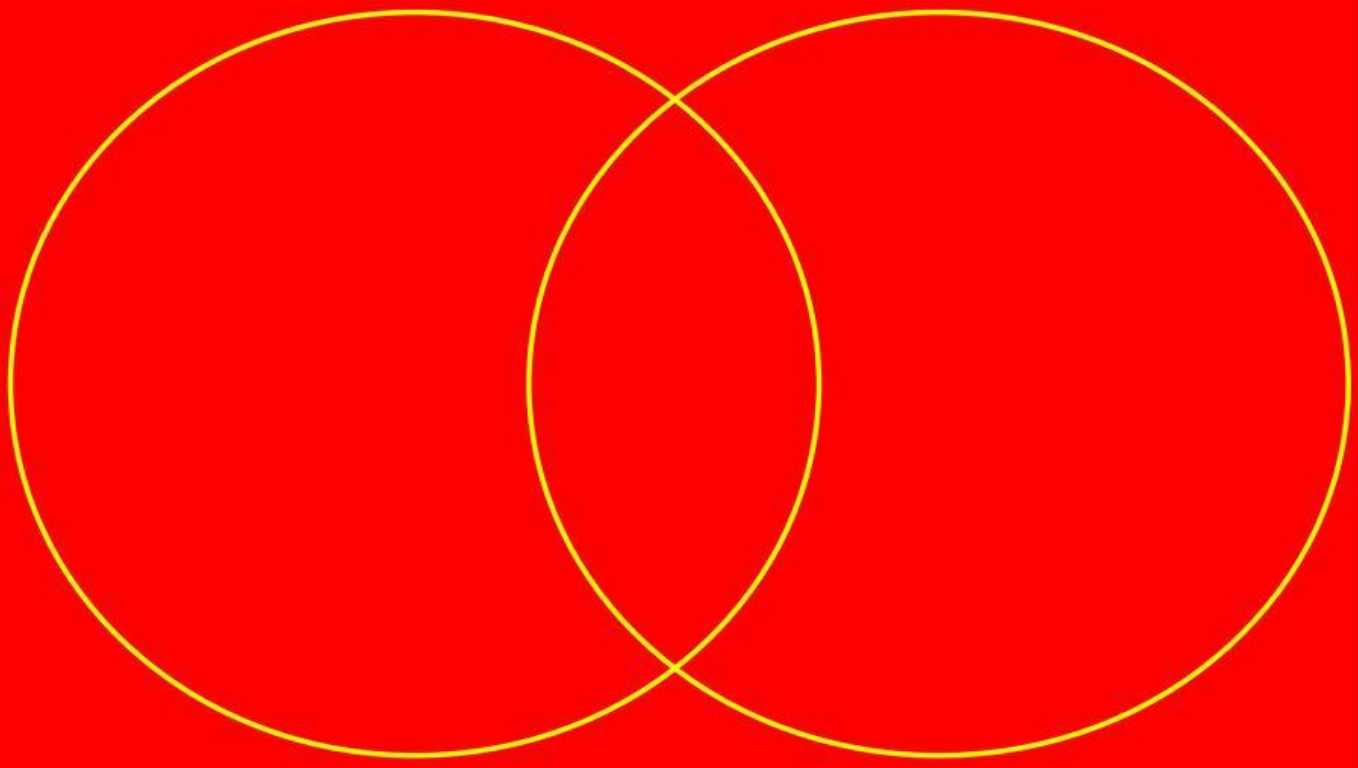

i'm lovin' it

12 27 6 18 9 45

Multiples Of 9

Factors Of 36

Multiples = Numbers in the times table.

Factors = Numbers we can multiply together to make a specific number.

LIVEWORKSHEETS

Venn Diagram

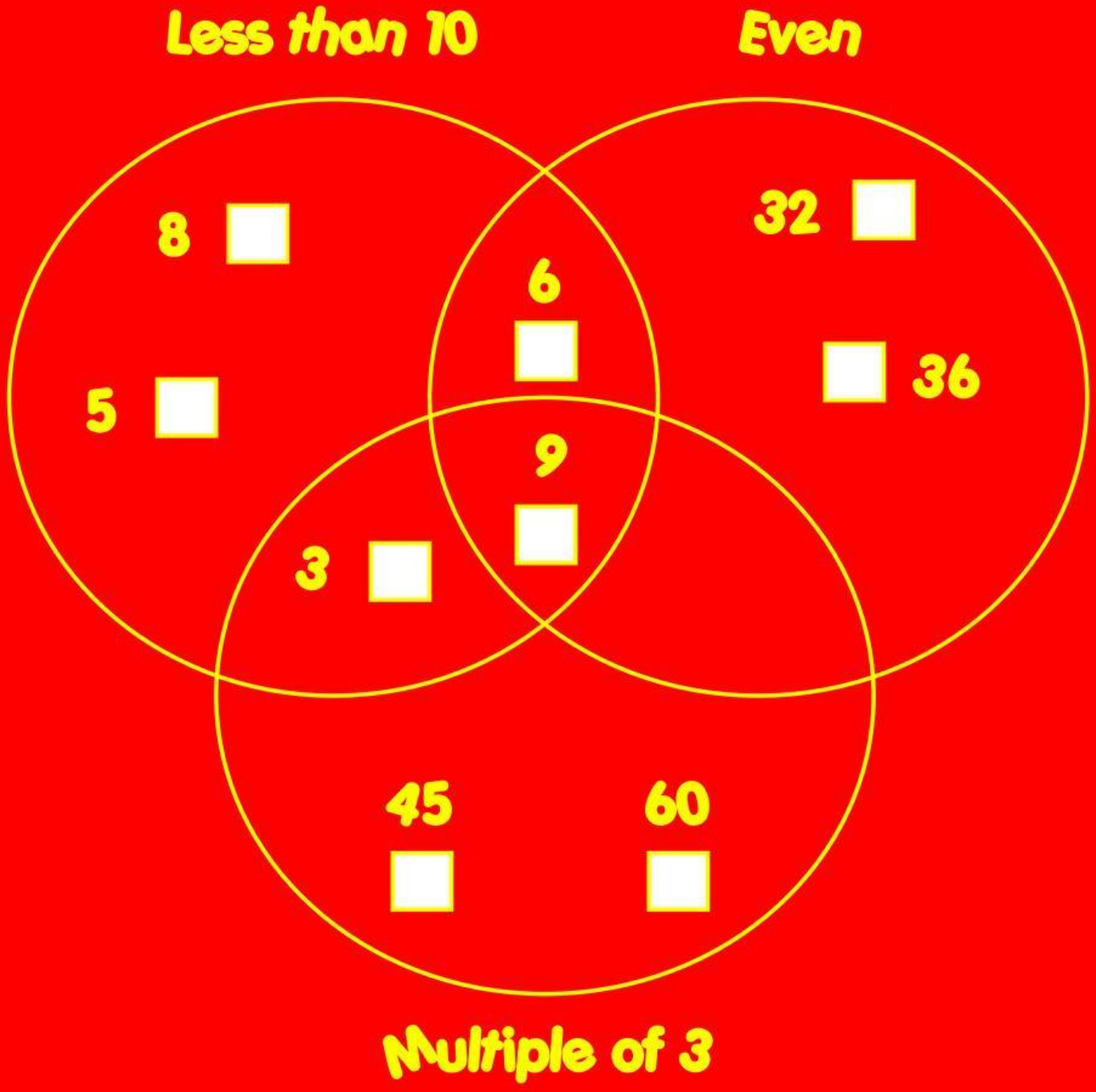

i'm lovin' it

Put a X inext to the numbers that are in the WRONG place on the Venn diagram.

LIVEWORKSHEETS

Caroll Diagram

i'm lovin' it

	Likes Big Macs	Doesn't like Big Macs
Likes Nuggets	Ricky	Bubbles
Doesn't like Nuggets	Randy	Julian

Does Bubbles like Big Macs?	
Does Ricky like Nuggets?	
Who likes Big Macs and Nuggets?	
Who likes Big Macs but doesn't like Nuggets?	

LIVEWORKSHEETS

Pictogram

i'm lovin' it

Food	Number of Votes
Big Mac	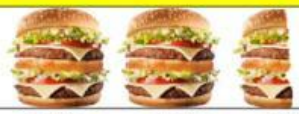
Chicken Burger	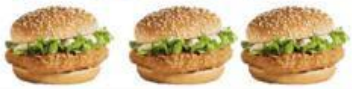
Chicken Nuggets	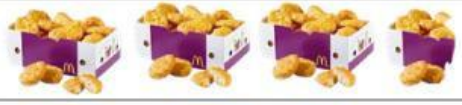
Fillet O Fish	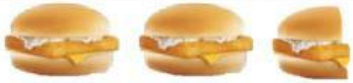

Which food got the most votes?

Six people voted for Chicken Burger. How much is each picture?

Which two foods had the same amount of votes.

Which other type of chart could we use?

Bar Chart ☐ ☐ Venn

LIVEWORKSHEETS