Odd and Even Numbers

LIVEWORKSHEETS

Count the blocks and write the number.
Choose odd or even.

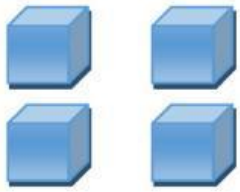	____	odd even

LIVEWORKSHEETS

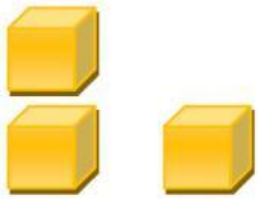	____	odd even

LIVEWORKSHEETS

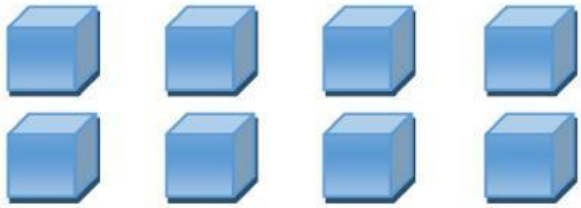	____	odd even

LIVEWORKSHEETS

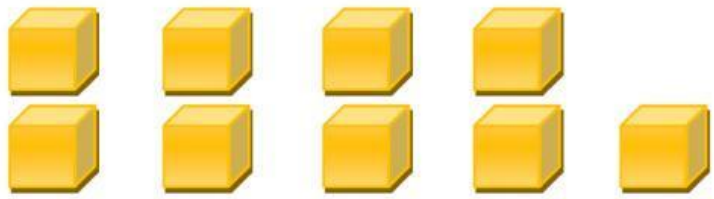	____	odd even

LIVEWORKSHEETS

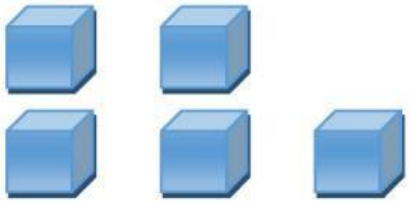	____	odd even

LIVEWORKSHEETS

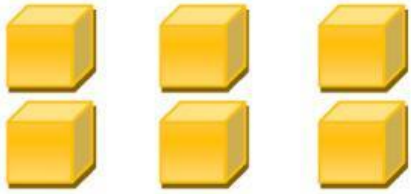	____	odd even

LIVEWORKSHEETS