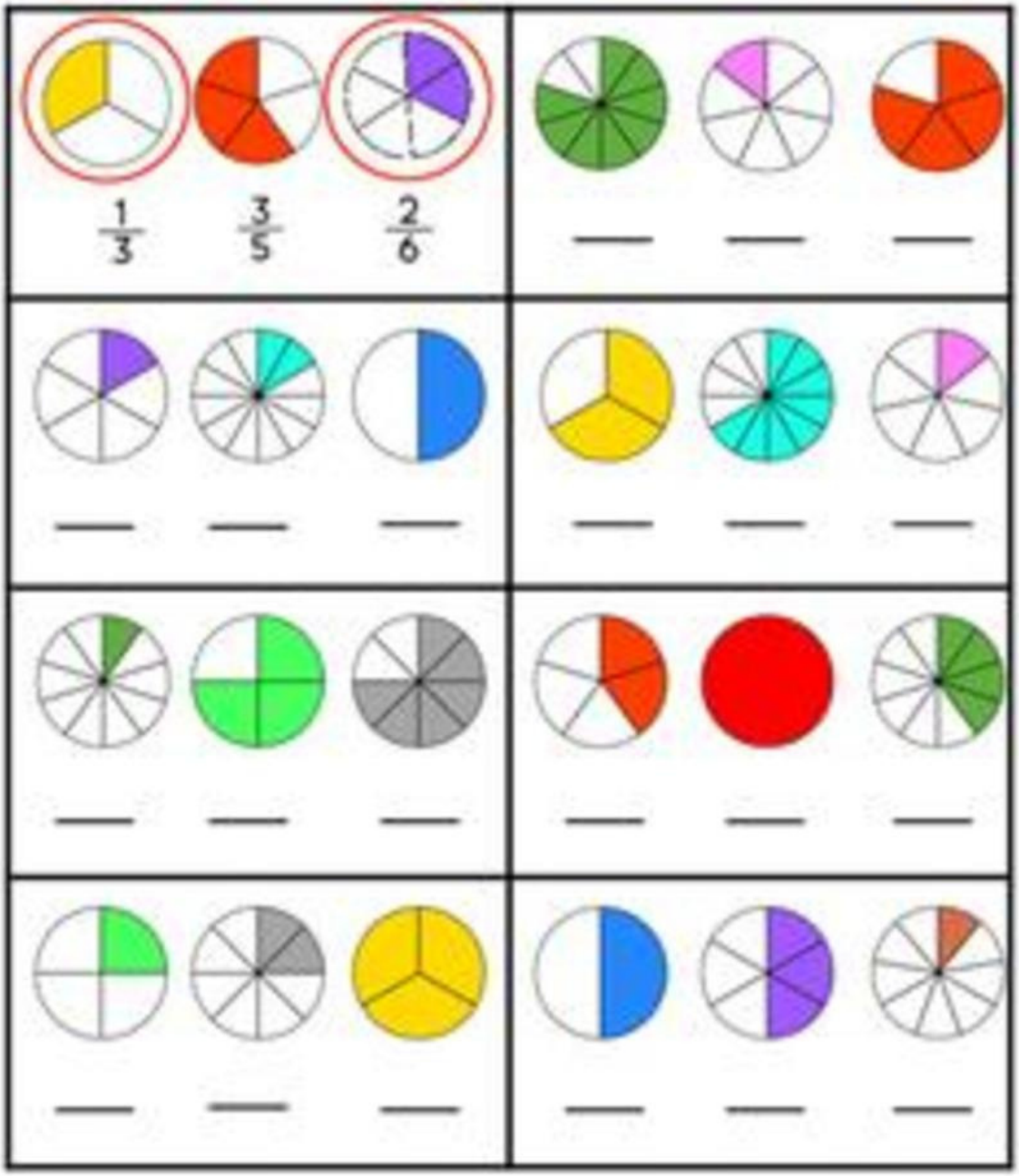

Write the fraction represented by the model

LIVEWORKSHEETS