13. So Many Toys

Name: _____ class 1 (Maths)

Choose the right option

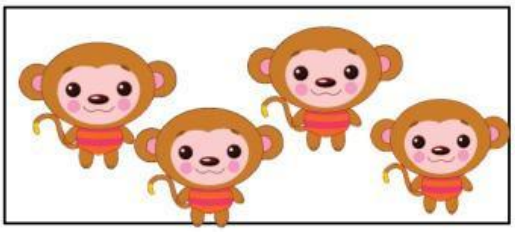

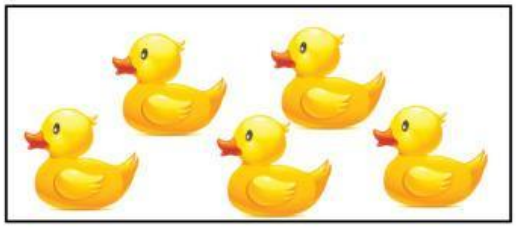

The number of 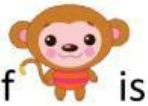 is _____ the number of 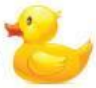

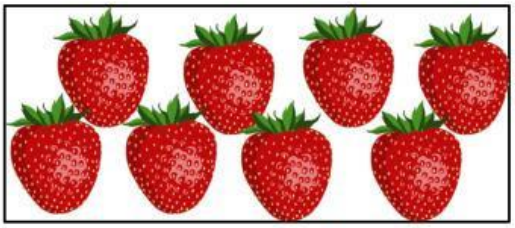

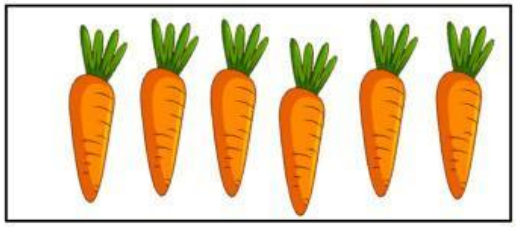

The number of 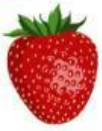 is _____ the number of 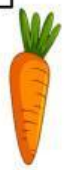

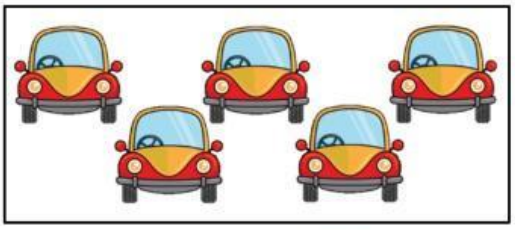

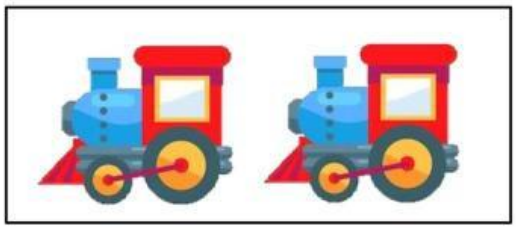

The number of 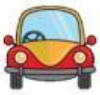 is _____ the number of 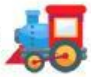

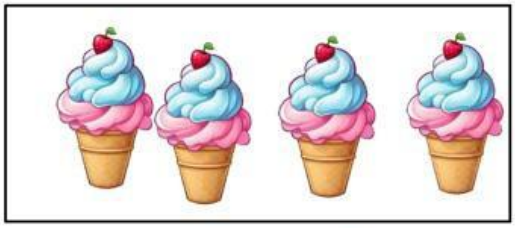

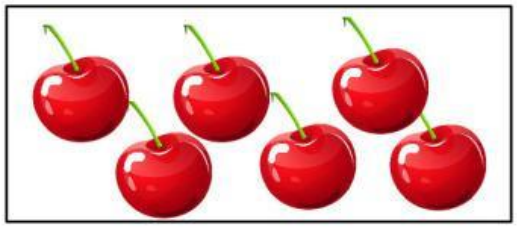

The number of 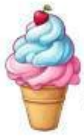 is _____ the number of 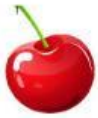

LIVEWORKSHEETS