Mathematics

Complete the table below.

| Solid Shape | Number of Faces | Number of Edges | Number of Vertices |
|---|---|---|---|
| 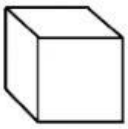 | _____ | _____ | _____ |
| 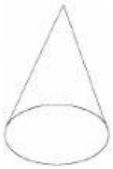 | _____ | _____ | _____ |
| 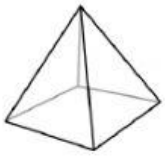 | _____ | _____ | _____ |
| 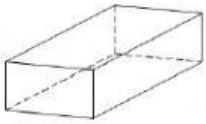 | _____ | _____ | _____ |
| 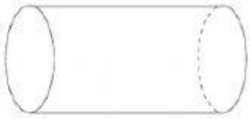 | _____ | _____ | _____ |
| 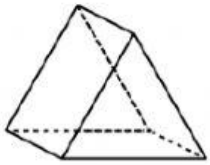 | _____ | _____ | _____ |
| 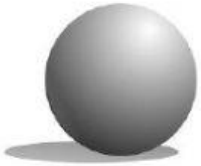 | _____ | _____ | _____ |

LIVEWORKSHEETS

LIVEWORKSHEETS