Name: _____

Machines

Identify the simple machines. Write your answer in the space provided.

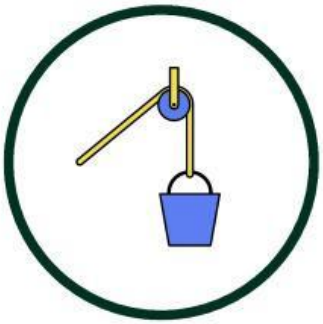

_____

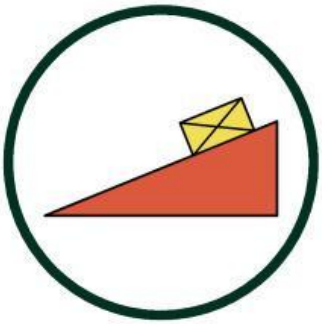

_____

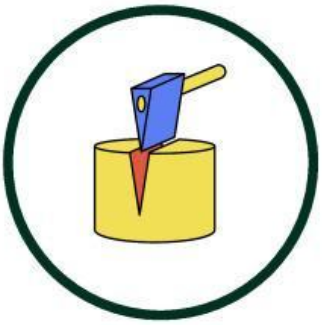

_____

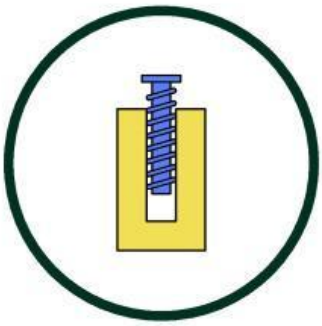

_____

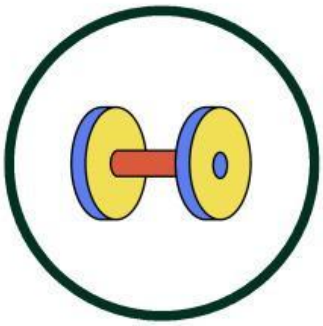

_____

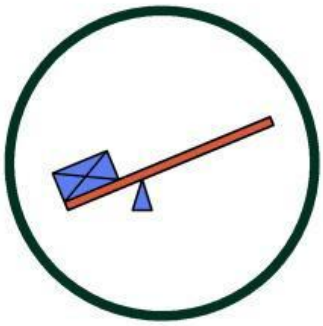

_____

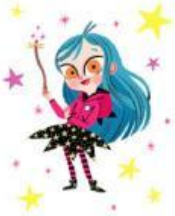

LIVEWORKSHEETS

Choose the best answer, multiple choice

7. What is a complex machine?

8. Which of the following is not a type of simple machine?

9. A ramp is an example of:

10.

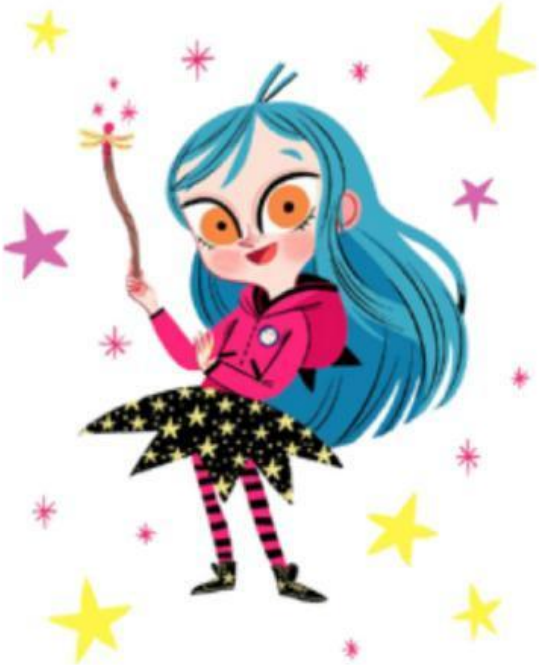

In your notebook, draw a simple machine and name its parts.

LIVEWORKSHEETS