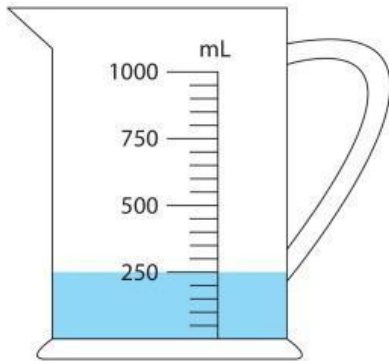


# Reading Measuring Jugs


Write the reading shown on each measuring jug.

1)




\_\_\_\_\_ mL

2)



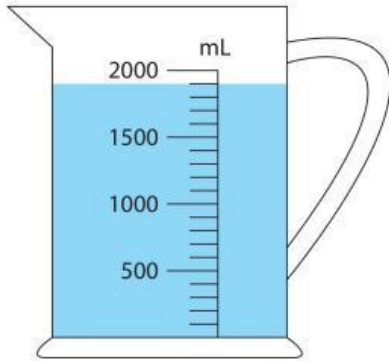
\_\_\_\_\_ mL

3)



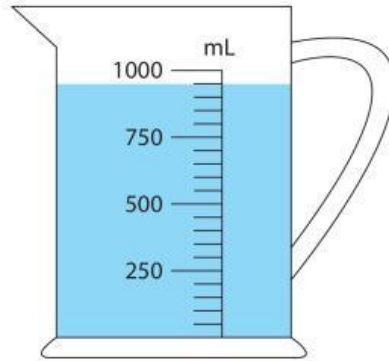
\_\_\_\_\_ mL

4)




\_\_\_\_\_ mL

5)



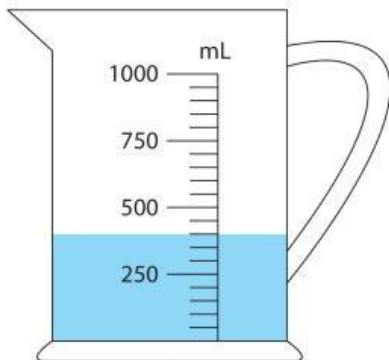
\_\_\_\_\_ mL

6)




\_\_\_\_\_ mL

7)




\_\_\_\_\_ mL

8)



\_\_\_\_\_ mL

9)



\_\_\_\_\_ mL