Name: _____

Comparing at the DONUT SHOP

Count the cookies in each box. Write how many in the box. Compare the groups in each row. Draw the sign in the middle box. Use >, <, or =.

3	>	2

LIVEWORKSHEETS

Name: _____ Date: _____

Count and compare each group of bugs. Write the correct symbol: Less than <, Greater than >, or equal to =. Color the group that has more bugs.

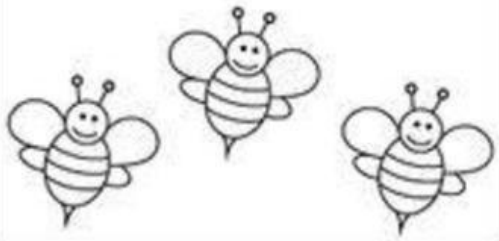	>	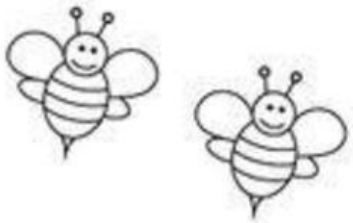
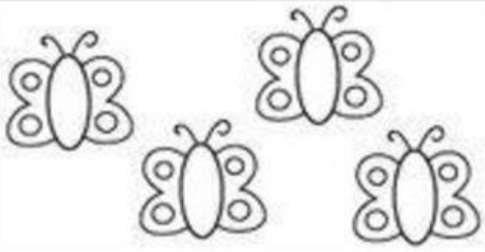		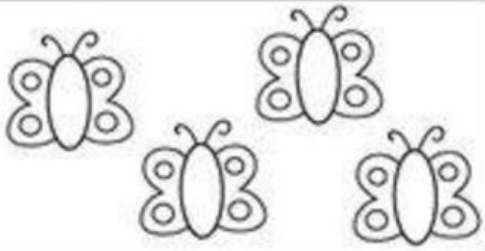
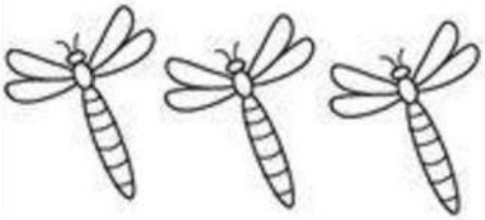		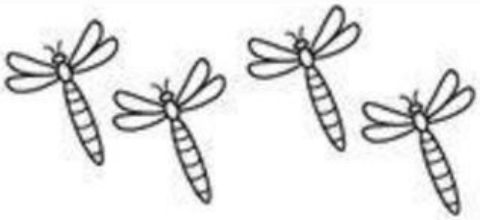
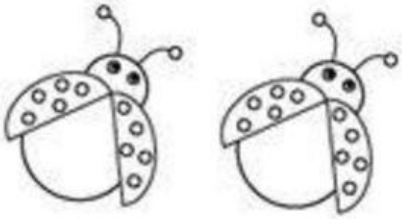		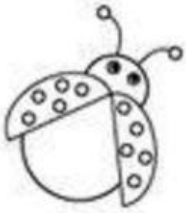
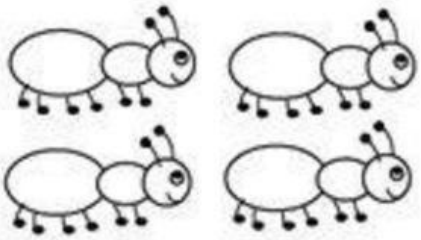		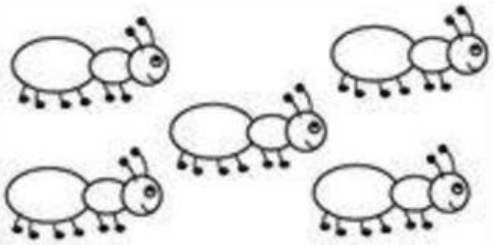

LIVEWORKSHEETS