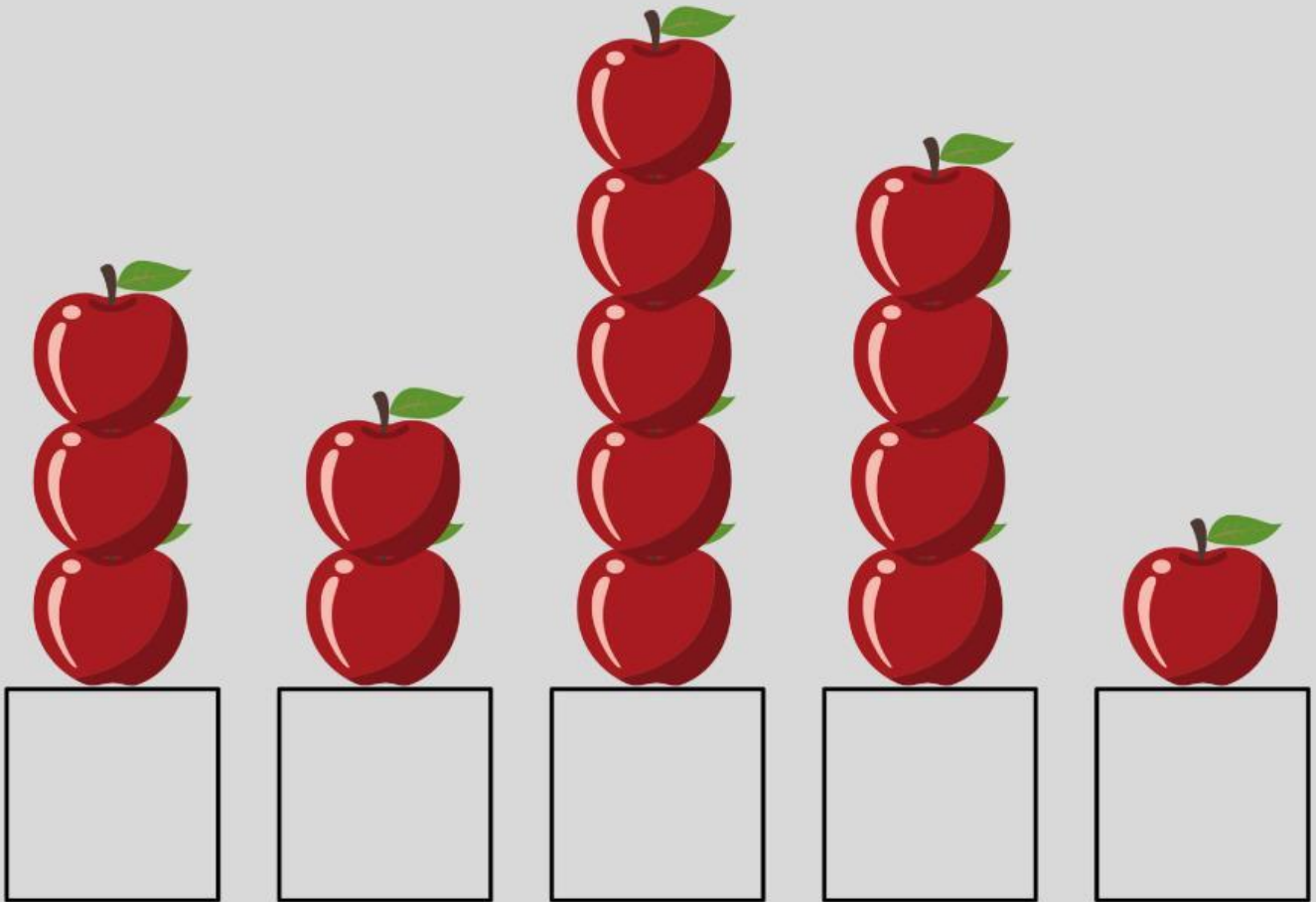


Name: _____

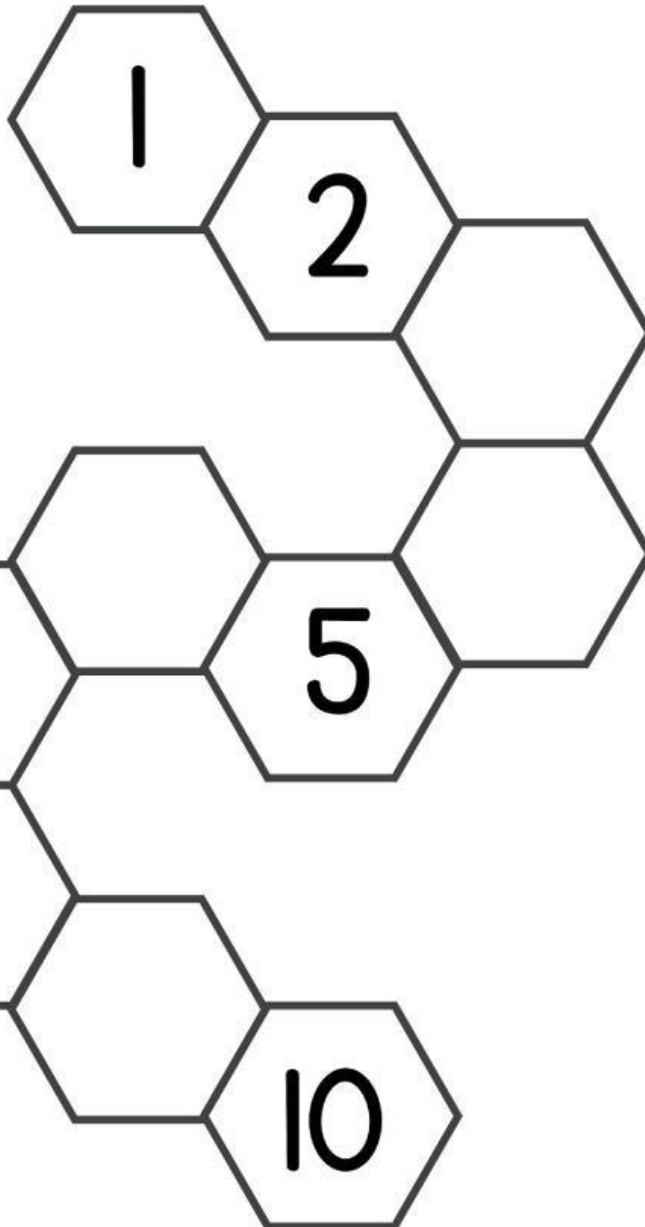
Berapa banyak buah apel



- 1
- 2
- 3
- 4
- 5

Angka yang Hilang

Yuk bantu lebah kembali ke sarangnya dengan menulis angka yang hilang.



Nama :

Menghitung Permen

Hitunglah jumlah permen yang ada pada masing-masing piring, setelah itu tariklah garis yang sesuai dengan jumlah permen.



5



3

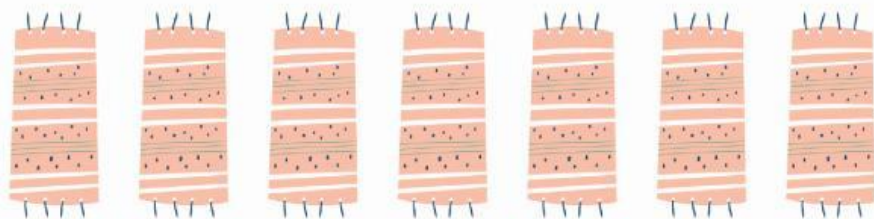


4




2


Hitunglah !




Hitunglah




Six yellow chickens are arranged in two rows: three in the top row and three in the bottom row. To the right of the chickens is a large empty square box for the answer.




Eight black and white spotted cows are arranged in two rows of four. To the right of the cows is a large empty square box for the answer.



Seven brown horses are arranged in two rows: four in the top row and three in the bottom row. To the right of the horses is a large empty square box for the answer.



Ten white geese with red beaks are arranged in two rows of five. To the right of the geese is a large empty square box for the answer.



Ten pink pigs are arranged in two rows of five. To the right of the pigs is a large empty square box for the answer.