Name _____

Balanced/Unbalanced Forces Practice Problems

#	Problem	Net Force Equation (include direction of force & label)	Balanced or Unbalanced? (circle answer)
1	**50 N Right and 100 N Left**		Balanced Unbalanced
2	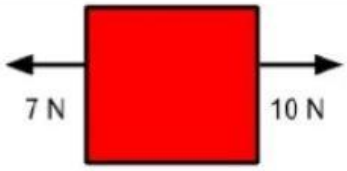		Balanced Unbalanced
3	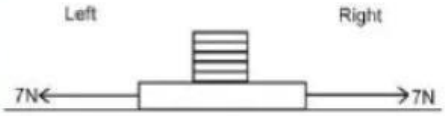		Balanced Unbalanced
4	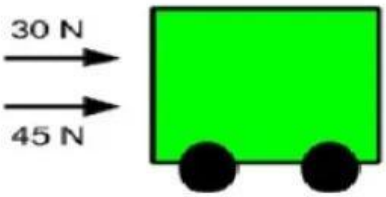		Balanced Unbalanced
5	**75 N Up and 35 N Down**		Balanced Unbalanced
6	**800 N Left and 800 N Right**		Balanced Unbalanced
7	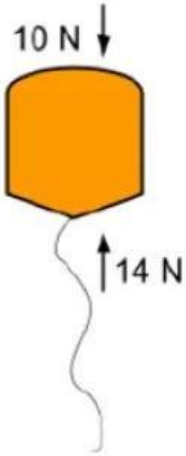		Balanced Unbalanced

LIVEWORKSHEETS

LIVEWORKSHEETS