NOME: DATA:

**QUESTÃO 1:** CLIQUE NOS NUMERAIS QUE VOCÊ CONHECE:

| | | | | | | | | | |
|---|---|---|---|---|---|---|---|---|---|
| 4 | 10 | 1 | 7 | 3 | 6 | 9 | 8 | 2 | 5 |

**QUESTÃO 2:** COMPLETE A SEQUENCIA NUMÉRICA:

| | | | | | | | | | |
|---|---|---|---|---|---|---|---|---|---|
| 1 | | | 4 | | 6 | | 8 | | |

**QUESTÃO 3:**

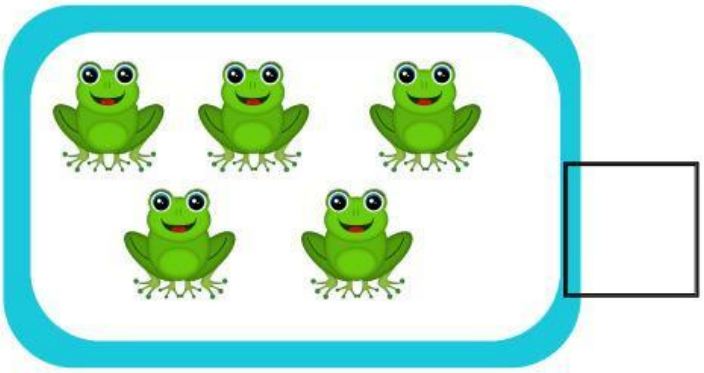

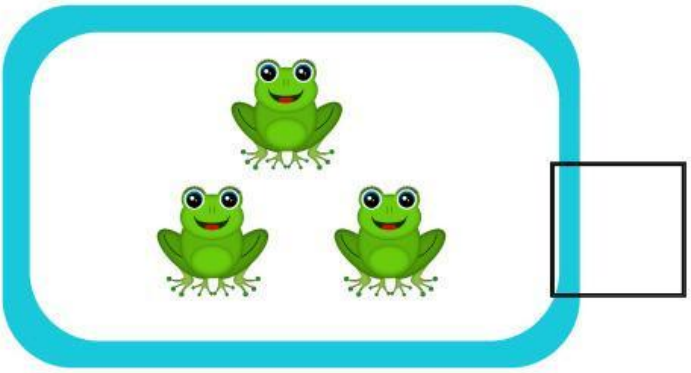

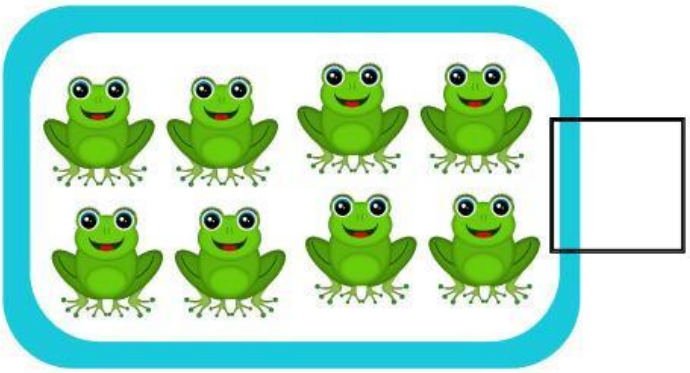

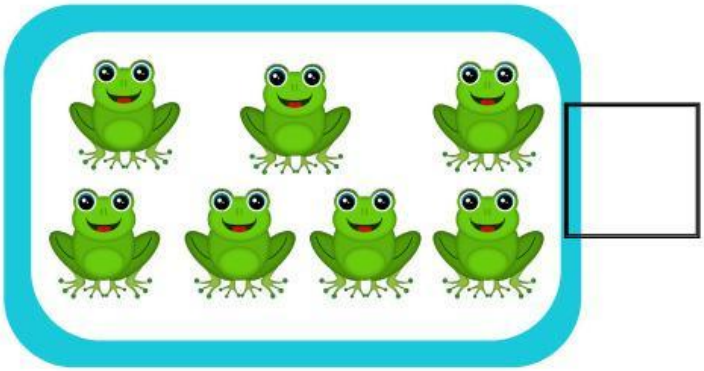

ESCREVA AS QUANTIDADES CORRESPONDENTES:

LIVEWORKSHEETS

**QUESTÃO 4:**

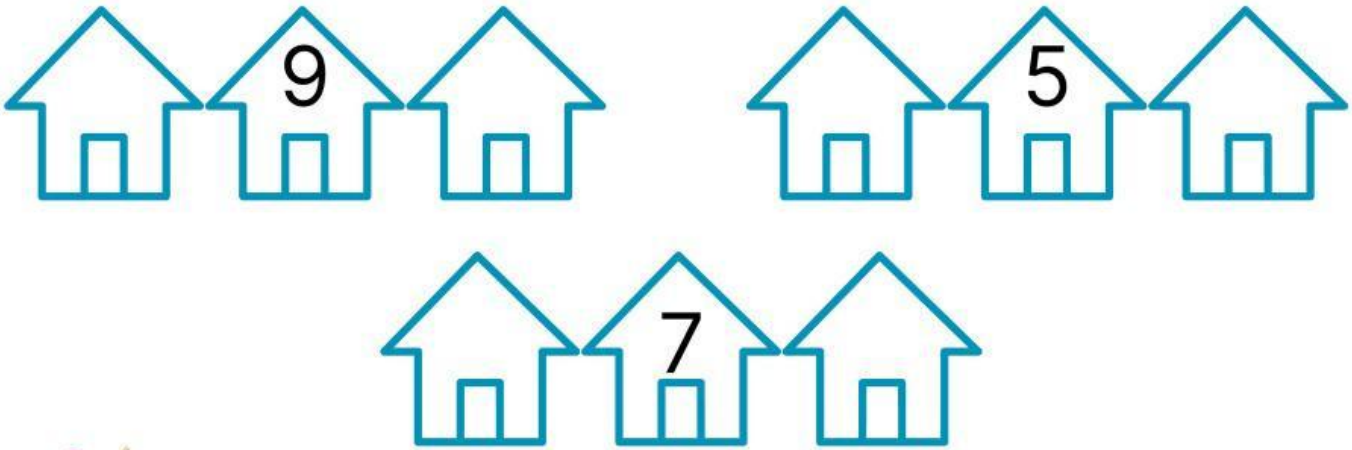

ESCREVA OS NUMERAIS SUCESSORES E ANTECESSORES

**QUESTÃO 5:**

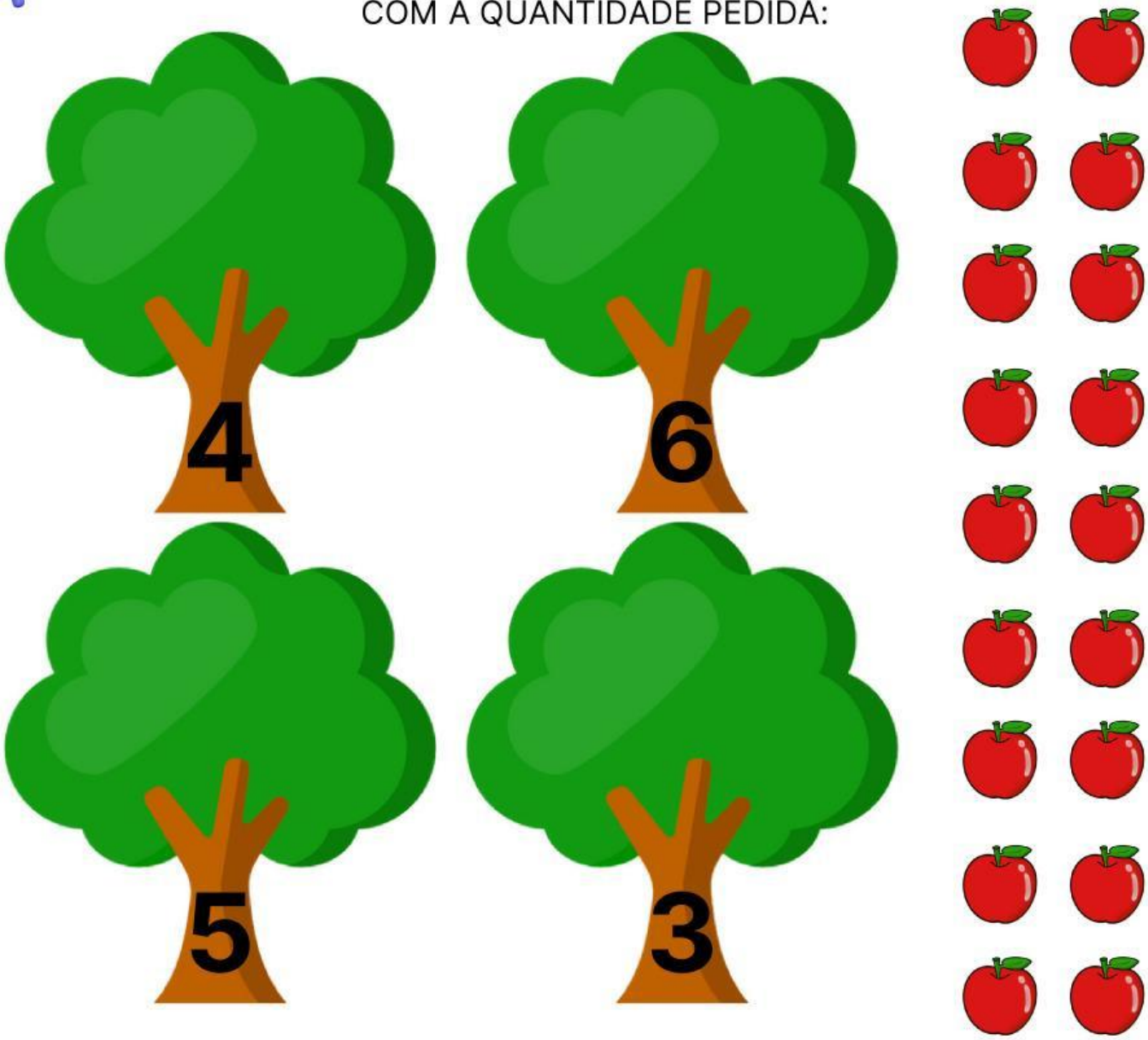

COLOQUE OS FRUTOS NAS ÁRVORES DE ACORDO COM A QUANTIDADE PEDIDA:

LIVEWORKSHEETS