Homework
Grade 4
Area and Perimeter

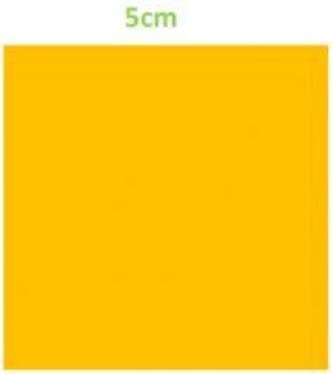

Workout the AREA and PERIMETER of the following squares, rectangles and complex shapes.

Area = _____ cm^2

Perimeter = _____ cm

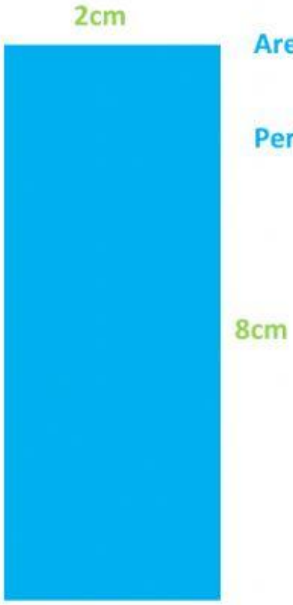

Area = _____ cm^2

Perimeter = _____ cm

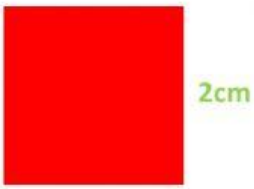

Area = _____ cm^2

Perimeter = _____ cm

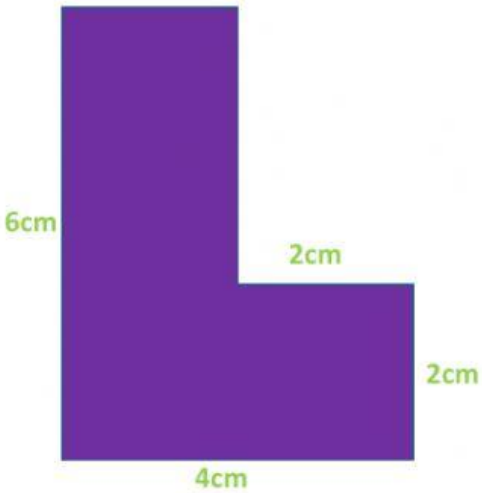

Area = _____ cm^2

Perimeter = _____ cm

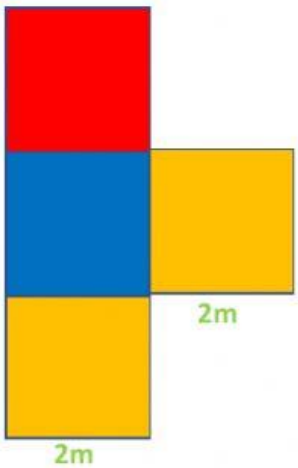

Area = _____ m^2

Perimeter = _____ m

LIVEWORKSHEETS