Name:

Which number continues the pattern?

12, 17, 22, 27, _____

Write the number that has two hundred more than 865.

_____

Write down the value of the underlined digit in the number 1,2<u>3</u>4.

_____

What is 67 rounded to the nearest ten?

_____

Use the graph to answer the question which follows.

Row 1	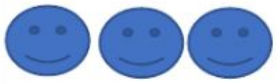
Row 2	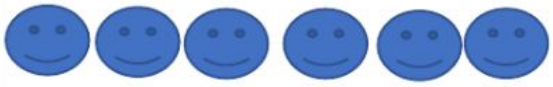
Row 3	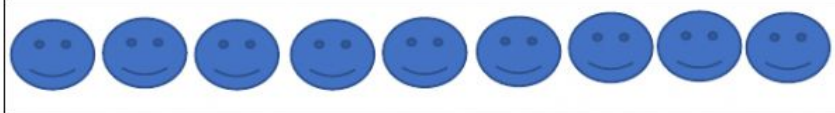
Row 4	

If the pattern was continued, how many flowers will be in row four?

_____

Write the numbers in order from least to greatest?

249, 183, 221, 197

LIVEWORKSHEETS

_____

Make three equal groups if you have 12 apples. How many apples will be in each group?

_____

Use the calendar below to answer the questions which follows

June 2015						
SUN	MON	TUE	WED	THU	FRI	SAT
	1	2	3	4	5	6
7	8	9	10	11	12	13
14	15	16	17	18	19	20
21	22	23	24	25	26	27
28	29	30				

Write the date of the second Saturday. _____

Write the date of the third Wednesday. _____

How many Sundays are there in this month? _____

Which day is June 12th? _____

Add the following:

407 + 202 + 325 = _____

3,425 + 2,843 + 1,901 = _____

Subtract the following:

$9.50 - $4.30 = _____

7,349 – 4,528 = _____

LIVEWORKSHEETS

Multiplication:

9 x 3 = _____ 73 x 2 = _____

Division

12/3 = _____ 49/4 = _____

Fill in each box with the correct symbol to make the statement true.

15 ☐ 9 = 6

48 ☐ 6 = 8

LIVEWORKSHEETS