
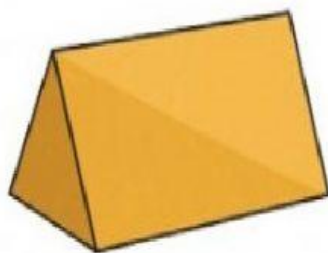
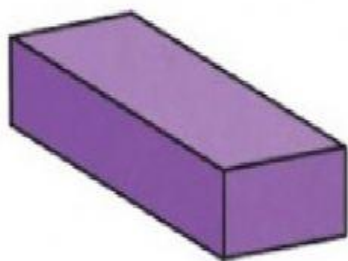


Write the names of the given shapes



triangular prism
pentagonal prism
rectangular prism
hexagonal prism
octagonal prism

