Directions: Add the following. Type your answer in the box.

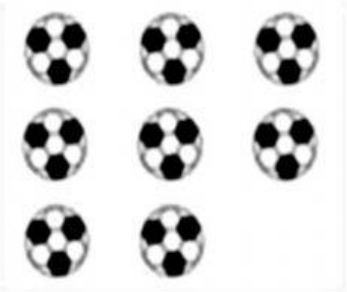
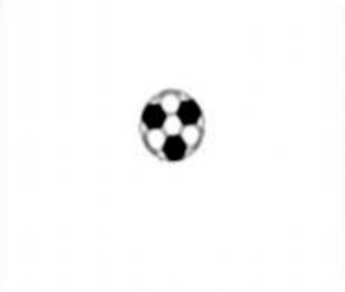

8 + 1 = ☐

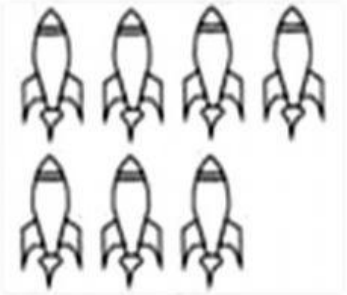
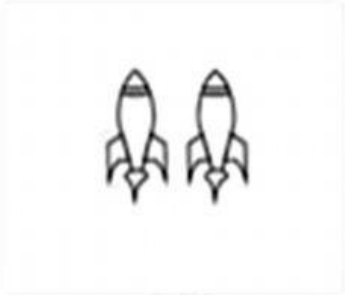

7 + 2 = ☐

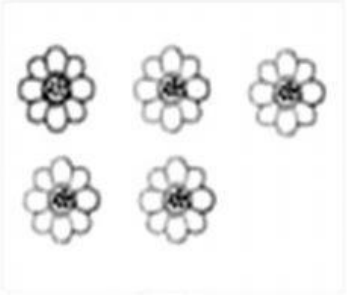
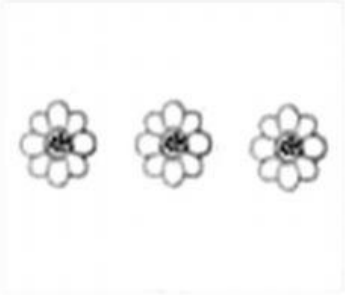

5 + 3 = ☐

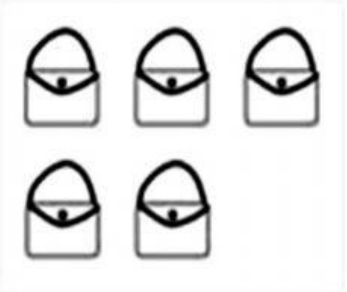
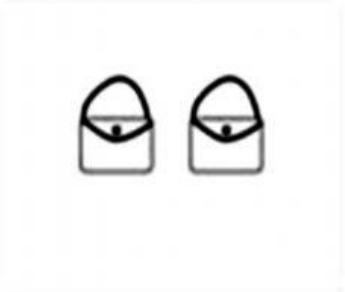

5 + 2 = ☐

LIVEWORKSHEETS