Quarter Past

Directions: Fill in the blank with the correct hour.

Write the correct time underneath each clock. The first one has been done for you.

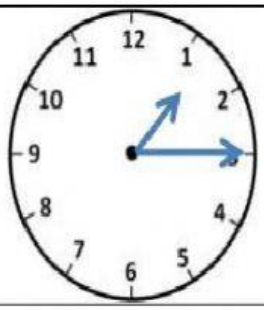	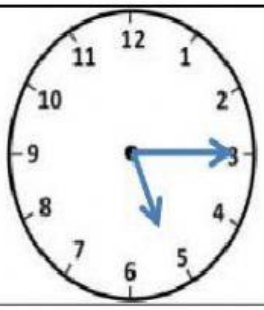	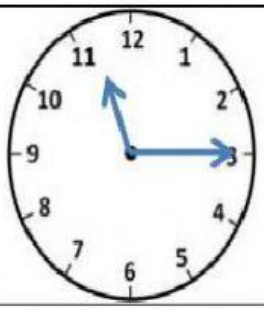
Quarter past 1	Quarter past ___	Quarter past ___
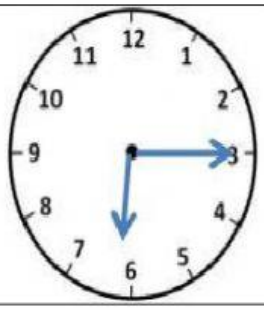	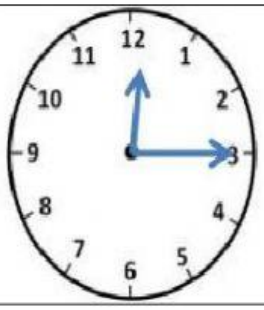	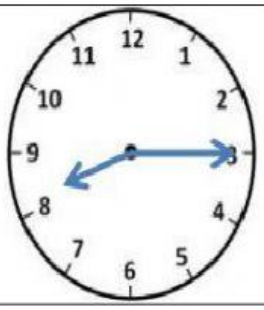
Quarter past ___	Quarter past ___	Quarter past ___

Hint: The hour has the short hand.

LIVEWORKSHEETS