Name: _____ Class & Section: _____Date: _____

Comparing Numbers

Consider = 10 's and = 1's

Place the signs in the correct place. (<, >, =)

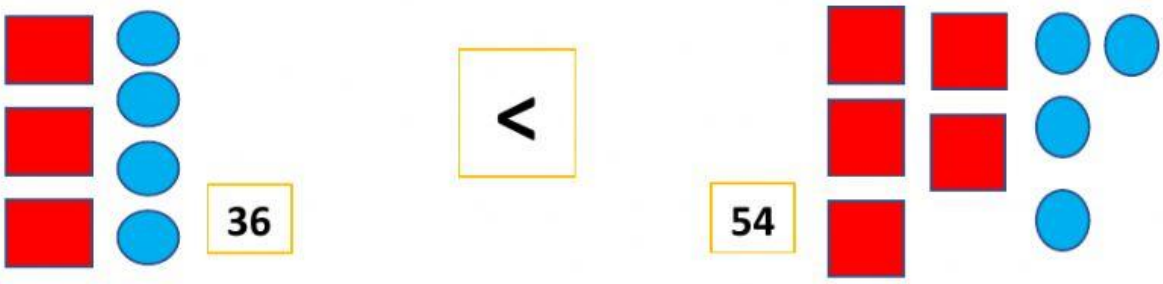

Ex

1.

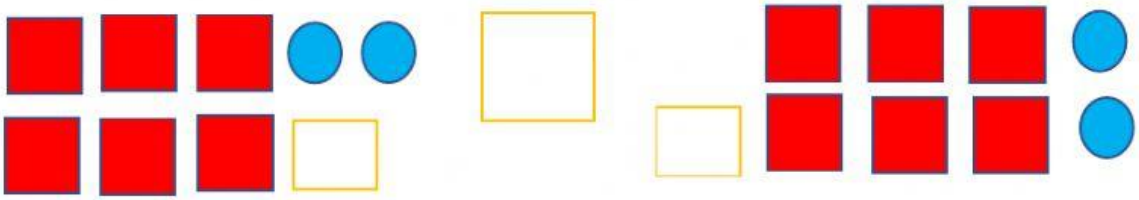

2.

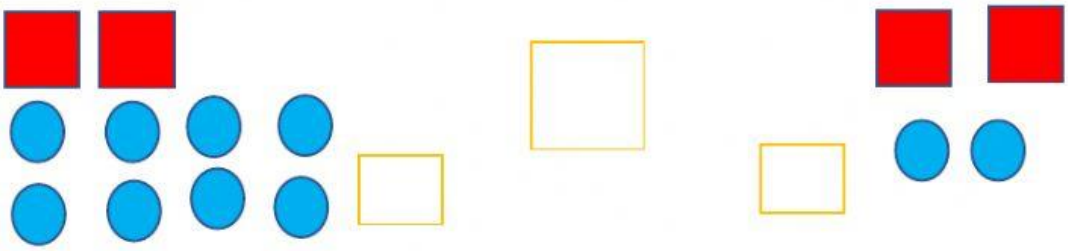

3.

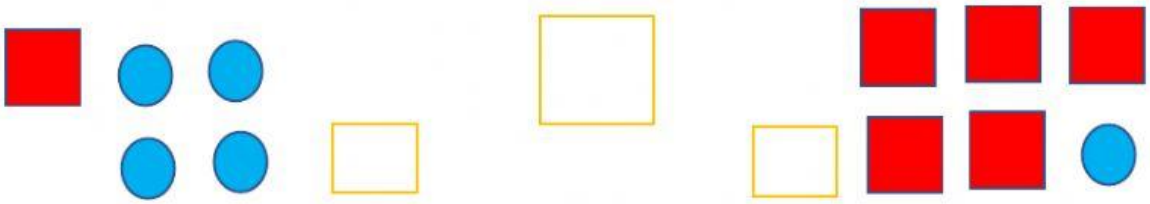

LIVEWORKSHEETS

4.

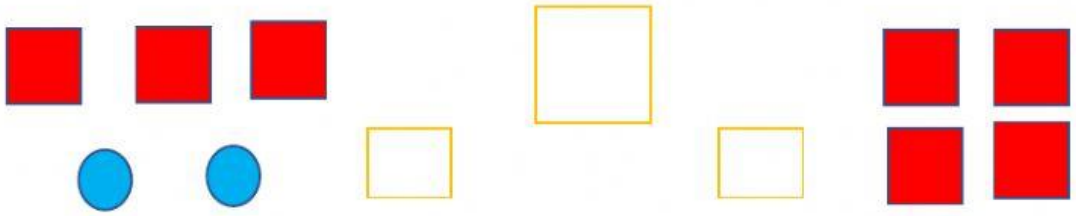

5.

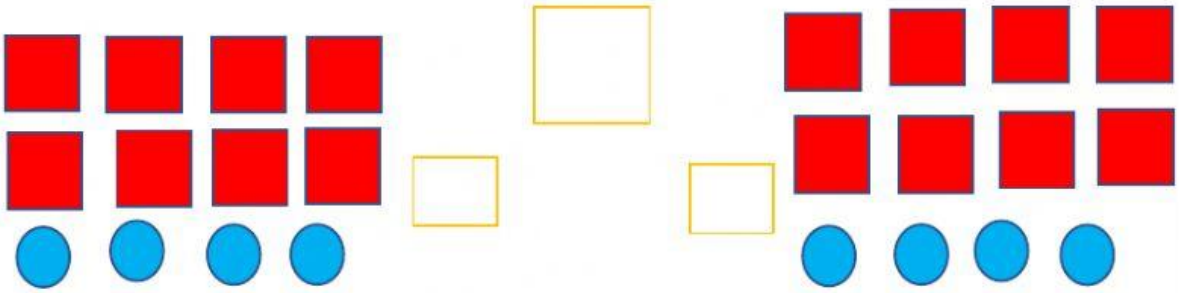

6.

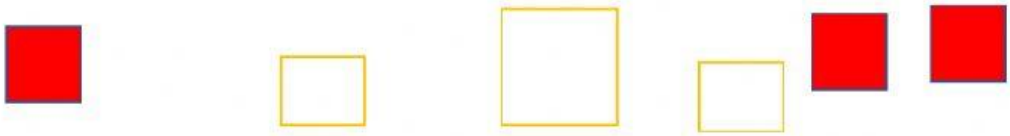

7.

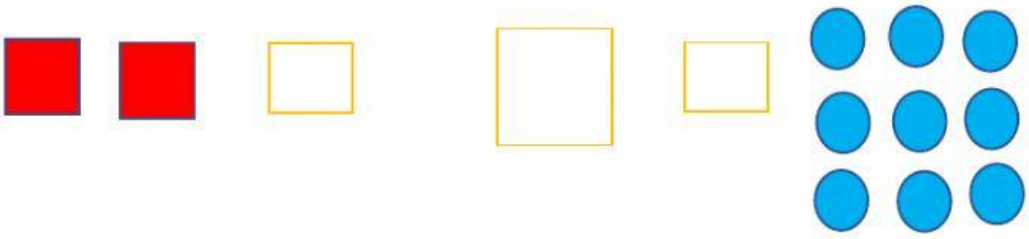

8.

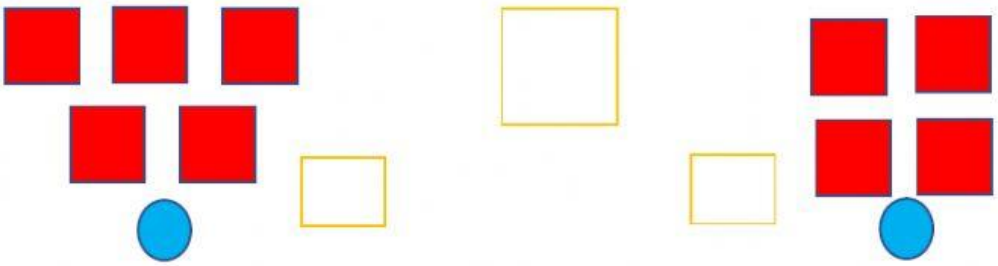

LIVEWORKSHEETS