Números naturales hasta 5

I.

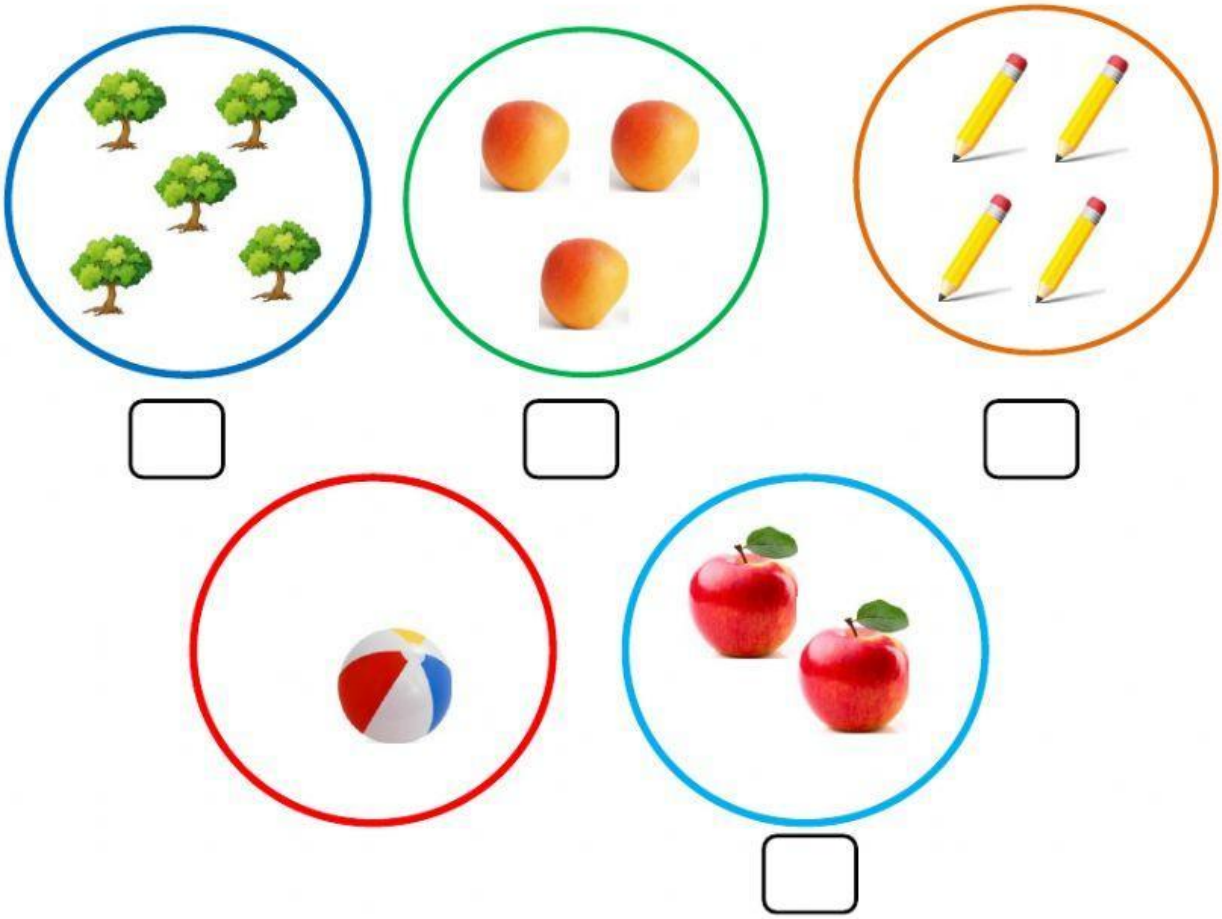

Cuente y escribe el número.

I.Trace el número que falta.

0, ☐, ☐ 3 , ☐ , ☐

LIVEWORKSHEETS