Write a fraction to represent the whole.
The first one has been done for you as an example.

What fraction would you use to represent the whole for:

| | | |
|---|---|---|
| 1. | $\frac{1}{2}$ | $\frac{2}{2}$ |
| 2. | $\frac{1}{3}$ | _____ |
| 3. | $\frac{1}{4}$ | _____ |
| 4. | $\frac{1}{5}$ | _____ |
| 5. | $\frac{1}{6}$ | _____ |
| 6. | $\frac{1}{7}$ | _____ |
| 7. | $\frac{1}{8}$ | _____ |
| 8. | $\frac{1}{10}$ | _____ |

LIVEWORKSHEETS