Greek Art

STUDENT:

1.

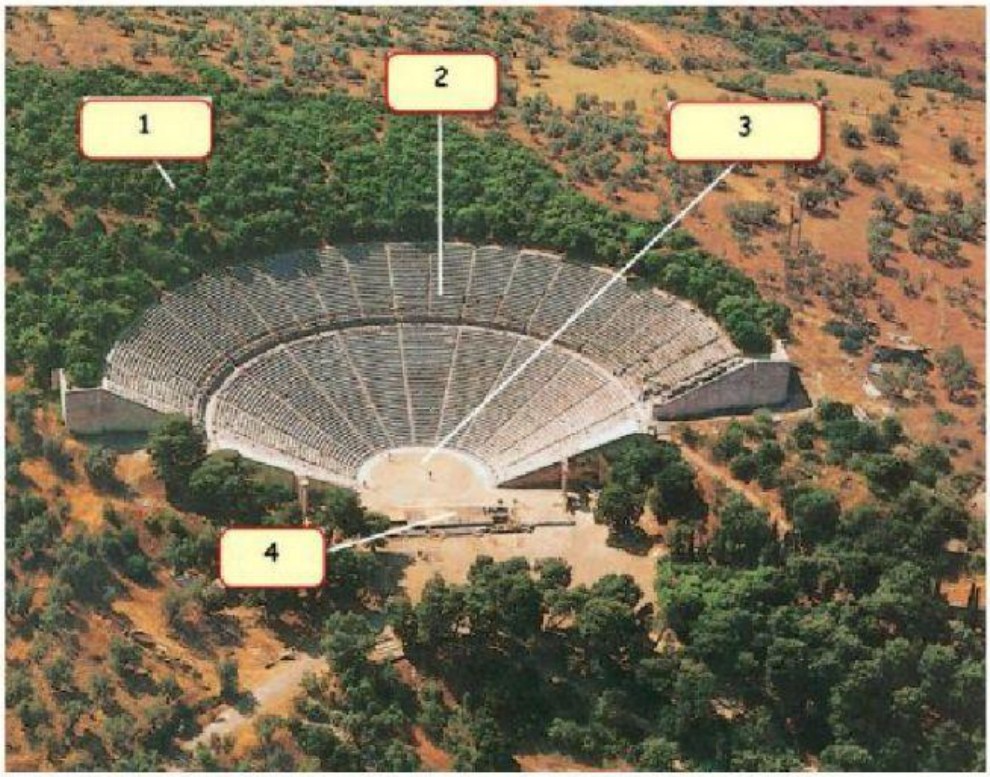

Identify the parts of this Greek theater.

1.
2.
3.
4.

2.

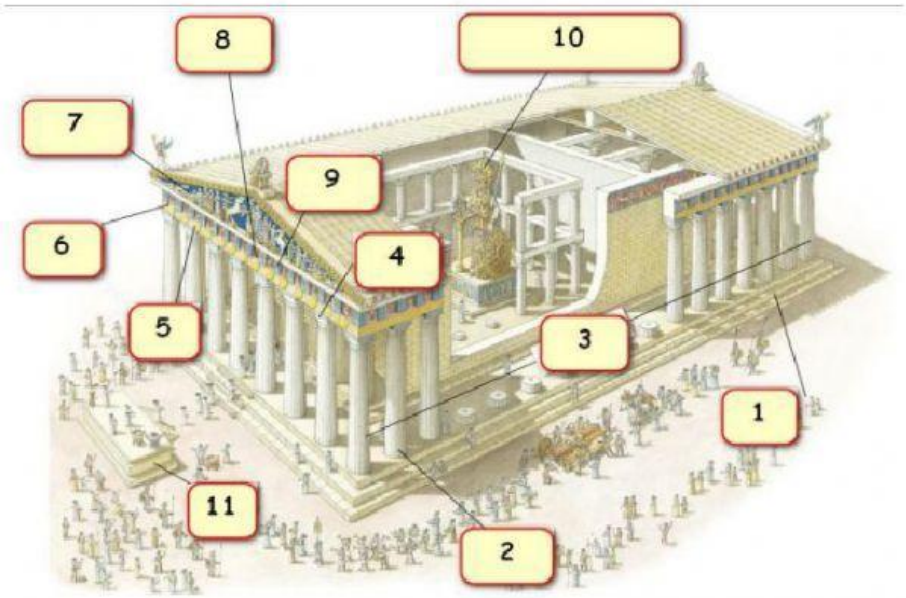

Identify the parts of this Greek temple:

1)

2)

3)

4)

5)

6)

7)

8)

9)

10)

3.

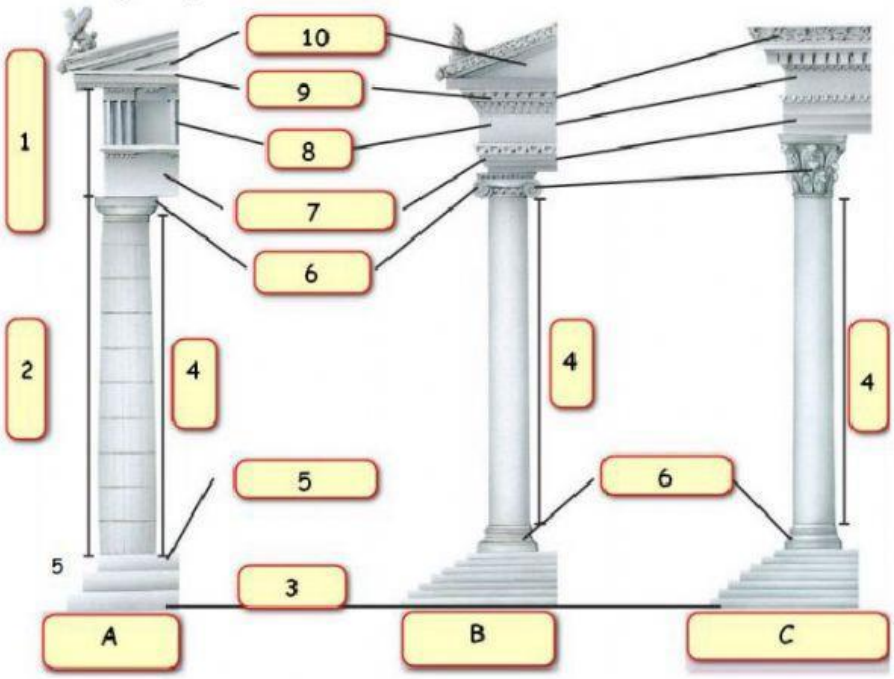

Classify these Greek architectural orders and identify their parts:

	A	B	C
Order			

1.

2.

3.

4.

5.

6.

7.

8.

9.

10.

4.-

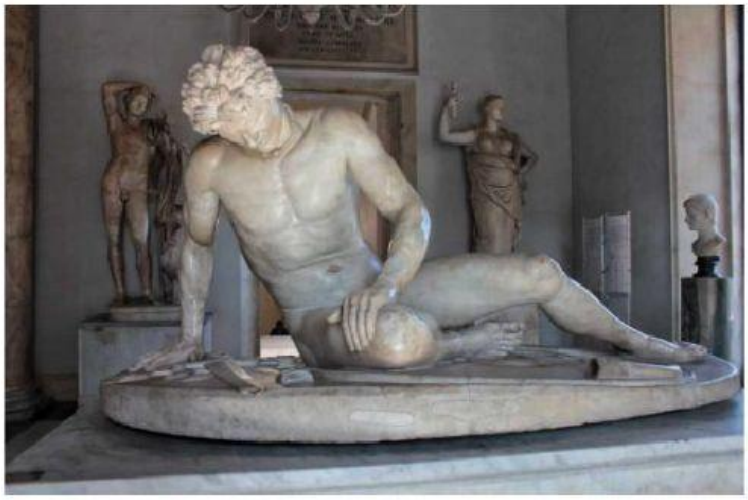

Look at these three sculptures and write to what period (archaic, classical and hellenistic) each one belongs.

1

- PERIOD:

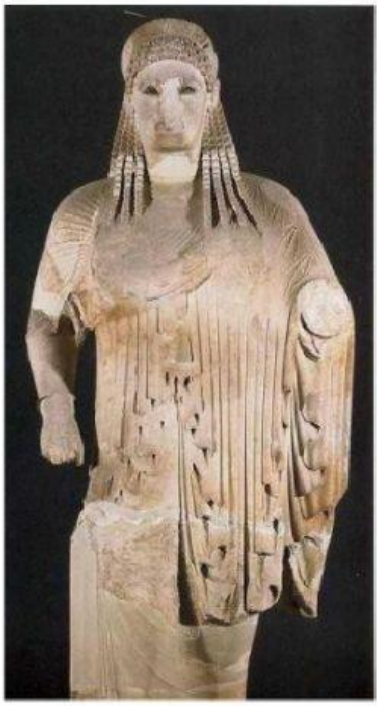

2

- PERIOD:

3.

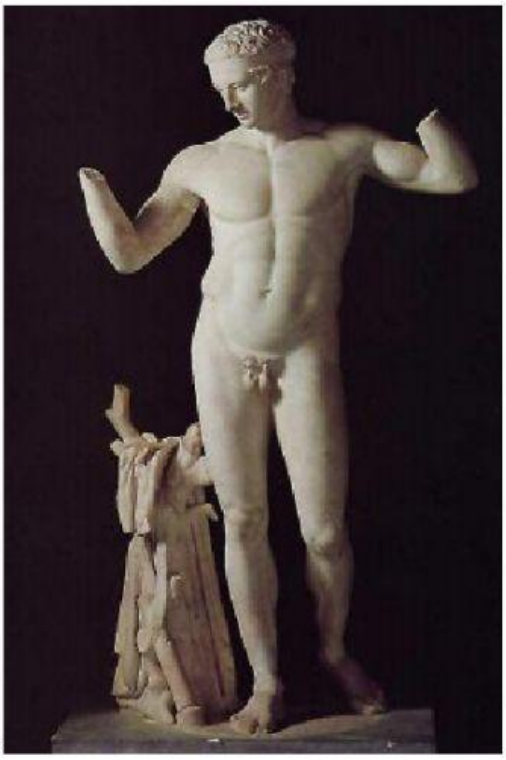

- PERIOD: