Mathematics

Pictograph

Number of children absent	
Monday	☺ ☺ ☺ ☺
Tuesday	☺ ☺ ☺
Wednesday	☺ ☺ ☺ ☺ ☺
Thursday	☺ ☺
Friday	☺ ☺ ☺ ☺ ☺ ☺ ☺

Key ☺ = 1 child

1. What is the title of the graph?

2. How many children were absent on Monday?

3. Which day three children were absent?

4. Which day only two children were absent?

5. What does ☺ represent?