**Math**

Kinder

**Concepts**: *Many and few*

I.

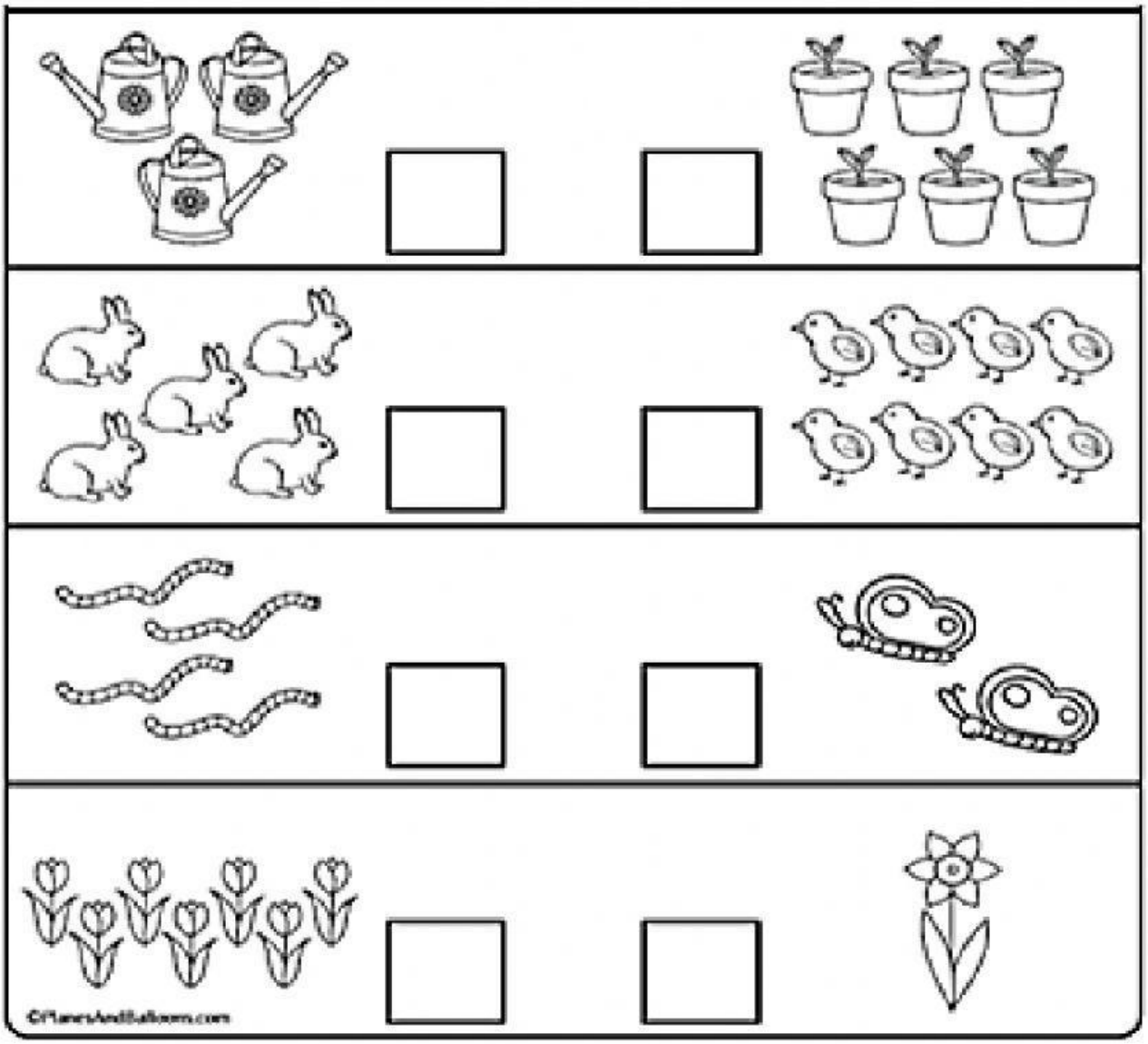

Select the group that have many objects.

II.

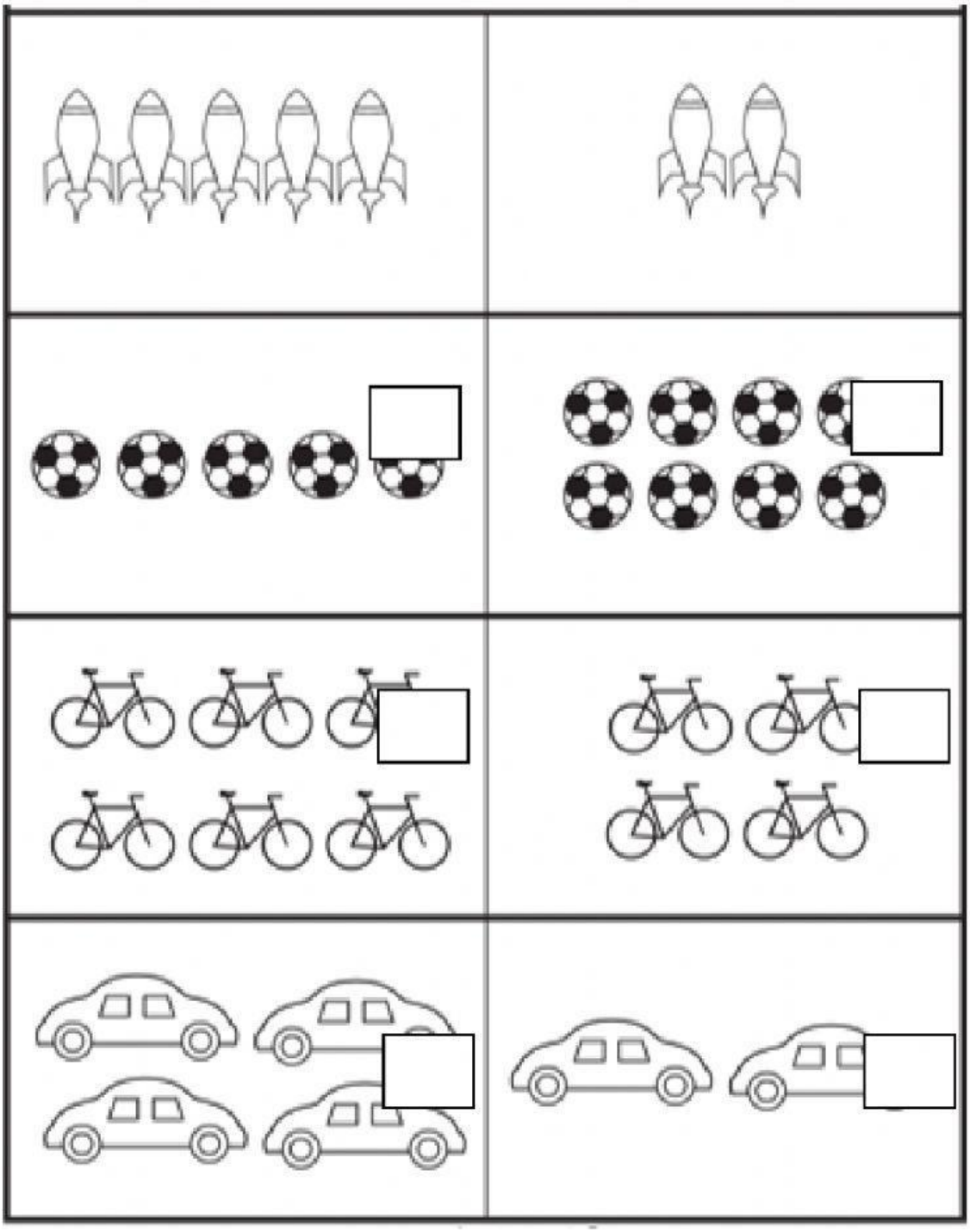

Select the group with few objects.

-- --