COUNTING ALL AROUND YOU

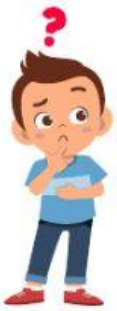

You are a master counting. Use your skills and counting in steps the following objects around you.

1. Peter is looking at a sky night. Count the stars in 1's and write the total. Use a line to place in the number line.

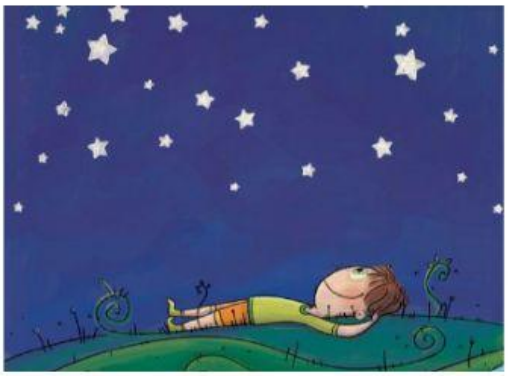

- There are ☐ stars

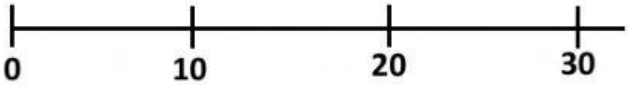

2. Peter is organizing his bedroom. Count the socks in 2's and write the total. Use a line to place in the number line.

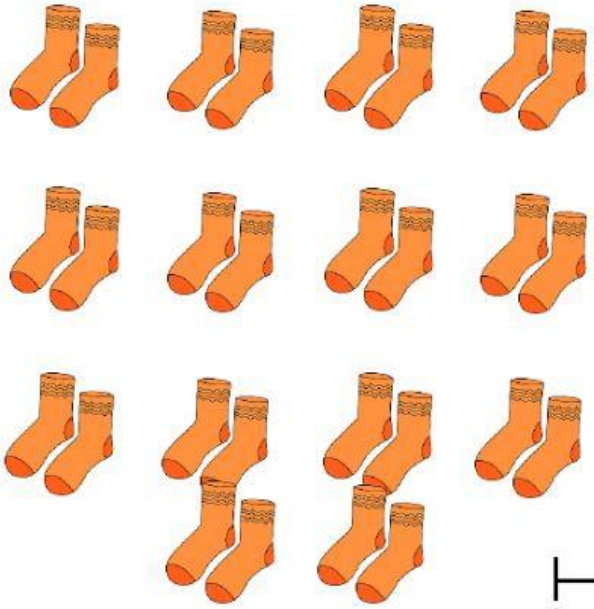

- There are ☐ socks

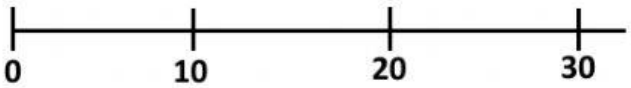

3. Peter loves bicycles. Count in 2's to know the total of bike wheels. Use a line to place in the number line.

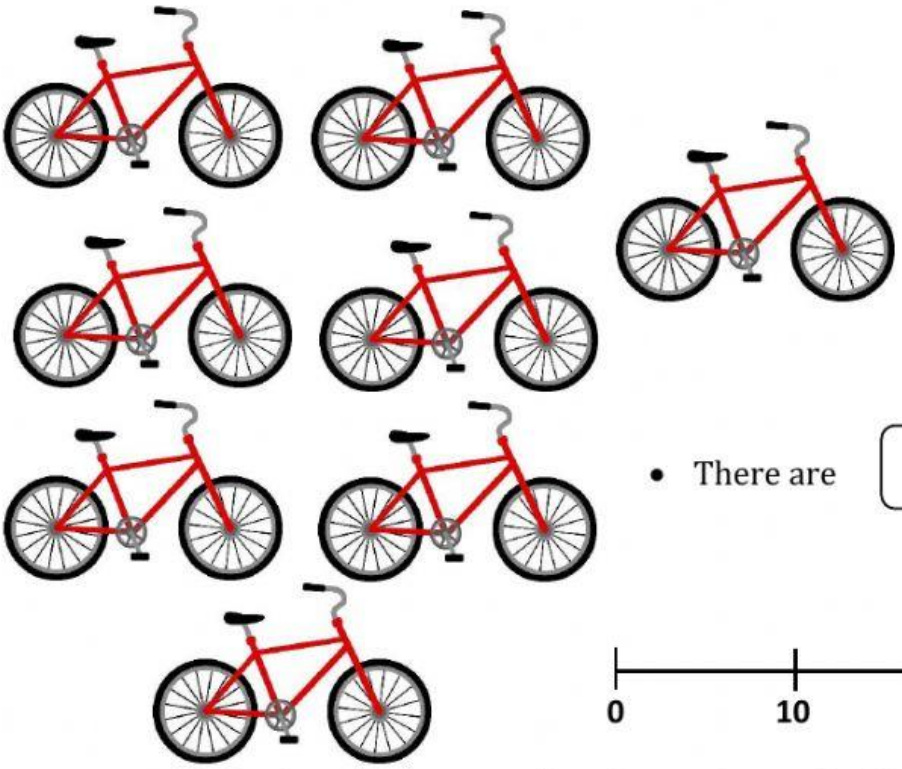

- There are ☐ bike wheels

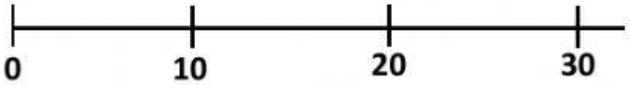

4. Peter is with his friends. Count in 5's to know the total of fingers. Use a line to place in the number line.

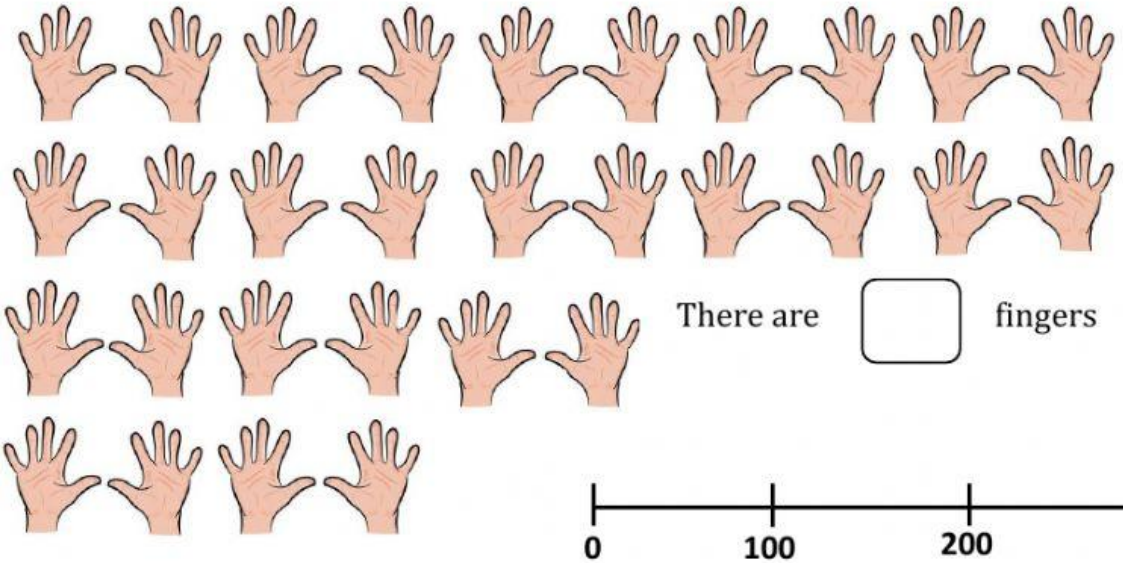

There are ☐ fingers

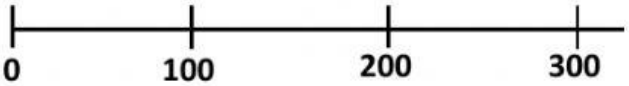

5. Peter has many candies. Count in 10's to know the total. Use a line to place in the number line.

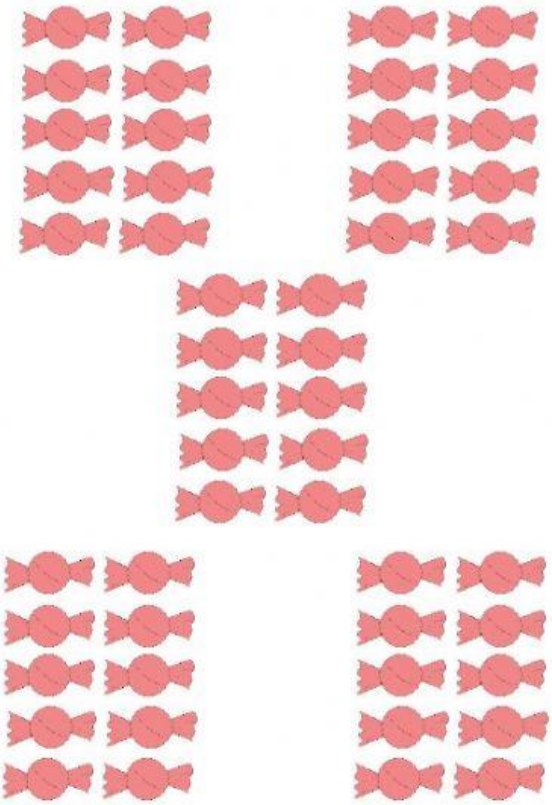

- There are ☐ candies

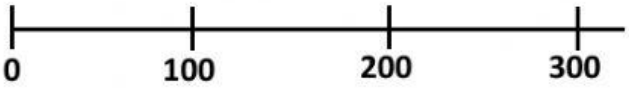

6. Peter has many car toys. Count in 4's to know the total of car wheels. Use a line to place in the number line.

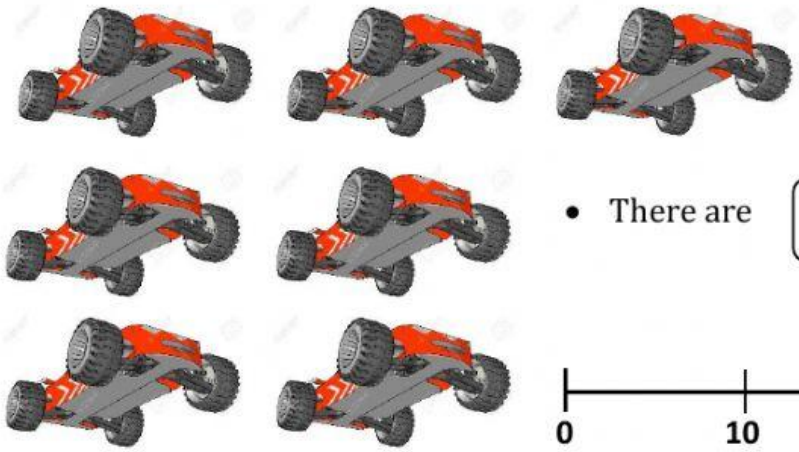

- There are ☐ car wheels.

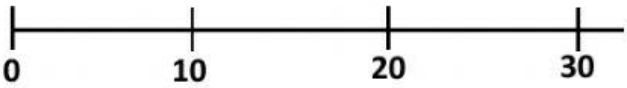