Food Chain and Food Web

Drag the pictures in the correct space to show the oder of the food chain.

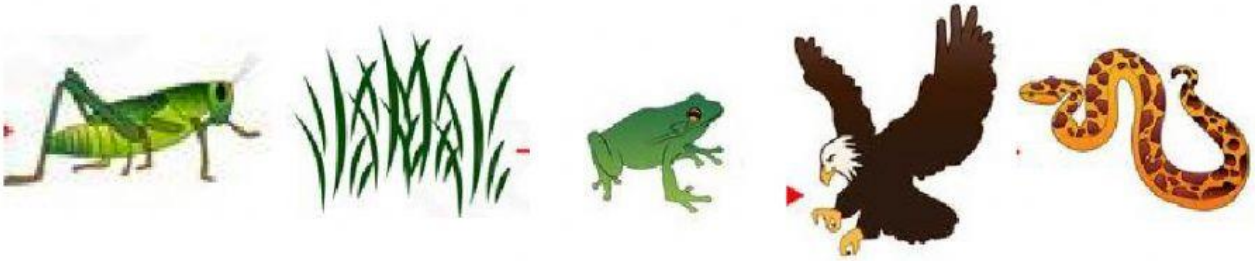

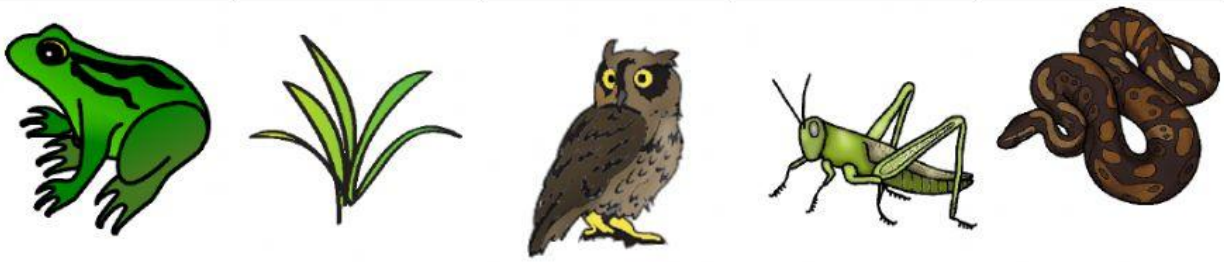

Look at the picture then answer the questions below.

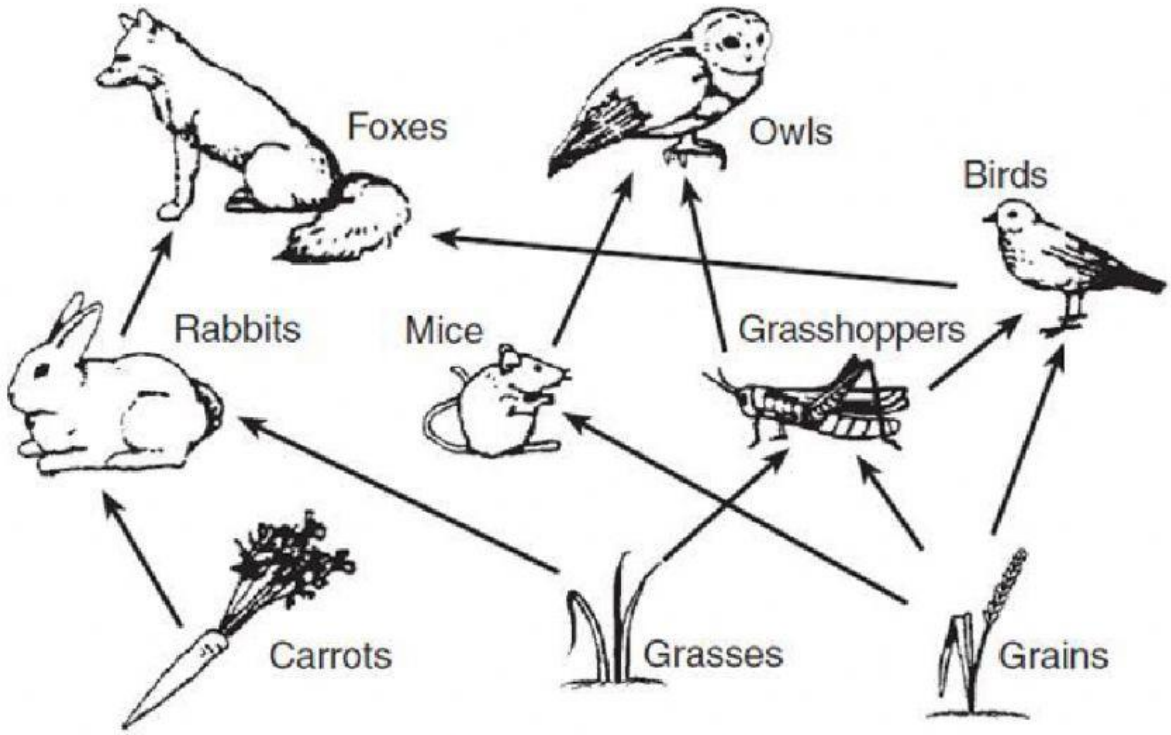

(Not drawn to scale)

Name two producers in the food web.

_____ _____ _____

Name two consumers in the food web. _____ _____

Name the animals that eats the grasshopper. _____ _____

Name the animals that fox eats _____ _____

Name the animls the eat the grain.

_____ _____ _____