Count the cubes. Then write how many.

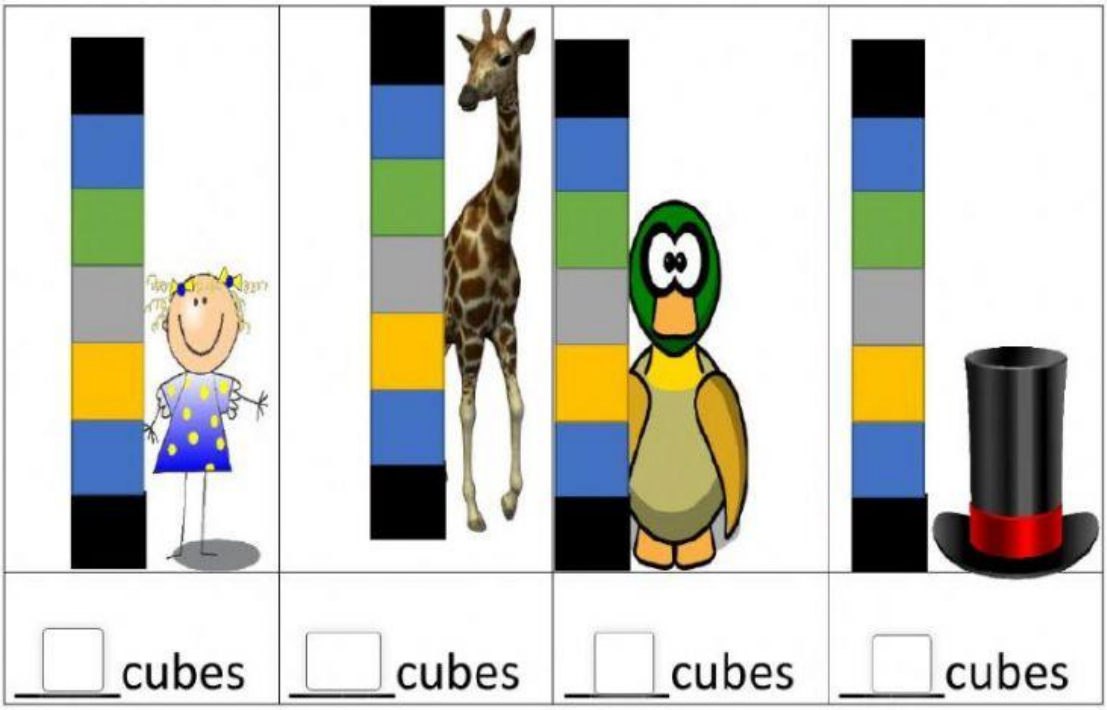