Volumen

Calcula el volumen de los siguientes prismas

PRISMA	PROCEDIMIENTO	RESULTADO
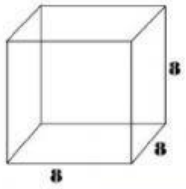	V= ____X___X___	V=
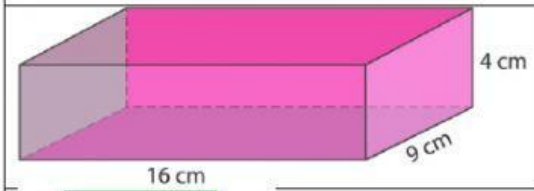	V= ____X___X___	V=
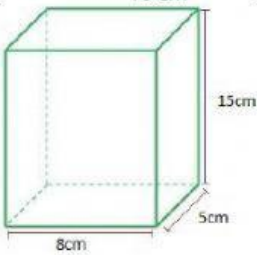	V= ____X___X___	V=
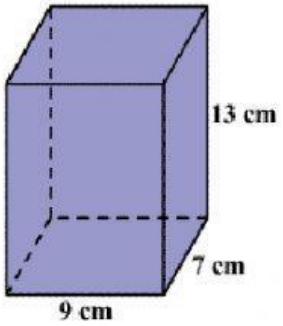	V= ____X___X___	V=
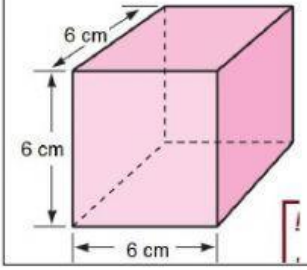	V= ____X___X___	V=