Year 4 Maths **Term 2 Week 3 Lesson 5**

Click on the live worksheet link to answer the questions.

LO: Tell and write the time to the minute, including quarter to -the hour.

We will be focusing on to today.

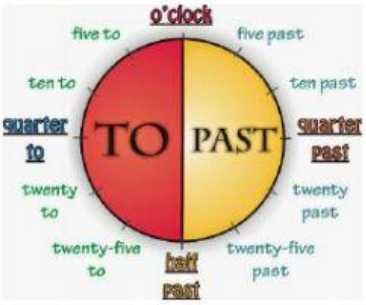

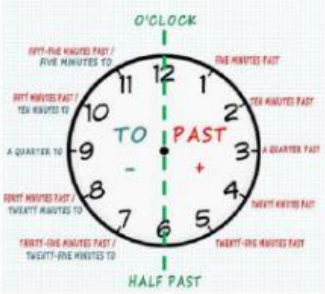

Challenge 1. Match the correct time with each clock.

1. 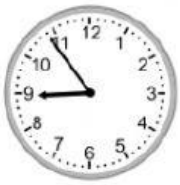	a. Six o'clock.
2. 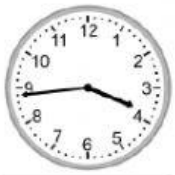	b. Six minutes **to** nine.
3. 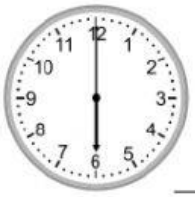	c. One minute **to** eight.
4 . 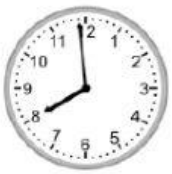	d. Sixteen minutes **to** four.

Challenge 2. Write the time in words for each clock. (fucus on the correct word order)

Example.

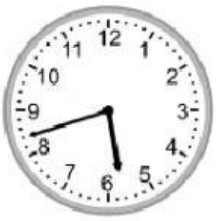

Eighteen minutes to six.

1. 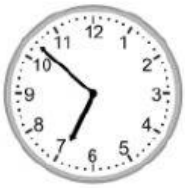	a. _____minutes to _____
2. 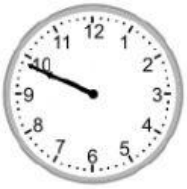	b. _____minutes to _____
3. 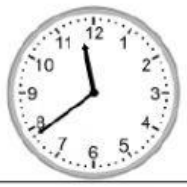	c.
4 . 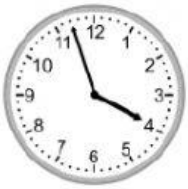	d.