DAV HIGH SCHOOL,NSHES.Nagsrjuna sagar

CLASS:2 ACTIVITY -4

Name of the student:_____

Subject Enrichment Activity

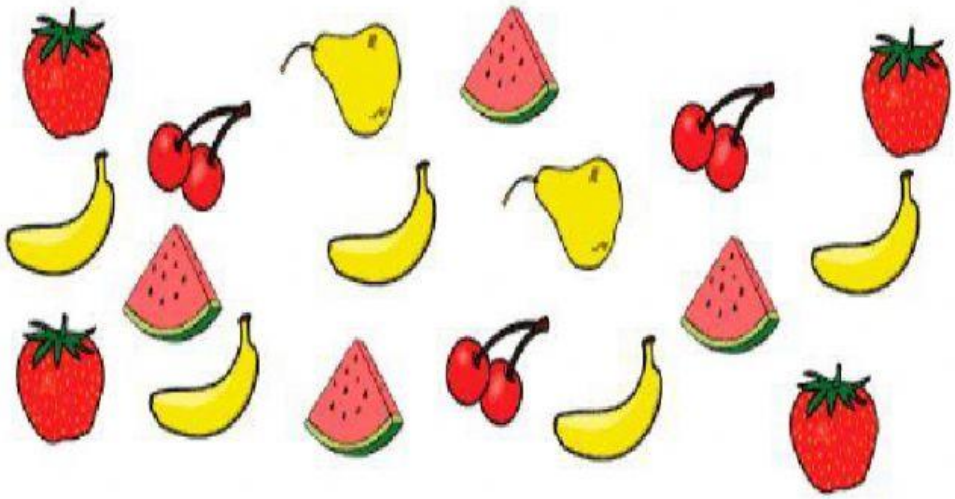

Count the given fruits and find how many of each kind?

1) Complete the data table

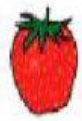	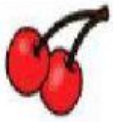	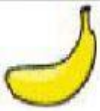	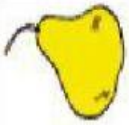	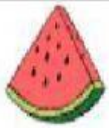
strawberry	cherries	banana	pear	watermelon