Más figuras geométricas: Observa las figuras, cuenta sus lados y tacha la opción correcta.

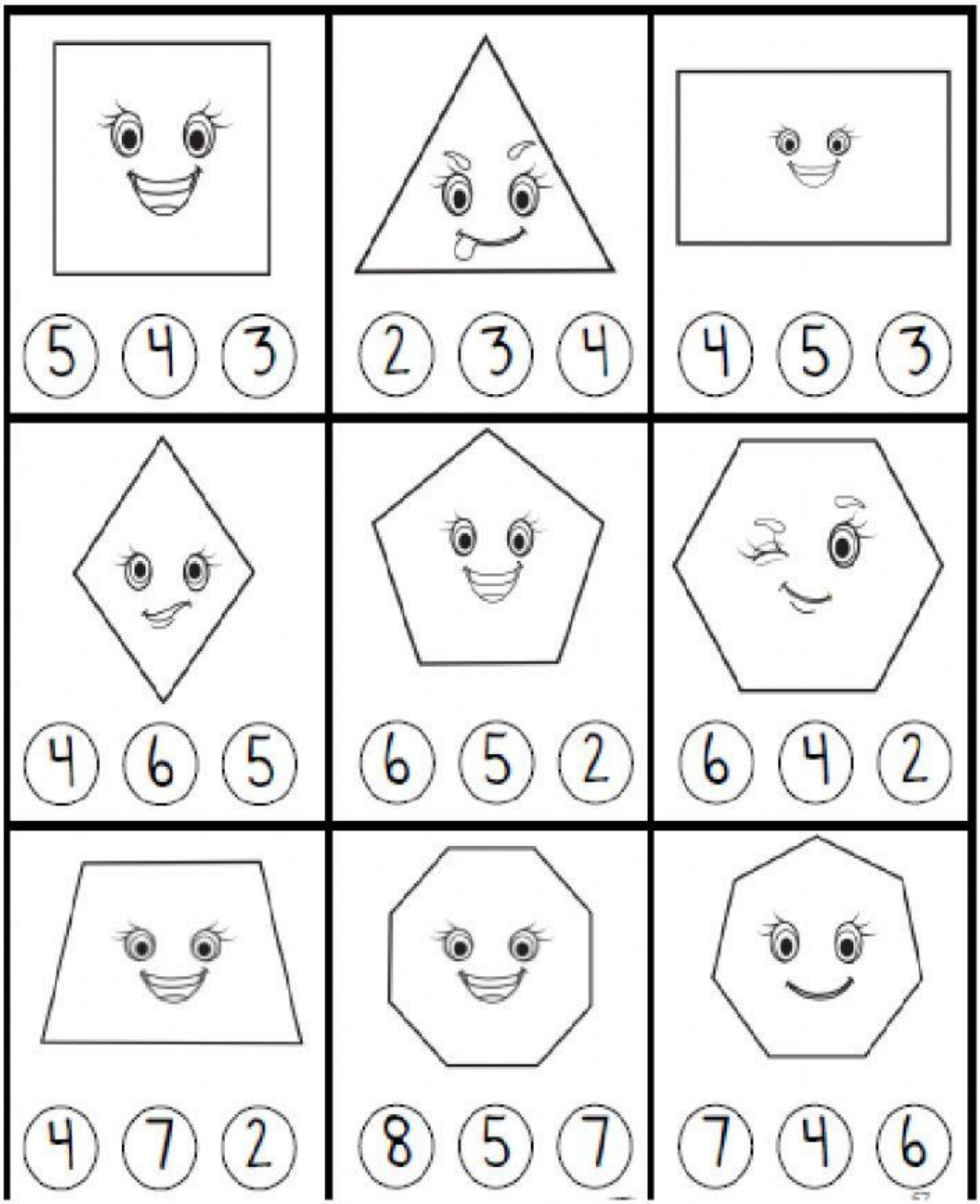