**Lembar Kerja Peserta didik**

**Tujuan Pembelajaran : Terampil mengukur benda dengan satuan baku**

**Nama : _____ Kelas : 2C**

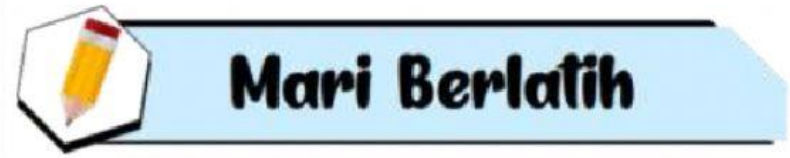


**Lengkapilah tabel dibawah ini!**

| No | Pengukuran benda dengan satuan baku | Panjang |
|---|---|---|
| 1. | 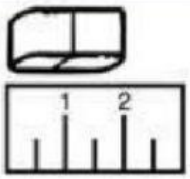 | _____ cm |
| 2. | 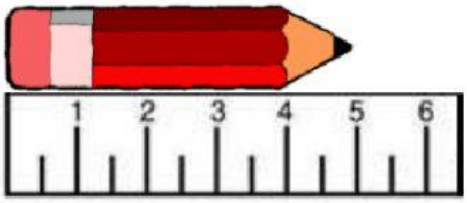 | _____ cm |
| 3. | 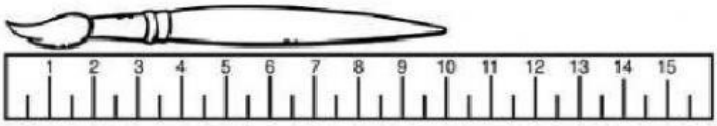 | _____ cm |
| 4. | 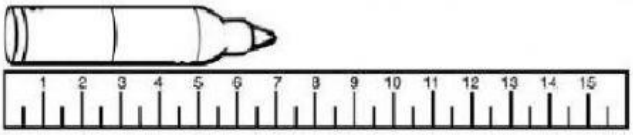 | _____ cm |
| 5. | 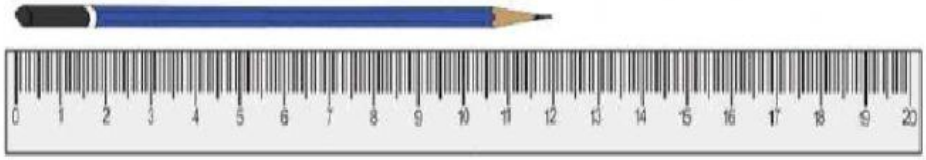 | _____ cm |