LE FRAZIONI (1)

Osserva le **figure** e metti una X solo a quelle **frazionate**, cioè **divise** in **parti uguali**.

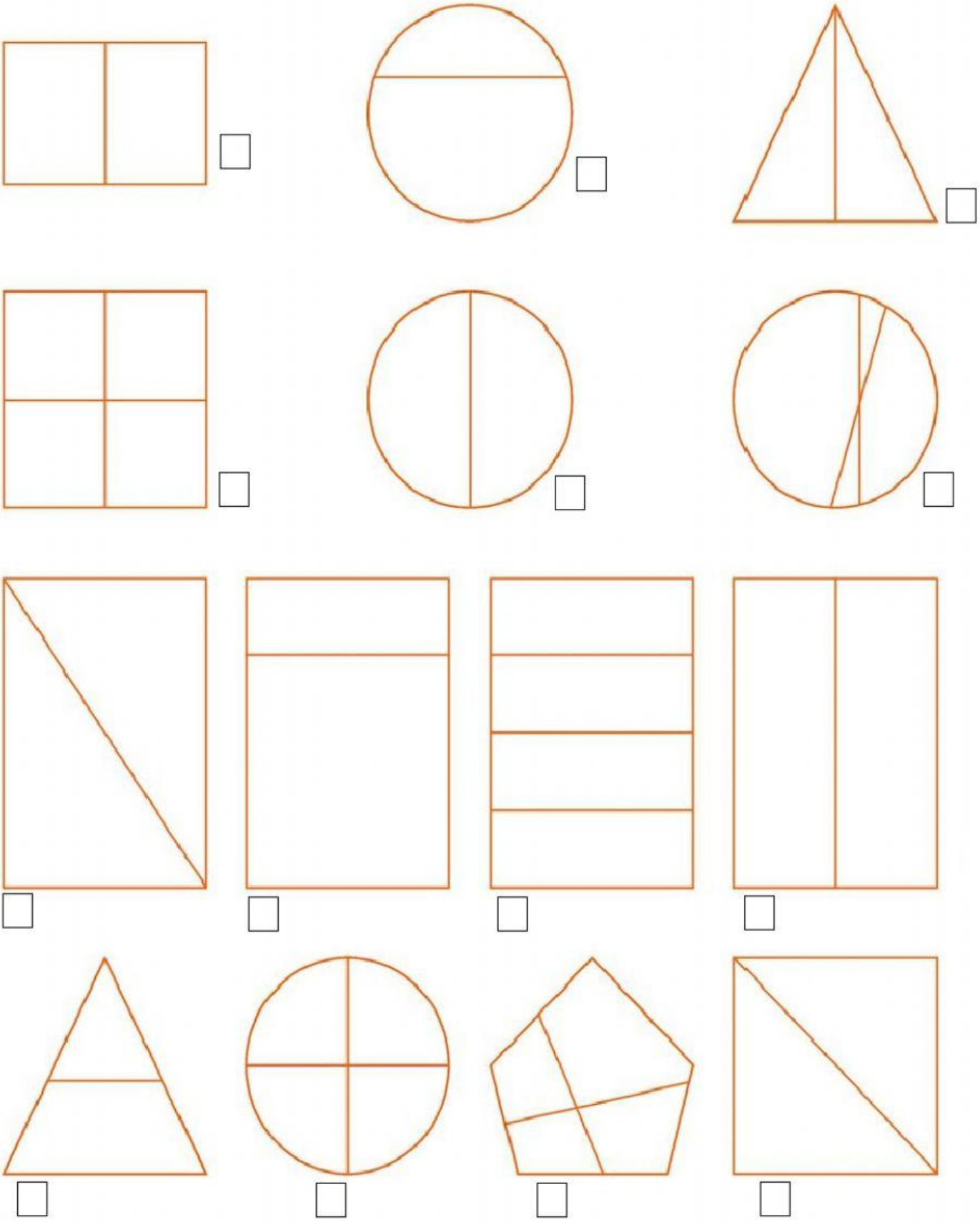