Name:

Tally Marks-Application

Count and match the value to the numbers.

Fruits	Tally Marks
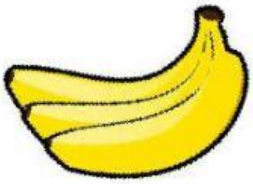	IIII
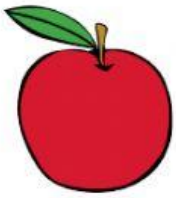	I
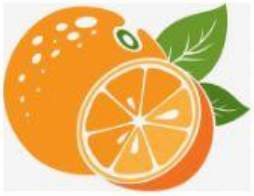	~~IIII~~

1. How many students chose apples? _____

2. How many students chose bananas? _____

3. How many students chose oranges? _____

4. Which fruit was the most favorite? _____

5. Which fruit was the least favorite? _____