Scrivi la frazione corrispondente alle parti colorate.

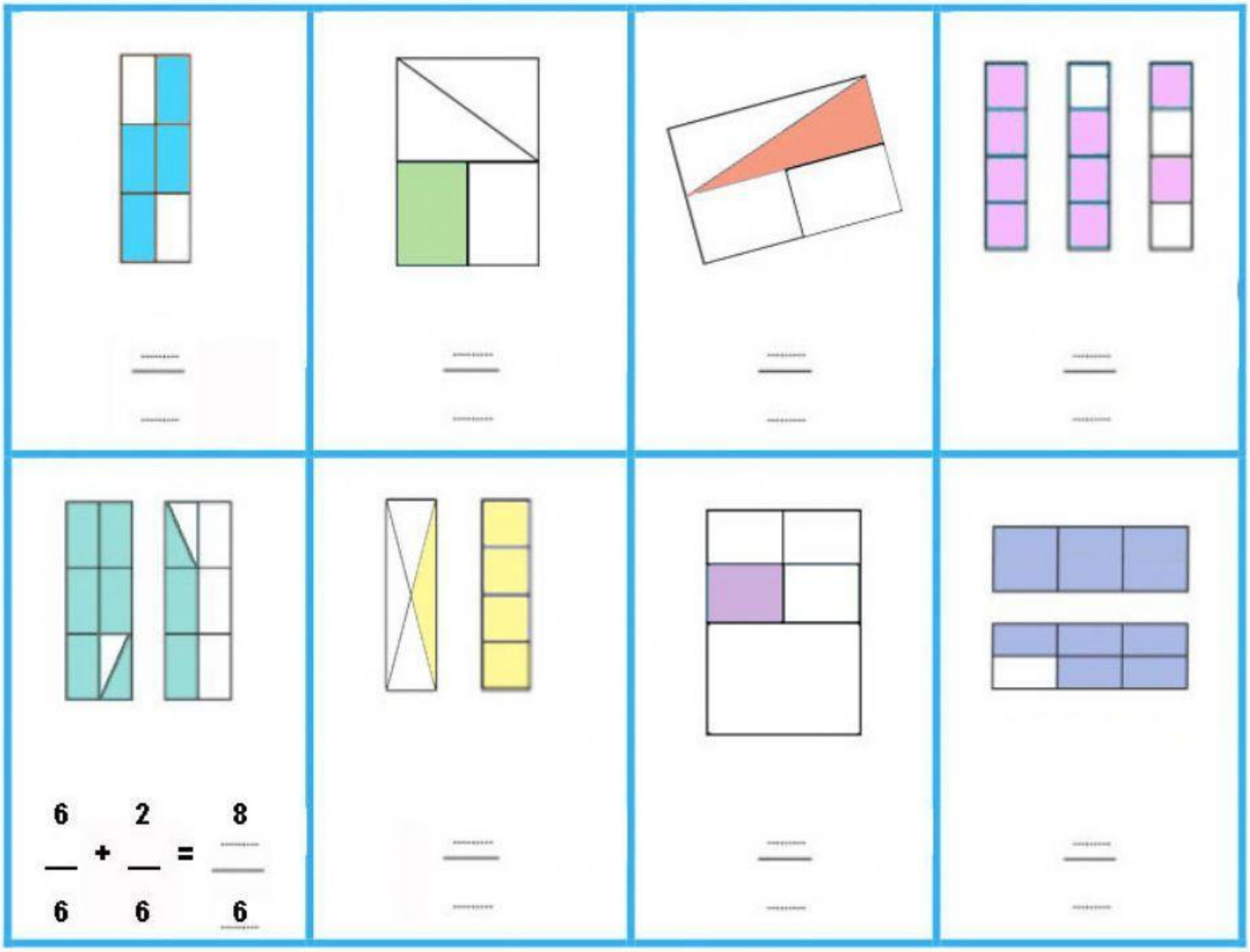

Collega le figure con la parte colorata equivalente.

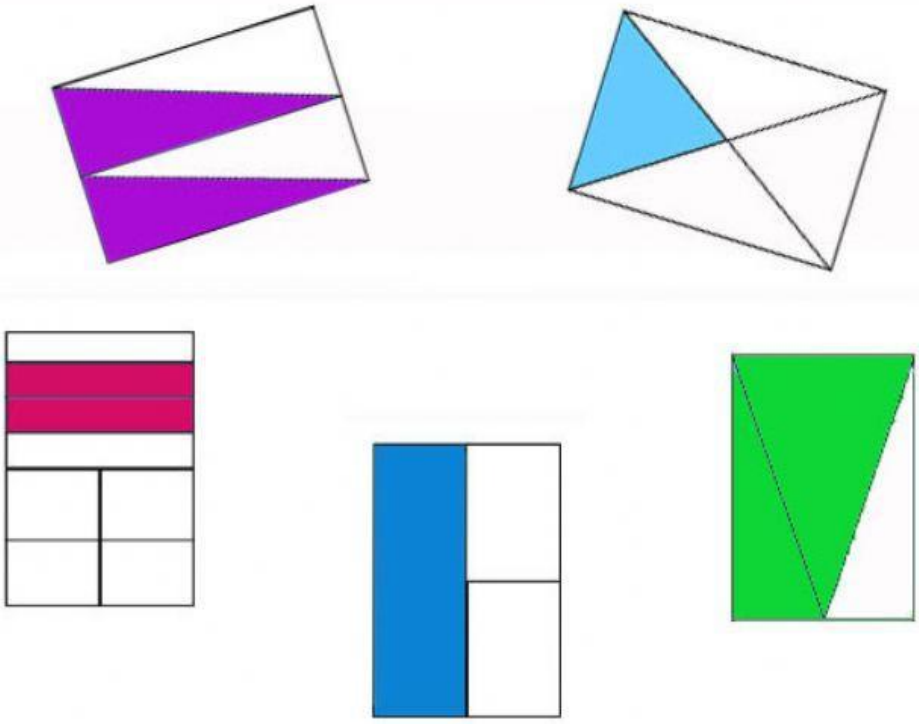