Nome Completo: _____

Data: __/__/_____

Sólidos geométrico ≠ Figuras planas

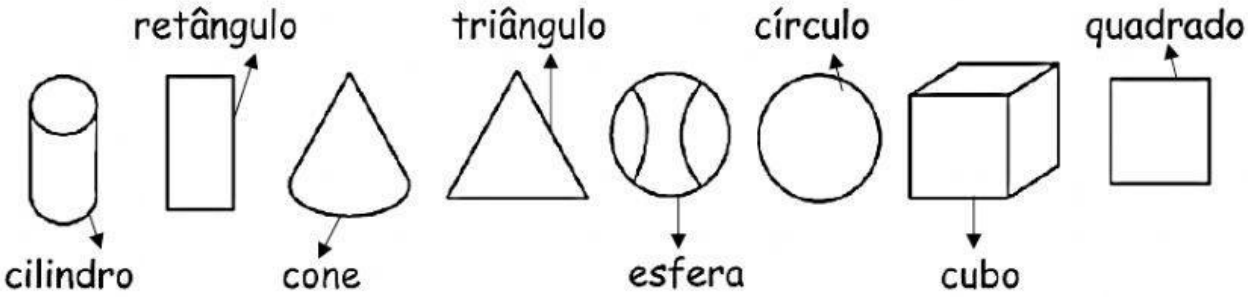

sólidos geométricos	Figuras planas

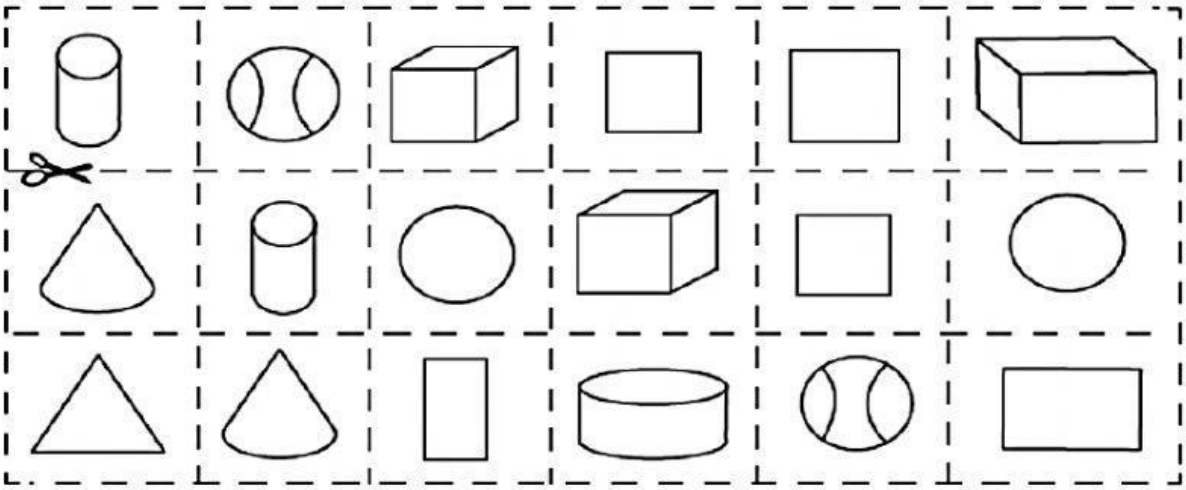

Recorte e cole nos grupos acima.

Fazer classificações simples de ...

Sólidos geométricos

1- Escreva o nome das figuras geométricas :

2-

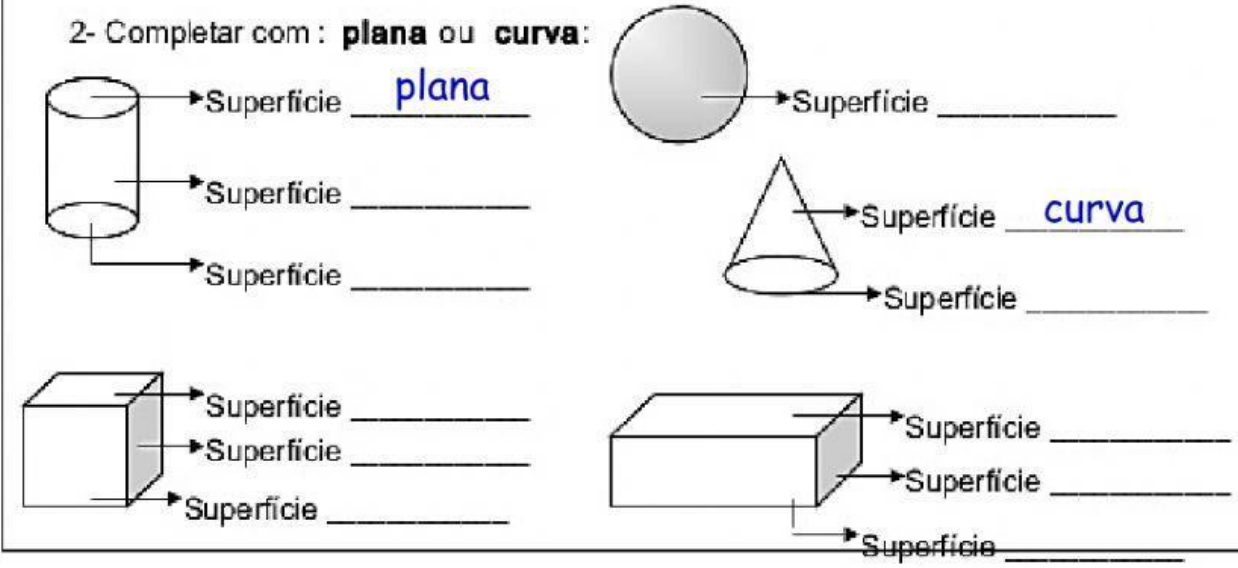

Completar com : **plana** ou **curva**:

3- Vamos adivinhar o nome dos sólidos geométricos?

Só tenho uma superfície curva.	Tenho duas superfícies planas e uma superfície curva.	Tenho só superfícies planas, todas quadradas.

Figuras geométricas

4- Escreva o nome das figuras geométricas

Geometria

1)

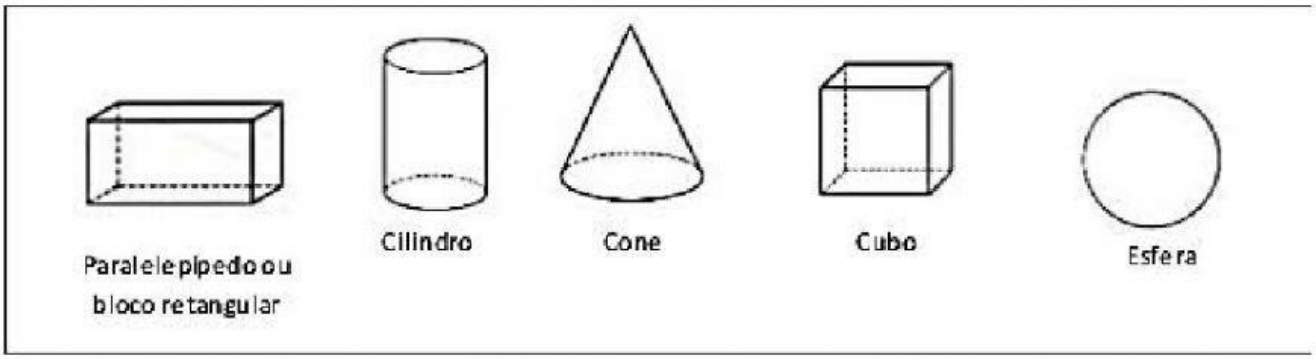

Observe os sólidos geométricos do quadro a seguir.

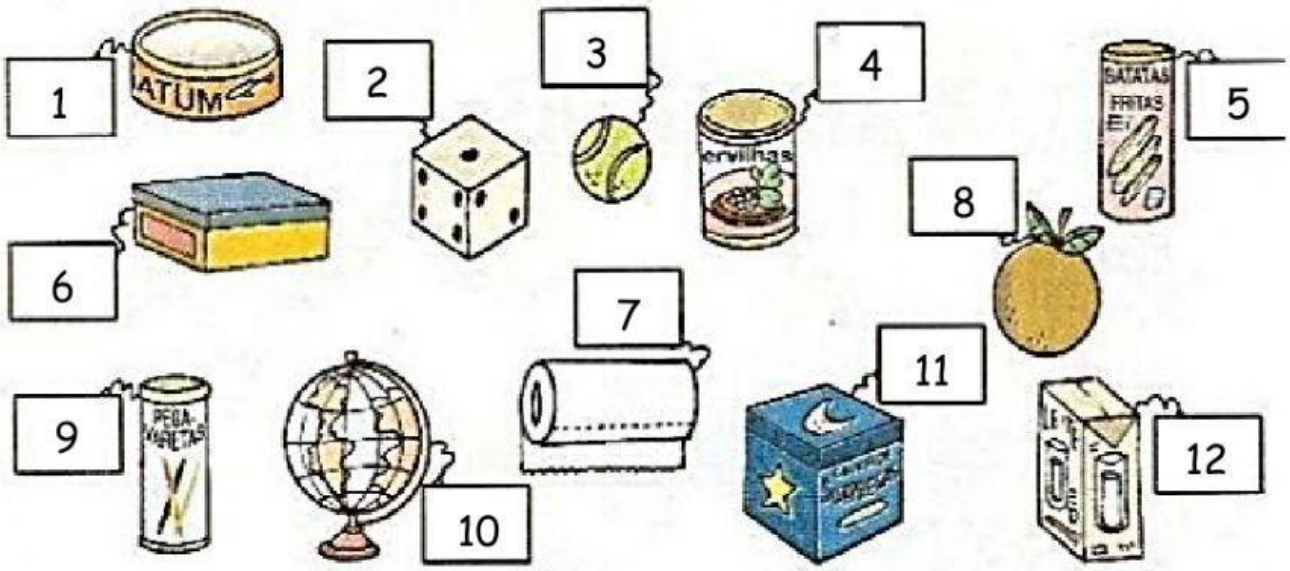

- Agora, observe os objetos abaixo e coloque os nomes dos sólidos geométricos que eles lembram.

1. _____ 7. _____
2. _____ 8. _____
3. _____ 9. _____
4. _____ 10. _____
5. _____ 11. _____
6. _____ 12. _____